MATHEMATICS PLE 2021 EXTRACT

PUPIL'S COMPLETE INDEX NUMBER

Province /city	District	Sector	School	Level	Pupil	Year

PUPIL'S FULL NAME

Sur name : _____

Other names : _____

Answer all questions in this paper. (100 marks)

1	Write the following numbers in words 29 802 604	2	Write the place value of digit 6 in the number 4 567 891
3	Round off 86 948 to the nearest thousands	4	Workout without using a number line. a) (+4) x (-8) b) (+12) : (+3)
5	Find the lowest common multiple of 6, 12 and 18	6	Workout $\left(\frac{2}{5} x \frac{15}{4}\right) : \frac{5}{6}$

7	Calculate the value of $3x^2y - xz$, if x = -2, y = -1 and z = 4	8	Calculate the price of 12 kg of beans if 6 kg cost 2760 frw
9	Decrease 8000 by 14%	10	Convert $9\frac{2}{5}$ into decimals.
11	Workout $23hg + 50kg = \cdots g = \cdots mg$	12	Simplify $9a^3b^3 : 3a^2b$
13	Find the two missing fractions in the sequence below $\frac{1}{2}, \frac{1}{4}, \frac{1}{8}, \frac{1}{16}, \ldots, \ldots\ldots$	14	Use quick arithmetic to work out following: 84 x 25
15	Express 72 as a product of its prime factors	16	Subtract $3\frac{1}{4} - 2\frac{3}{8} =$

17	A school library has 120 shelves with 98 books each. How many books are there in the library?	18	Eric has 5 notes of 2000 *frw*, 2 notes of 5000 *frw* and 20 notes of 500 *frw*. Calculate the total amount he has.
19	Find the circumference of a circular garden r adius is 24 cm (π=3.14)	20	Find the number whose square is 16
21	Find the compliment of 60^0	22	Evaluate $5^2 + 4^4 =$
23	Convert *18000 sec = …… hours……..min*	24	Workout $\frac{\sqrt{400}+\sqrt{625}}{\sqrt{100}} =$
25	Solve the equation $(2x - 1) = 5(x - 1)$	26	The height of the right angle triangle is 3 cm and its hypotenuse is 5 cm. a) Calculate the length of the 3rd side of the triangle in cm b) Calculate the area of the triangle.

27	20% of a number is 60. What is the number?	28	In a class there are 60 children. The rati o of boys to girls is 2:3 respectively. a) How many boys are in the class? b) How many girls are in the class?
29	Mary spends 125, 000 *frw* on buying food. Thi s is 5% of her monthly salary. How much is her salary?	30	A car took 6 hours to cover a distance. It moved at a speed of *90km/hr.* calculate the distance it covered.
31	a) Find the interior angle of sum of a pentagon b) How many sides has a hexagon have? c) Find the Centre angle of a regular Hexagon	32	a) An amount of money gained an in terest of *144,000 frw*. It was invest ed for 9 years. If the simple inter est rate is 6%, calculate the princ ipal amount. b) Convert 8.09 into fraction and show your working

33	a) Kamana bought a bicycle at *60000frw* and after a short time sold it at 5000 frw i. Calculate his loss. ii. Calculate the percentage loss b) Calculate the simple interest of 48, 000,000 frw at 6% for three months.	34	Fifi mixed *4 kg* of yellow maize flour with an unknown quantity of white maize flour. The cost price of the mixture was *800 frw* per kg. Yellow maize flour cost *900 frw* per kg a nd white maize flour costs *700 per* kg when not mixed. Find the quantity in kilograms of the white maize flour sed. Show your working.

35 The data below shows the marks obtained (out of 100) by pupils in an English test:

88 56 56 76 23 10 89 90 43 23 50 12

54 76 23 22 43 54 29 74 66 43 12 64

a) Represent this data in a table of two columns (column 1: Marks, column 2 : Number of pupils obtaining those marks).

b) How may pupils did the test

c) How many pupils scored 76% marks

d) How many pupils got less than 50 % marks?

e) What was the highest mark scored?

MATHEMATICS PLE 2019 EXTRACT

PUPIL'S COMPLETE INDEX NUMBER

Province/city	District	Sector	School	Pupil

PUPIL'S FULL NAME

Sur name : _____

Other names : _____

1	Write the biggest number of 8 digits formed by the digits below: 2;3;8;5;4;7;1;9 (2 marks)	2	Arrange the following integers from the lowest to the highest -8; -1 ; +7; +1; +2; -4(2 marks)
3	Write the place value of digit 1 in the following number: 18,526,739(2 marks)	4	Write in words the following number: 277,818,599(2 marks)
5	If b= 4, calculate 48 - (15 + b) (2 marks)	6	Find 5 % of 45000frw (2 marks)
7	Solve for X in the following equation: 2 (X - 1) = X - 3(2 marks)	8	Round off 76,948 to the nearest thousands. (2 marks)
9	Express the following fraction as a decimal to 2 decimal places. $2\frac{5}{6}$ =(2 marks)	10	Calculate: $4^3 - \sqrt{100}$ =(2 marks)

11	Workout the calculation below and simplify the answer. (2 marks) $\frac{4.28 + 63.13 =}{0.02}$	12	12) Find the next two numbers in the digits below: (2 marks) **2;5;11;23;_____;_____**
13	13) Workout the fraction below and simplify the answer. (2 marks) $(\frac{1}{5} + 3\frac{2}{6}) \div \frac{8}{6} =$	14	14) 10,500 English books are shared among 50 students. Find the number of books shared by each student. (2 marks)
15	Calculate: (9) × (-6) = (2 marks)	16	Write in words the following number: 21,892,045(2 marks)
17	Evaluate: $6^6 - 4^4$ =(2 marks)	18	Find the GCF or Greatest Common Factor of 120 and 96. (2 marks)
19	Find the size of the exterior angle of a regular polygon if its interior angle is 80°.(3 marks)	20	Find the perimeter of the figure below. (2 marks) 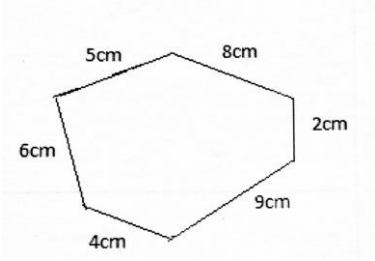
21	21) A man has 12 notes of 5000frw, 20 notes of 1000frw and 40 notes of 500 frw. Find the total amount of money the man has. (2 marks)	22	22) There are 24 hours in one day, and there are 60 minutes in one hour. How many minutes are there in one day? (2 marks)

23	Calculate: $3\frac{2}{5} + \frac{3}{4} =$ (2 marks)	24	Find the circumference of a circular garden whose radius is 36cm. (Use π= 3.14) (2 marks)
25	Write the following in descending order: 0.05; 0.12 ;$\frac{1}{2}$; 0.55; $\frac{2}{5}$(2 marks)	26	Find the number whose square root is 12. (2 marks)
27	In the figure below: 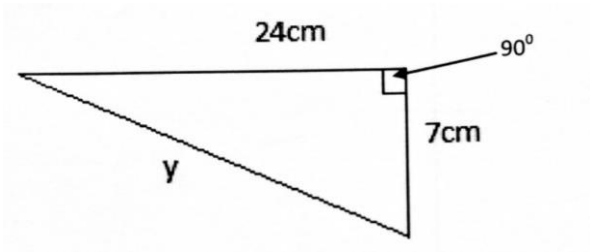 a) Find the length of the side marked by the letter y. (1 mark) b) Calculate the area of the figure above. (2 marks)	28	If an English exam started at 8:30 am and took $3\frac{1}{2}$ hours, at what time did it end? (3 marks)

29 Joana spends 160,000frw on school fees. This is 10% of her monthly salary. How much is her salary? (3 marks)

30 A water tank has a radius if 4.4m and a height of 8m. Find its volume. ($\pi = 3.14$) (3 marks)

31 a) A shopkeeper borrowed 240,000 frw for 6 months at an Interest rate of 20%per annum.

i) Calculate the interest he should pay after 6 months. (2 marks)

ii) Calculate the total amount of money he will pay to the bank. (2 marks)

b) Benita bought a radio at 45,000frw and sold it at 32,000frw.

i) Find the loss Benita made. (1 mark)

32 A woman went to the market and bought the following items:

10kg of rice at 1,000frw/1kg

20kg of meat atv3,000frw/1kg

5litres of oil at 1,500frw/1litre

15kg of Irish potatoes at 300frw/1kg

i) Complete the table below showing the budget she spent. (5 marks)

Item no	Unit price	quantity	Total amount
1. Rice	1000	10kg	1,000f× 10 = 10,000
2.			
3.			
4.			
			Total=_____fr

ii) On what item did she spend most money? Why? (1 mark)

	ii) Calculate the percentage of the loss. (2 marks)		iii) What was her balance after spending the money if she had 92,000fr in her pocket before buying? (1 mark)
33	Alan left city A for city B in his car at 10:00am moving at a speed of 30km/hr. At the same time Norah left city B for city A in a new car at a speed of 15km/hr. The distance from city A to B is480 km i) At what time did the two drivers meet? (3 marks) ii) What distance had Alan covered before meeting Norah? (2 marks) iii) What distance had Norah covered before meeting Alan? (2 marks)	34	If a Kinyarwanda examination at a certain school started at 8:30am and ended at 11 am, how long did the examination take? (3 marks) b) Find the surface area of a cube with a side length of 3cm. (2 marks) c) If the total surface area of a cube equ als 96cm^2, what is the length of one side of the cube? (2 marks)

35 The table below shows how primary six (P6) Class scored in Kinyarwanda test out of 100 marks.

Marks	50	20	45	30	70	65
Frequency	2	4	6	7	5	9

a) Complete the table below: (2 marks)

Marks**(x)**	Frequency**(f)**
30	7
∑x=	**∑f=**

b) Answer the following questions.

i) How many pupils are in P6? (1 mark)

ii) What is the mode marks? (1 mark)

iii) Find the modal frequency. (1 mark)

iv) Calculate the range marks. (1 mark)

v) Find the mean marks. (1 mark)

MATHEMATICS PLE 2018 EXTRACT

PUPIL'S COMPLETE INDEX NUMBER

Province/city	District	Sector	School	Pupil

PUPIL'S FULL NAME

Sur name : _____

Other names : _____

1	Subtract: 867,523 − 374,238 (2 marks)	2	Test whether 298 is divisible by 9. (2 marks)
3	If $a + b = 20$, and $b = 8$, find the value of a (2 marks)	4	Write in figures: (2 marks) Four hundred forty five million, five hundred eighty four thousand and four hundred nine.
5	Round off 412928.92 to the nearest whole number. (2 marks)	6	What is the place value of 7 in the figure 75 325 961? (2 marks)
7	Workout: $3 \times (15 + 5) - 7$ (2 marks)	8	How many millilitres of water does a bottle of five litres have? (2 marks)
9	Find the value of $^{-}3a - 4b$ if a = 2 and b = $^{-}3$ (2 marks)	10	Arrange in ascending order: (2 marks) $\frac{3}{10}, \frac{5}{12}, 0.75, \frac{2}{15}$
11	Solve for x the following equation: $x - 7 = {}^{-}2x - 1$ (2 marks)	12	Workout: $\frac{0.72 \times 0.24}{0.48}$ (2 marks)

13	Simplify the expression: (2 marks) $2(a-3)+4b-2(a-b-3)+5$	14	The interior angle of a regular polygon is 145°. Find the size of the exterior angle of the polygon. (2 marks)
15	Find the area of a regular pentagon whose side is 4cm and apothem is 2cm. (2 marks)	16	Calculate: $3\frac{5}{7} + 2\frac{2}{3} =$ (2 marks)
17	The circumference of a circle is 314cm. Find its diameter in cm. (use π = 3.14) (2 marks)	18	If two numbers have a difference of 381 and a quotient of 4. Determine these numbers. (2 marks)
19	A man's step is 80cm. How many such steps can he make in a distance of 40dm? (2 marks)	20	Share 170 notebooks among 9 pupils. Give your answer as a mixed fraction. (2 marks)
21	A motorcyclist rides 15km in one hour. How many hours does he take to ride 45km? (2 marks)	22	Find the area of a circle whose diameter is 28m. (2 marks)
23	Given that the total number of pupils in P.6 class is 32 and the difference between the number of boys and that of girls in the class is 10. a. Calculate the number of boys in the class. (1 mark) a. Calculate the number of girls in the class. (1 mark)	24	Calculate 12% of 280,000 (2 marks)

25	Dora has 10,000Frw. She took $\frac{3}{5}$ of that money to buy shoes. Calculate the sum of money she spent on shoes. (2 marks)	26	A man's salary increased in the ratio 2:3 If he was earning 70,000Frw. Calculate his new salary. (3 marks)
27	The cost of a science book and a bag is 75,000Frw altogether. The book costs 15,000Frw more than the bag. Find: a. The cost of the bag. (2 marks) b. The cost of the book. (2 marks)	28	A woman deposited 600,000Frw in the bank for 2 years at an interest rate of 4% per year. a. Calculate the interest she got after the second year. (2 marks) b. Calculate the total amount she got after 2 years.
29	a. Name the regular polygon which has 12 sides. (1 mark) b. What is the interior angle of a regular octagon? (1 mark)	30	The area of a rectangle is 15 square decimetres and its length is 50 centimetres. Find the width of the rectangle. Give your answer in centimetres. (3 marks)
31	Manu, Ally and Eden are friends. They contributed money for paying the insurance of the old people in their cell in 3 to 4 to 5 parts respectively. Manu contributed 40,000Frw. a. How much did Ally contribute? (3 mks) b. How much did Eden contribute? (3 mks) c. Calculate the total contribution of the three members. (1 mk)		

32	In a conference hall, of seats are filled by women, $\frac{2}{6}$ by men and $\frac{1}{5}$ by children. $\frac{1}{3}$ a. What fraction of the conference hall is occupied? (2 marks) b. What fraction of the conference hall is not occupied? (1 mark) c. How many people are in the conference hall if the whole conference room contains 9000 seats? (1 mark) d. Calculate the number of men who are present. (1 mark) e. Calculate the number of women who are present. (1 mark) f. Calculate the number of children who are present. (1 mark)
33	a. What is the volume of a cylinder which is 4cm high and whose circular face has a diameter of 2cm? (2 marks) b. Three friends Lorina, Lariga and Lona contributed to start a business. Lorina paid $\frac{4}{10}$ of the total contribution, Lariga contributed $\frac{3}{10}$ of the total contribution. a. What fraction did Lona contribute? (2 marks) b. If Lona contributed 60,000Frw, what was their total contribution? (3 marks)

34 The table below shows how primary four (P.4) class scored in English test out of 100.

Marks	50	30	40	42	80	70
Frequency	2	5	8	10	6	4

a. Complete the table below with the above information (the first row was completed for you). (3 marks)

Marks(x)	Frequency(f)
30	5
$\sum x$=____	$\sum f$=____

b. How many pupils are in P.4? (1 mark)

c. Find the highest marks in the class. (1 mk)

d. What is the mark obtained by many students? (1 mark)

e. How many pupils obtained the lowest mark? (1 mark)

35 A bicyclist covered a journey from centre A to centre B in 3 hours at a speed of 20km/h and he took 1 hour to return through the same distance.

a. Calculate the distance from A to B. (2 marks)

b. Calculate the total distance of the whole journey. (1 mark)

c. Calculate the total time used to cover the whole journey. (2 marks)

d. Calculate the average speed used for the whole journey. (Write the answer in m/s) (2 marks)

MATHEMATICS PLE 2017 EXTRACT

PUPIL'S COMPLETE INDEX NUMBER

Province/city	District	Sector	School	Pupil

PUPIL'S FULL NAME

Sur name : _____

Other names : _____

1	Calculate: 146,391 + 43,609 (2 marks)	2	Use a scale of 1:1,500,000 to find the actual length of the line below: (2 marks) 10cm
3	Complete the following sentences with: *even* , *frequency* , *odd* or *ratio*. (2 marks) a. _____ number can be divided exactly by 2. b. _____ is the number of times that something appears.	4	Calculate the volume of a rectangular tank measuring 6m long, 5m wide and 4m high. (Give the answer in litres) (2 marks)
5	A bus left Huye on Tuesday at 8:00pm and arrived in Rubavu the next day at 2:00am. What time did the journey take? (2 marks)	6	Two complementary angles are t° and 43°. What is the value of angle t°? (2 marks)
7	Calculate: 246 × 99 (2 marks)	8	Calculate the average of numbers 61 , 52 , 48 , 21 and 58. (2 marks)
9	Write: *seven million, seven hundred thousand and seven* in figures. (2 marks)	10	Calculate: $8 \times 10^3 + 5 \times 10^5$ (2 marks)
11	What are the next two numbers in the sequence? (2 marks) -23 ; -17 ; -11 ; _____ ; __	12	Increase 850Frw by 20% (2 marks)

13	Calculate: $(250 + 45 \times 4) - 15 \div 3$ (2 marks)	14	Solve: $3x - (5x - 2) = 0$ (2 marks)
15	Write the first four prime numbers. (2 marks)	16	Express 0.25 hectares into ares. (2 marks)
17	Add and leave the answer in base two (binary): $11_{two} + 11_{two}$ (2 marks)	18	Calculate the number of sides of a regular polygon whose exterior angle is 20°. (2 marks)
19	Fill in the missing figures: (2 marks) 3720seconds = _____ hours _____ minutes	20	Set A = {3, 7, 9, 11, 15, 17, 27, 37} and Set B = {3, 11, 27} (2 marks) a. List the members of A∩B b. Describe the relationship between set A and set B.
21	A child sold a hen at 4,299Frw. How much did he/she buy it if he made a loss of 16%? (2 marks)	22	Write in words: 75.27 (2 marks)
23	Find the Lowest Common Multiple (LCM) of 624 and 208. (2 marks)	24	Find the area of a square garden whose perimeter is 164m. (2 marks)
25	Workout: 6 – 2.174 (2 marks)	26	Calculate: $\frac{12}{16} \times \frac{6}{9} + \frac{25}{50}$ (2 marks)

27	Find the area of the figure below. (3 mks) 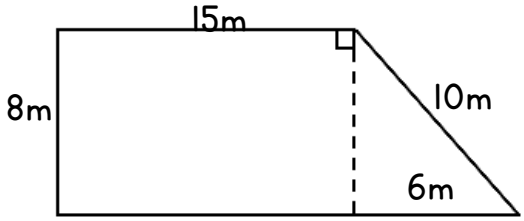 	28	There are 235 guests at a wedding. What is the least number of circular tables needed to seat all the guests if each table seats exactly 8 people? (3 marks)
29	The distance from the first to the last pole in a line is 5,540 metres. If the interval between two consecutive poles is 20m, (3 marks) a. how many intervals are there? b. how many poles are there?	30	Fifteen pupils were to pay a sum of 4,500Frw. Some of them were un able to pay their shares and each pupil of the rest must pay 75Frw more. How many pupils were unable to pay? (4 marks)
31	A radius of a cone is 6cm and its slanting side (g) is 10cm. Using π = 3.14, calculate; a. the total surface area. (5 marks) b. the volume of the cone. (2 marks)		
32	Tap A takes 3 minutes to fill a tank and tap B takes 4 minutes to draw water from the tank. How many minutes will it take to fill the tank if both taps are left open? (7 marks)		
33	A businessman sold 9kg of two types of mixed beans at 500Fre per kg but 4kg of one type cost 300Frw per kg. What is the cost of each kg of the second type? (7 marks)		

34	At a speed of 60km/hr a car covered a journey from town A to town B in 3 hours and it took 2 hours to return to town A. a. Calculate the distance from town A to town B. (3 marks) b. Calculate the average speed for the whole journey. (4 marks)
35	A businesswoman got a loan of 180,000Frw from a bank at 10% per annum compound interest. a. How much interest did the businesswoman pay after 2 years? (5 marks) b. What was the total amount that she returned to the bank? (2 marks)

MATHEMATICS PLE 2016 EXTRACT

PUPIL'S COMPLETE INDEX NUMBER

Province/city	District	Sector	School	Pupil

PUPIL'S FULL NAME

Sur name : _____

Other names : _____

1	Round off 594,740 to the nearest thousands. (2 marks)	2	Write the following number in words: 540,032 (2 marks)
3	Compare the numbers below, using the sign <, > or = (2 marks) $\frac{5}{11}$ _____ 0.677	4	Find the missing number to make the statement correct: (2 marks) $39 \times (82 + \_\_\_\_) = 39 \times 100$
5	Add: $2.4263 + 3.02$ (2 marks)	6	Fill in the next two missing numbers: (2 marks) 2 ; 4 ; 16 ; _____ ; _____
7	Express 5% as a fraction in the lowest terms. (2 marks)	8	Evaluate $\frac{a^2 \div b}{c - d}$, if $a = 3; b = {}^{-}3; c = 2$ and $d = 5$ (2 marks)
9	Convert: (2 marks) (a). 43,000g = _____ kg (b). 5.5 tons = _____ kg	10	Find the circumference of a circle whose radius is 5cm. $(\pi = 3.14)$ (2 marks)
11	Express the number $1\frac{1}{5}$ as a percentage. (2 marks)	12	Use a quick multiplication method to calculate the product 84 x 49 (2 marks)

13	If angle k and 70° are supplementary angles, find the size of angle k. (2 marks)	14	Solve the equation to find the value of x: $3(x+2)=21$ (2 marks)
15	Is the number 835,879 divisible by 11? Show how you arrive to the answer. (2 marks)	16	Find the highest common factor (H.C.F) of 112 and 168. (2 marks)
17	Find the average age of four children whose respective ages are 4 years, 6 years, 8 years and 10 years. (2 marks)	18	Bwuzu bought a shirt at 6,000Frw. He sold it at 7,200Frw. What was his percentage profit? (2 marks)
19	Given the number 500.073, what is the place value; (2 marks) (a). of 5? (b). of 7?	20	The cost of 5 bottles of orange juice is 4,000Frw. What is the cost of 3 bottles of the same juice? (2 marks)
21	Arrange the following fractions in descending order: $\frac{3}{8}$; 0.25 ; $\frac{5}{12}$ (2 marks)	22	Find the volume of firewood in a stack of 3m by 2m by 3m in desteres (dst). (2 marks)
23	Add: (2 marks) 7 hours 25 minutes + 1 hour 45 minutes	24	Draw the following angles: (2 marks) (a). Reflex angle (b). Right angle
25	Calculate: $\frac{1}{2}+\frac{1}{4}-\frac{1}{5}$ (2 marks)	26	Find the lowest common multiple (LCM) of 48 and 64. (3 marks)

27	Change 25_{ten} to base three. (3 marks)	28	If 0.20 of a number is 40, what is the number? (3 marks)
29	Calculate the volume of a cone whose radius is 6cm and height is 10cm. $(use\ \pi = 3.14)$ (3 marks)	30	Calculate the sum of interior angles of a regular hexagon. (3 marks)

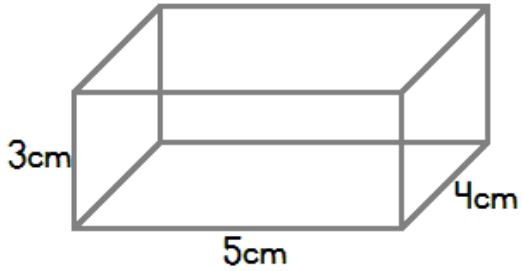

31 The figure below is a rectangular prism whose length is 5cm, width is 4cm and height is 3cm.

Calculate:

(a). the total surface area (5 marks) (b). the volume (2 marks)

32 The table below shows how primary six (P.6) class scored in English Test marked out of 100.

Marks	60	40	70	35	10	15
Frequency	8	1	3	4	5	4

(a). Complete the table below. (4 marks)

Marks (x)	Frequency (f)	(fx)
70	3	
	Sum of (f) =	**Sum of (fx) =**

(b). How many pupils are in P.6? (1 mark)

(c). Find the average mark of the class? (2 marks)

33	In a class of 16 pupils, 8 pupils like English, 10 pupils like Mathematics and x pupils like both subjects. Each pupil likes at least one of the subjects. (a). Represent this information on a Venn diagram. (3 marks) (b). Find, x, the number of pupils who like both subjects. (4 marks)
34	A man spent $\frac{1}{3}$ of his money on buying food and $\frac{1}{6}$ of the remainder on communication. (a). What fraction of his money was he left with? (5 marks) (b). If he was left with 15,000Frw, how much did he have at the beginning? (2 marks)
35	A trader borrowed 600,000Frw from a bank at an interest of 6% per year. (a). How much interest must he pay after five (5) months? (5 marks) (b). What amount will the trader pay altogether? (2 marks)

MATHEMATICS PLE 2015 EXTRACT

PUPIL'S COMPLETE INDEX NUMBER

Province/city	District	Sector	School	Pupil

PUPIL'S FULL NAME

Sur name : _____

Other names : _____

1	Write the following number in figures: *Seven hundred and seventy million, eight hundred and eighteen thousand, five hundred and fifty five.* (1 mark)	2	Evaluate: $9^3 + 4^5$ (1 mark)
3	Find the value of: $a^3 + 3b^2$ when $a = 2$ and $b = {}^-2$. (2 marks)	4	Workout: (2 marks) $16\text{ h } 15\text{ sec} - 8\text{ h } 25\text{min } 55\text{ sec}$
5	What are the place values of 3 and 6 in the number 235.6? (2 marks)	6	Find the next two numbers in this progression: (2 marks) 1, 6, 36, _____, _____
7	The difference between two numbers is 6 and their sum is 20. Find the two numbers. (2 marks)	8	Find the value of k in degrees in the figure below. (2 marks) 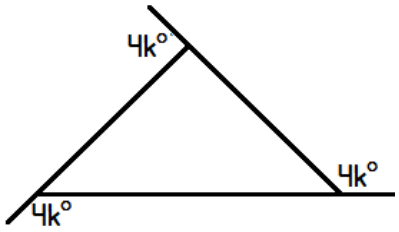

9	How many decasteres of wood can be obtained in a stack of firewood measuring 10m by 4m by 2m? (2 marks)	10	Alice will be 17 years in 4 years. (a). How old was she 3 years ago? (2 marks) (b). How old will she be 6 years from now? (1 mark)
11	100 pupils have enough food for 36 days. How long would this food last if the number of pupils was 80? (3 marks)	12	(a). Calculate 60% of 200. (1 mark) (b). Write 0.36 as a fraction. Give your answer in the lowest terms. (2 marks)
13	A circle has a diameter of 100cm. (a). Calculate the area of the circle in cm^2. $(\text{use } \pi = 3.14)$ (2 marks) (b). Write your answer in part (a) above in m^2 (1 mark)	14	Simplify: $\frac{4}{6} \times \left(\frac{6}{8} \div \frac{2}{6}\right)$ (3 marks)
15	The distance between two towns is 8km. A map on which these towns are shown has a scale of 1:50 000. Calculate the distance between the two towns on the map. Give your answer in centimetres (cm). (3 marks)	16	The ratio of boys to girls in a school is 2:7. If the total number of pupils in this school is 720. How many boys and girls are there? (3 marks)
17	(a). Change 8_{ten} to base five. (2 marks)	18	A car covered a journey from town A to town B at a speed of 30km/hr in 6 hours and it took 4 hours to return through the same distance. (a). Calculate the distance from town A to town B. (1 mark)

	(b). Add: $110_{two} + 11_{two} =$ _____ $_{two}$ (2 marks)		(b). Calculate the average speed of the whole journey. (2 marks)
19	The sum of two numbers is 18 and their quotient is 2. Find the two numbers. (3 marks)	20	Mucuruzi mixed 40kg of beans which cost 300Frw per kg with 60kg of beans of a different type. Find the unit price of the second type if the mixture costs 180 Frw per kg. (2 marks)
21	The mass of solid X is 20g and its volume is $25cm^3$. The mass of solid Y is 30g and its volume is $40cm^3$. Which solid has greater density? (3 marks)	22	A trader banked some money for 3 years at a simple interest rate of 10% per year. If the interest is 90,000Frw, how much did he bank? (3 marks)
23	A man spent $\frac{1}{2}$ of his salary on school fees, $\frac{1}{3}$ of the remaining on food and saved the remainder which is equal to 100,000Frw. Calculate the man's salary. (3 marks)		
24	Study the figure below: 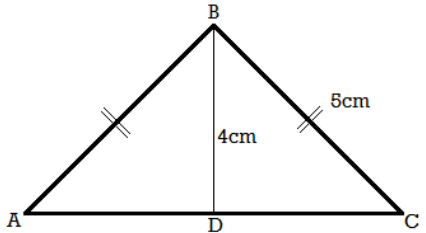 a). Find the length AC (2 marks) (b). Find the perimeter of triangle ABC (1 mark)		
25	The diagonals of a rhombus are 16cm and 30cm. Calculate the perimeter and area of the rhombus. (3 marks)		

26 A wall separating two houses is 20m wide and 2.5m tall. One side of the wall is to be painted. The paint is applied at a rate of 0.095 litres per square metre. The cost of one litre of paint is 3,000Frw.
Find the cost of the paint needed to complete the job if 5% of paint is wasted. (7 marks)

27 Given the following coordinates: (1, 0), (2, 1), (3, 2), (4, 3)
(a). Form an equation of the line passing through the points. (2 marks)

(b). Indicate the points and sketch the line passing through the points. (5 marks)

28 A woman invests 2,000,000Frw for 3 years at a compound interest rate of 4% per year.
(a). Calculate the interest earned after 3 years. (5 marks)

(b). Find the total amount of money after 3 years. (2 marks)

29 The list below shows the marks scored by 29 pupils in an English test marked out of 10 marks.

1 3 0 1 2 1 3 1 0 6 1 2 1 4 6 4 0 3 1 2 0 1 2 1 2 1 2 5 1

(a). Complete the frequency table below. (4 marks)

Marks (x)	Frequency (f)	(fx)
	Total f =	Total fx =

(b). Calculate the mean mark. (2 marks)

(c). Find the mode mark. (1 mark)

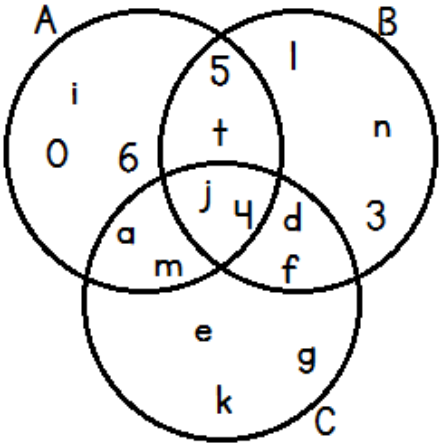

30 From the Venn diagram below, list the elements of the sets following: (7 marks)

(a). Set A

(b). Set C

(c). Set A∩B

(d). Set A∪B

(e). Set B∩C

(f). Set A∩(B∩C)

(g). Set A∩(B∪C)

MATHEMATICS PLE 2014 EXTRACT

PUPIL'S COMPLETE INDEX NUMBER

Province/city	District	Sector	School	Pupil

PUPIL'S FULL NAME

Sur name : _____

Other names : _____

1	Add: 563,091 + 36,909 (2 marks)	2	(a). What is the place value of 0 (zero) in the figure 460,123? (1 mark) (b). Write in figures: *Six million, eight hundred thousand, twenty six.* (1 mark)
3	What is the square root of 2.25? (2 marks)	4	Subtract: $0.2hm^2 - 4dam^2$ = _____ m^2 (2 marks)
5	Add and express the answer in binary: $101_{two} + 10_{three}$ (2 marks)	6	Calculate: 2h 30min – 1h 45min (2 marks)
7	In the figure below, find the value of x. (2 marks) 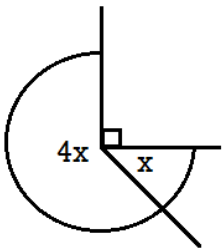	8	Find the mean of: 9, 3, 1, 8, 4 and 5. (2 marks)

9	How many lines of symmetry does; (a). a rectangle have? (1 mark) (b). a square have? (1 mark)	10	In the figure below, which of the angles a, b or c is equal; (2 marks) 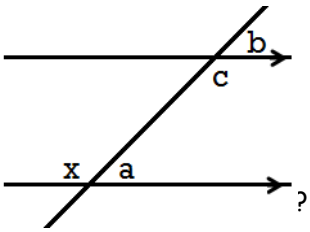 (a). to an ?
11	Find the area of a square whose perimeter is 18cm. (2 marks)	12	Express 105 as a product of its prime factors. (2 marks)
13	Solve for x: $2x - 1 = 2 - x$ (2 marks)	14	Calculate the Highest Common Factor (HCF) of 9, 12 and 15. (2 marks)
15	In a class of 40 pupils, the ratio of boys to girls is 2:3. Find the; (a). number of girls in the class. (1 mark) (b). number of boys in the class. (1 mark)	16	In a school of 1,200 pupils, 60% weigh 40kg or more. How many pupils weigh less than 40kg? (2 marks)
17	(a). Six books cost 2,400Frw altogether. How many similar books can be bought with 5,000Frw? (2 marks) (b). How much money will remain?	18	A pupil scored 28 marks out of 40. Express the pupil's marks as a percentage. (2 marks)
19	A water tank contains 6,000litres of water. If a tap is opened and releases water at 20 litres per minute, how long will it take the tank to become completely empty? (2 marks)	20	Simplify completely: $\left(\frac{3}{5} \div \frac{4}{5}\right) \times \frac{4}{9}$ (2 marks)

21	Evaluate: $\frac{4mp + 3n}{n}$ when $m = {}^{-}3$, $n = 6$ and $p = {}^{-}2$ (2 marks)	22	Set A={all prime numbers between 0 and 14} and Set B={all odd numbers between 0 and 14}. (a). List the elements of A∩B (1 mark) (b). Represent the information in a Venn diagram showing elements in each set. (1 mark)
23	(a). Measure the acute angle below and write its size. (1 mark) 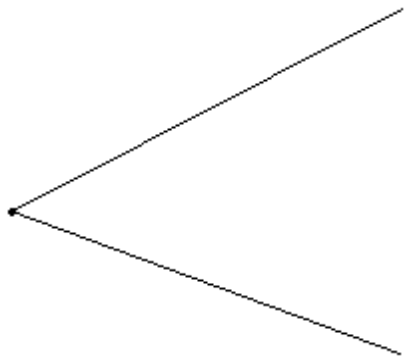 (b). Using a pair of compasses and ruler, bisect the acute angle above. (1 mark)	24	Find the percentage profit on a bicycle bought at 55,000Frw and sold at 66,000Frw. (2 marks)
25	The total surface area of a sphere is 5,544cm^2. Find its volume. (2 marks)	26	In the triangle ABC, $\overline{AD}$ is perpendicular to $\overline{BC}$, $\overline{AB} = \overline{AC}$ and angle ABC = 45°. (a). Find the size of angle CAD. (2 marks) 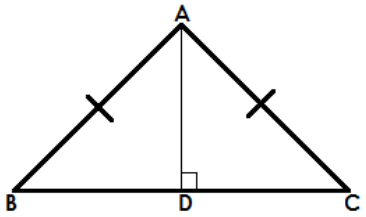 (b). What is the name given to the triangle ABC? (1 mark)

27 Arrange the following fractions in ascending order:

0.42, $\frac{11}{25}$, $\frac{12}{30}$, 0.41

(3 marks)

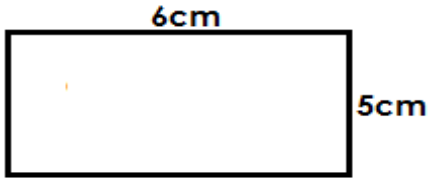

28 A rectangular flower garden is represented by a scale drawing below with a scale 1cm representing 10m.

Calculate: (3 marks)

(a). the actual length of the garden.

(b). the actual width of the garden.

(c). the surface area of the garden.

29 An interest of 20,000Frw was made after 2 years at a simple interest rate of 10% per year. Find the amount of money invested. (3 marks)

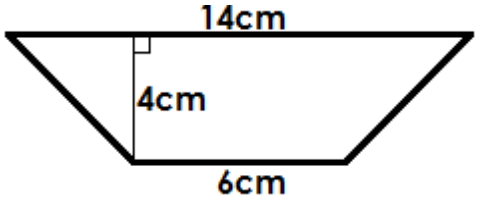

30 The figure below is a trapezium. Find its area. (3 marks)

31 (a). If a = ¯1, b = 2 and c = 3, find the value of $2a^2b - ac$. (2 marks)

(b)

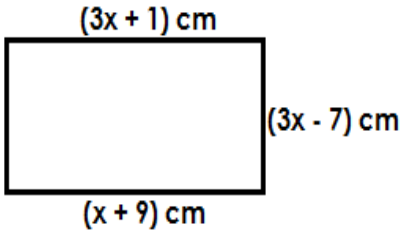

. Observe the figure below and answer the questions that follow.

(a). Name the figure. (1 mark)

(b). Calculate the value of x. (2 marks)

(c). Calculate the perimeter and the surface area of the figure. (2 marks)

32 A sum of 3,000,000Frw is invested for 2 years at a compound interest of 5% per year. What is the

(a). interest after 2 years? (5 marks)

(b). Amount of money after 2 years? (2 marks)

33 The height of a cylinder is 10cm and its base circumference is 44cm. $\left(\pi = \frac{22}{7}\right)$. Find the

(a). Volume of the cylinder. (3 marks)

(b). Total surface area of the cylinder. (4 marks)

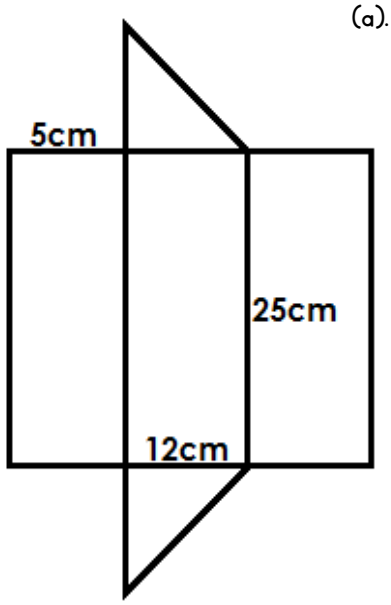

34 The figure below shows the development (net) of a certain prism.

(a). Calculate the volume of the prism. (2 marks)

(b). Calculate the total surface area of the prism. (5 marks)

35 Below are marks scored by 20 pupils in a Mathematics test marked out of 20 marks.

10	11	12	15	8	11	16	10	12	10
11	12	8	10	16	10	8	10	8	12

(a). Complete the frequency table below. (4 marks)

Marks (x)	Frequency (f)	(fx)
	Total f =	Total fx =

(b). Find the mode mark. (1 mark)

(c). Calculate the mean mark. (2 marks)

MATHEMATICS PLE 2013 EXTRACT

PUPIL'S COMPLETE INDEX NUMBER

Province/city	District	Sector	School	Pupil

PUPIL'S FULL NAME

Sur name : _____

Other names : _____

1	Add: 2,045 + 1,055 + 900 (2 marks)	2	Write in words: 3,005 (2 marks)
3	Add: 200g + 0.04kg = _____ dag (2 marks)	4	Find the size of angle a in the figure below: (2 marks) 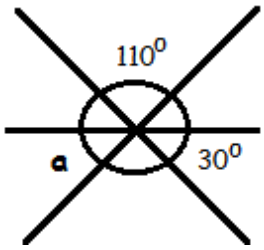
5	Calculate: 0.84 × 25 (2 marks)	6	Simplify completely: $\frac{3}{7} \div \frac{9}{14}$ (2 marks)
7	Find the value of m in the equation: 3m − 4 = 5 (2 marks)	8	Write the next two numbers in the following sequence: (2 marks) 1, 4, 9, _____, _____
9	Divide 10, 000Rwf in the ratio 3:7 (2 marks)	10	Decrease 200kg by 20%. (2 marks)

11

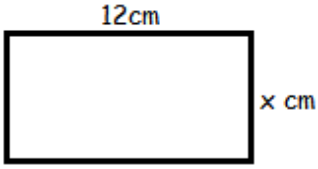

The perimeter of the rectangle below is 40cm. Find x. (2 marks)

12 The cost of 2kg of beans is 620Rwf. Find the cost of 8kg of the beans. (2 marks)

13 A number is increased by 20%. If the new number is 2,400, find the original number. (2 marks)

14 Find and fill in the missing numbers in the table below. (2 marks)

4	7	6	_____
9	_____	13	21

15

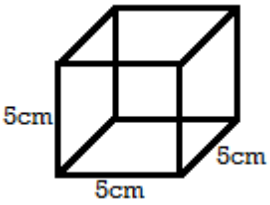

The solid below is of a cube with a mass of 200g. Find its density. (2 marks)

16 Find the highest common factor (HCF) of 12, 15 and 21. (2 marks)

17

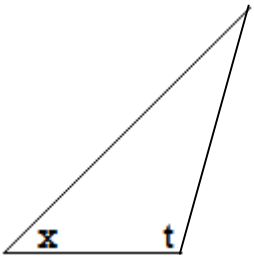

Using a protractor measure angle x and t. (2 marks)

(a). Angle x =

(b). Angle t =

18 A man buys a car at 3,000,000Rwf and sells it at 3,900,000Rwf. What is the percentage profit? (2 marks)

19 Simplify completely: $1\frac{1}{4} \times 1\frac{1}{15}$ (2 marks)

20 Find the circumference of a circle whose radius is 5cm and $\pi = 3.14$ (2 marks)

21 If a = ¯1, b = 2 and c = ¯3, find the value of: ab + 2ac (2 marks)

22 How many lines of symmetry does a square have? (1 mark)

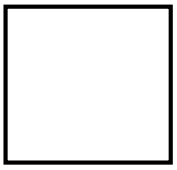

Draw the lines of symmetry in the square below. (1 mark)

23	Calculate: 2h 12 min − 1h 50min (2 marks)	24	How many 500ml bottles can be filled from 2 litres of water? (2 marks)
25	Electricity poles are fixed 50m apart along a distance of 4,500m. How many poles are fixed? (2 marks)	26	The sum of three consecutive odd numbers is 39. Find the three numbers. (3 marks)
27	Calculate and express the answer in base ten: $111_{two} + 102_{three}$ (3 marks)	28	Six (6) men complete working in 4 days. How many days will 8 men complete the same work? (3 marks)
29	Arrange the following in ascending order: (3 marks) $\frac{3}{7}$; $\frac{5}{14}$; $\frac{13}{28}$	30	Set E = { 2, 3, 4, 6, 7 } and set F = { 1, 3, 5, 7, 8 }. Represent set E and set F on a Venn diagram showing the members of the different subsets. (3 marks)
31	(a). Solve: $\frac{2x}{4} - \frac{x+1}{3} = 2$ (3 marks)		

(b)

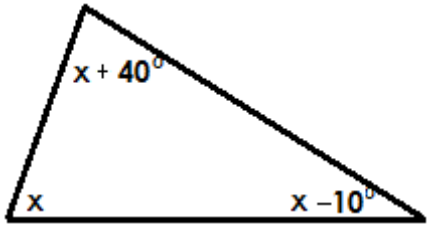

. Find the size of each angle in the figure below: (4 marks)

32 (a). Simple interest of 20,000Rwf was made for two years at 10% profit per year. Find the capital. (3 marks)

(b). 8kg of beans costing 250Rwf per kilogram are mixed with 12kg of another type of beans. If the cost of the mixed beans is 280Rwf per kilogram, find the cost of 1kg of the second type of beans. (4 marks)

33 Town A and B are 300km apart. A car leaves town A at 8:00am for town B. At the same time a bus leaves town B for town A. The speed of the car is 90km/hr. And the speed of the bus is 60km/hr.

(a). At what distance in km from town A will the car meet the bus? (5 marks)

(b). At what time do the two vehicles meet? (2 marks)

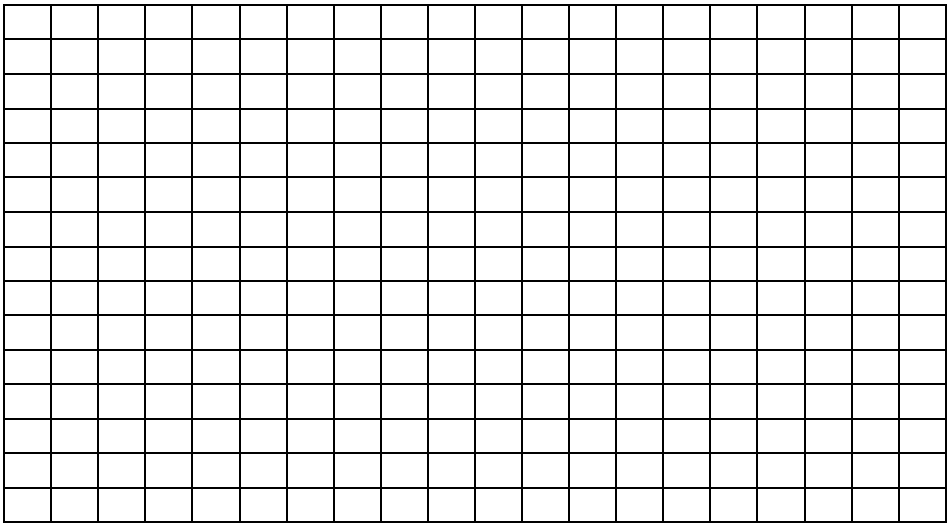

34 The following are the coordinates of points: (0,0), (1,2) and (3,6).

(a). On the graph paper, draw y-axis and x-axis (graduate the axes). (2 marks)

(b). Plot those points on the graph and join them with a line. (4 marks)

(c). If A (x, 3) is a point on the graph, find x. (1 mark)

35	The following are ages of 10 people: 35, 33, 36, 42, 33, 35, 40, 33, 40, 33. Make a frequency table and calculate the mean age. (7 marks)

MATHEMATICS PLE 2012 EXTRACT

PUPIL'S COMPLETE INDEX NUMBER

Province/city	District	Sector	School	Pupil

PUPIL'S FULL NAME

Sur name : _____

Other names : _____

1	Find the next two numbers in the following sequence: (2 marks) 4, 7, 10, _____, _____	2	Calculate: $340 \times 4 \div 170 \times 4$ (2 marks)
3	Find the area of a square whose perimeter is 20cm. (2 marks)	4	Simplify: $\frac{1}{3} + \frac{1}{4} + \frac{5}{12}$ (2 marks)
5	Share 7000frw between two students in the ratio of 2:5. (2 marks)	6	Express 140 as a product of its prime factors. (2 marks)
7	Arrange the following in ascending order: (2 marks) $\frac{2}{5}$; $\frac{1}{3}$; $\frac{3}{7}$	8	Calculate the area of a parallelogram whose length is 10cm, height is 4cm and width is 6cm. (2 marks)

9	The price of petrol was increased by 2% per litre. Find the new price of 1 litre of petrol if the old price was 990frw. (2 marks)	10	Solve the equation: $2x + 4 = 8 - 2x$ (2 marks)
11	The perimeter of a rectangle is 36cm. Find it's area if its width is 6cm. (2 mks)	12	Add and give the answer in base two: $1011_{two} + 5_{ten}$ (2 marks)
13	Set A = {2, 3, 5, 7, 11} and set B = {10, 5, 2, 4}. (a). Find A∪B (1 mark) (b). Find A∩B (1 mark)	14	Find the value of x in the figure below. (2 marks) 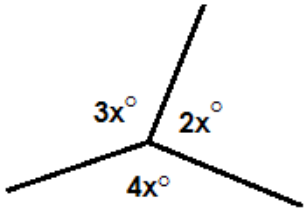
15	Find the area of a semi-circle whose diameter is 0.14dm. $\left(\pi = \frac{22}{7}\right)$ (2 marks)	16	Taxi starts from Kigali at 8 : 05am and travels at an average speed of 60km/hr until 9 : 00am. What distance has the taxi travelled? (2 marks)
17	In the figure below, find angles ***m*** and ***n***. (2 marks) 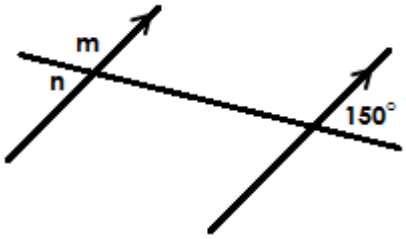 	18	Write a pair of; (a). Complementary angles. (1 mark) (b). Supplementary angles. (1 mark)

19	There is enough food for 3 people for 12 days. How many days would this food last if there were 9 people? (2 marks)	20	The base of a right angled triangle is 8cm and the hypotenuse is 10cm. Find the height of the triangle. (2 marks)
21	Find angle x in the figure below. (2 marks) 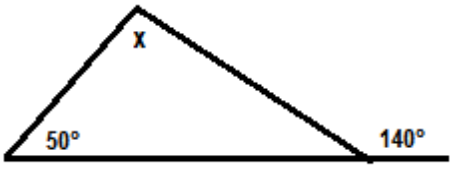 	22	Draw an angle of 60° at point A on the line below. Use a ruler, a pair of compasses and a pencil only.(2 marks) 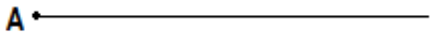
23	A shirt was sold at 20% loss for 8000Frw. What was the cost price? (2 marks)	24	How many lines of symmetry does; (a). A rhombus have? (1 mark) (b). an isosceles triangle have? (1 mark)
25	The cost of a book is 5000frw. How many books can be bought with 24,000frw? (2 marks)	26	Given that $x = {}^{-}2$ and $y = 3$, find the value of $2x^2 + xy - x$ (3 marks)
27	The perimeter of the base of a cylinder is 31.4cm. Find the volume of the cylinder if the height is 10cm. $(\pi = 3.14)$ (3 marks)	28	An interior angle of a regular polygon is 150°. How many sides does the polygon have? (3 marks)

29	A man spent $\frac{1}{8}$ of his salary on fees and $\frac{2}{5}$ of the salary on a car loan. He remains with 380 000frw. What is the man's salary? (3 marks)	30	A Pie chart represents goats, cows and pigs on a farm. The angle representing pigs on the Pie chart is 45°. There are 40 pigs and 120 cows on the farm. How many goats are there on the farm? (3 marks)

31 Kigali is 50km from Rwamagana. A car leaves Kigali for Rwamagana at 7:30am and travels at an average speed of 45km/hr. At the same time, a taxi leaves Rwamagana for Kigali and travels at an average speed of 30km/hr.

(a). Find the distance from Kigali where the two vehicles meet. (5 marks)

(b). At what time do the two vehicles meet? (2 marks)

32. Use quick method to calculate: (7 marks)

642×50	2224×49	16999×99	4444×25

33 The table below shows the results of football matches played by a school football team.

Number of goals scored	0	1	2	3	4
Number of matches played	3	2	2	3	0

Complete the frequency table below and calculate the mean number of goals per match.

Number of goals (x)	Frequency (f)	(fx)
0		
1		
2		
3		
4		
Total		

Mean goals per match =

34 90 000frw is kept at 10% p.a compound interest. Find the amount kept after 3 years. (7 marks)

35 The information shows two types of beans and their costs per kilogram.

Type	Quantity	Cost per kg
A	300kg	300Frw
B	X kg	400Frw

What is the value of **X** which would make the cost of one kilogram of the mixture 340 Frw? (7 marks)

MATHEMATICS PLE 2011 EXTRACT

PUPIL'S COMPLETE INDEX NUMBER

Province/city	District	Sector	School	Pupil

PUPIL'S FULL NAME

Sur name : _____

Other names : _____

1	Simplify completely: $\frac{4 \times 12 \times 21}{3 \times 18 \times 14}$ (2 marks)	2	Add and correct your answer to two decimal places: $0.451 + 1.002$ (2 marks)
3	Calculate: 2hr 24min − 1hr 56min. (2 marks)	4	Find the next two numbers in the sequence. (2 marks) 2, 6, 18, 54, _____, _____
5	Calculate: $\frac{3}{7}$ of 21 (2 marks)	6	Which of these fractions is the smallest? $\frac{9}{12}$, $\frac{14}{49}$, $\frac{21}{147}$ (2 marks)
7	Find the area of a square whose perimeter is 44cm. (2 marks)	8	Decrease 50 litres of milk by 30%. (2 marks)

9	Simplify: $6x^2y^4 \div 3xy^2$ (2 marks)	10	If a = 2, b = ¯1 and c = 3, find the value of; ab + 3c (2 marks)
11	Increase 18,000frw in the ratio of 5:3 (2 marks)	12	The side of a regular octagon is 6cm. Calculate the perimeter of the octagon (2 marks)
13	Write in words: 2,450,005frw. (2 marks)	14	4kg of rice are enough for 3 men. How many kg of rice are enough for 12 men? (2 marks)
15	Find the simple interest on 3,000,000frw if the interest rate is 10% per year for 2 years. (2 marks)	16	Use a ruler, a compass and a pencil to bisect the angle below. (2 marks) 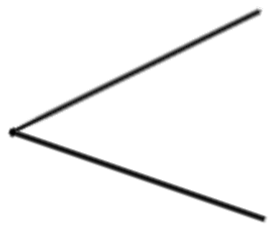
17	The height of a triangle is 7cm and the base is 4cm. Find the area of the triangle (2 marks)	18	A piece of wood is in the shape of a semi-circle of diameter 70cm. Calculate the perimeter of the wood. ($\pi = \frac{22}{7}$) (2 marks)
19	A boy is 3 years older than his sister. The sum of their ages is 25 years. How old is the sister?(2 marks)	20	An exercise book costs 200frw. How many exercise books can be bought with 2,100frw? (2 marks)

21	Calculate the volume of a cube with side 6.3cm. (2 marks)	22	A father is visiting his child studying in United States. How many dollars can he buy with 11,000,000frw if 550frw buy one dollar? (2 marks)
23	A bundle of 2000 Rwanda francs notes are arranged in their serial numbers starting with AR0212461 to AR0212480. How many 2000 notes are there? (2 marks)	24	Find the area of a rhombus whose diagonals are 12cm and 18cm.(2 marks)
25	Simplify completely: $\frac{\sqrt{27}\,x\sqrt{75}}{5}$ (2 marks)	26	Musa buys a cow for 110,000frw. He sells it at a profit of 10% after paying a tax of 5% on the selling price. What is the selling price? (3 marks)
27	300,000frw is invested at 5% per year compound interest. Find the amount of investment after 2 years. (3 marks)	28	Find the total surface area of a rectangular block whose width is 12cm, length is 19cm and height is 7cm. (3 marks)
29	10kg of beans are mixed with 20kg of maize. One kg of the mixture costs 160frw. If the cost of one kg of maize is 140frw, find the cost of one kg of beans. (3 marks)	30	6 men can cultivate a field in 2 days. How many days will 4 men take to cultivate the same field? (Assume all men are working at the same rate) (3 marks)

31 (a). Solve the equation: $\frac{4x - 2}{5} = \frac{x}{2} + 2$ (4 marks)

(b). Remove the brackets and simplify completely: 3(m – 2n) – 2(m – 4n) (3 marks)

32 Simplify completely: $\frac{\left(\frac{4}{15} \div \frac{8}{45}\right)+\left(\frac{5}{7} \times \frac{14}{15}\right)}{\frac{26}{9}}$ (7 marks)

33 Below are marks scored in a test:

10 5 13 7 13 5 12 10 10 7 9 13 12 13 10 11 9 11

(a). Complete the frequency table below using the above marks. (3.5 marks)

No. of pupils x	Frequency f	fx
5		
7		
9		
10		
11		
12		
13		
	Sum f =	Sum fx =

(b). Find the sum of fx. (2 marks)

(c). Calculate the mean mark. (1.5 marks)

34 (a). Calculate and leave the answer in binary (base two): 1011two + 110two (2 marks)

(b). Convert 72ten to base three (5 marks)

35	Set A = { a, b, c, d, e, f } and Set B = { the letters in the word **surfaces** } (a). List the members of set B (2 marks) (b). List the members of A∩B (2 marks) (c). List the members of A∪B (3 marks)
36	Find the area of the right angled trapezium below if it's perimeter is 24cm. 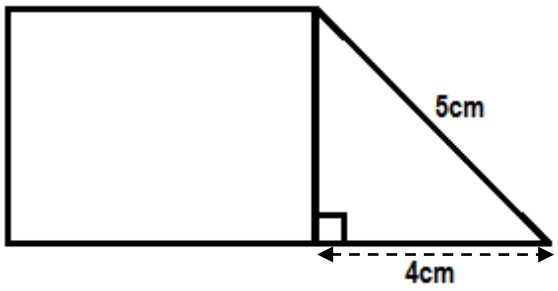
37	A and B are two towns 170km apart. A bus leaves town A for town B at 9:00 am travelling at 56km/hr. A car leaves town B for town A at 9:00 am travelling at 80km/hr. (a). At what distance from town A do the two vehicles meet? (5 marks) (b). Find the time the two vehicles meet. (2 marks)

MATHEMATICS PLE 2010 EXTRACT

PUPIL'S COMPLETE INDEX NUMBER

Province/city	District	Sector	School	Pupil

PUPIL'S FULL NAME

Sur name : _____

Other names : _____

1	Calculate: 55 x 112 – 12 x 55 (2 marks)	2	What is the place value of 4 in 85421? (2 marks)
3	Arrange the following numbers from the smallest to the largest: 0, ¯1, ¯8, 11, 17 (2 marks)	4	Calculate 0.031 x 1.1 giving the answer corrected to 2 decimal places (2 marks)
5	Complete: 0.4 litres = _____ cm^3 (2 marks)	6	Write the next two missing numbers in the sequence: (2 marks) 2, 8, 14, _____, _____
7	A car uses 4 litres of petrol to travel 60km. How many km will it travel if it uses 16 litres? (2 marks)	8	Find the Lowest Common Multiple of 15, 24 and 40. (2 marks)

9 Express 48 in terms of its prime numbers. (2 marks)

10 Solve the equation:
$4(x+1) = 2x + 7$ (2 marks)

11 Increase 240kg by 9%. (2 marks)

12 Find the perimeter of a square whose area is 625 cm^2. (2 marks)

13 Complete the table below: (2 marks)

4	6	7	------
9	13	------	25

14 In a sale, goods are sold for $\frac{3}{4}$ of the usual price. What is the sale price for a pair of shorts whose usual price is 2000 Frw. (2 marks)

15 Simplify: $4x^4y^3 \times 2x^2y^2$ (2 marks)

16 To make one cake you use 1.25kg of flour. How many kg of flour will be used to make 6 cakes? (2 marks)

17 Find the circumference of a circle with the diameter of 30cm and $\pi = 3.14$. (2 marks)

18 Decrease 150m in the ratio 3:25.
(2 marks)

19 Ten men can dig a garden in 4 days. How many days would it take eight men to dig the same garden? (2 marks)

20 The angles of a triangle are 80°, 30° and $x°$. Find the value of $x°$. (2 marks)

21	1,200,000frw is banked at 8% per year simple interest. Find the interest after 3 years. (2 marks)	22	Write 45 in Roman numerals. (2 marks)
23	Calculate the area of the rectangle below: (2 marks) 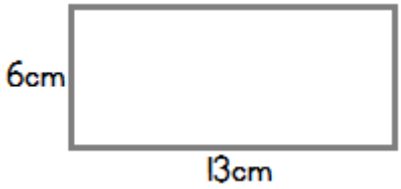 	24	Workout: 45kg + 65g + 1000mg = _____ g (2 marks)
25	The base area of a cube is 64cm^2. Calculate the volume of that cube. (2 marks)	26	If the cost price of a goat is 5000frw and the selling price of the same goat is 6000frw. What is the percentage profit? (3 marks)
27	If the average of 12, x and 8 is 9. What is the value of x? (3 marks)	28	If a car travels 45km in 50 minutes. How many km does it travel in 2 hours? (3 marks)
29	Simplify: $\left(\sqrt{64}-\sqrt{25}\right)\div\sqrt{9}$ (3 marks)	30	The following are the ages of 10 pupils: 11, 12, 12, 13, 11, 14, 15, 11, 12, 11 (a). Find the mode age (1 mark) (b). Find the average age (2 marks)
31	A trader banks 1,000,000frw at a compound interest of 6% per year. Find the amount of money after 3 years. (7 marks)		

32	The figure below is of a right angled triangle. Find it's area. (7 marks) 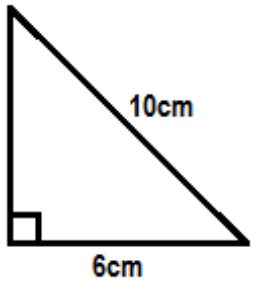
33	The base of a triangular prism is a right angled triangle. The base of the triangle is 4cm and height is 3cm. (a). Find the height of the prism if it's volume is $48cm^3$. (3 marks) (b). Calculate the total surface area of the prism. (4 marks)
34	(a). If 20kg of beans mixed with maize contains 8kg of beans. How many kg of maize will be found in 35kg of maize mixed with beans? (4 marks) (b). 50 children have enough food for 18 days. How long would this food last if the number of pupils was 30? (3 marks)
35	(a). Solve: $\frac{2(2x-1)}{3} = \frac{3(x+3)}{2}$ (4 marks) (b). If m = $^-2$, n = 3 and p = 5, find the value of: $2m^2 - 3n + 2p$ (3 marks)
36	(a). Using a ruler and a pair of compasses only, draw a triangle ABC in which line AB = 6.2cm, line BC = 5.0cm and angle ABC = 60°. (5 marks)

(b). Measure using a protractor;

(i). Angle BCA and angle BAC (1 mark) (ii). Length AC (1 mark)

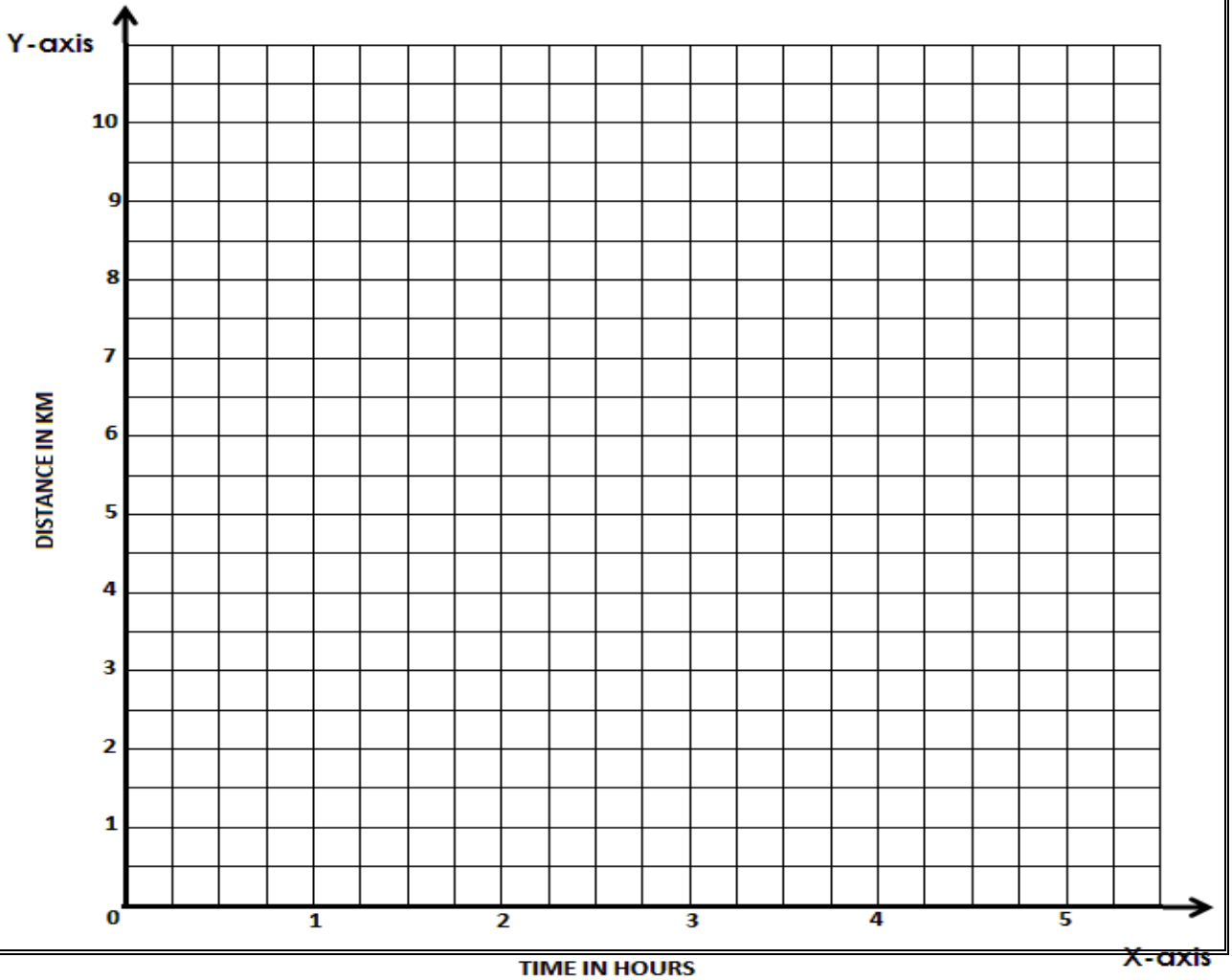

37 Use the table below and plot a graph of y against x. (7 marks)

x	1	2	3	4	5
y	2	4	6	8	10

MATHEMATICS PLE 2009 EXTRACT

PUPIL'S COMPLETE INDEX NUMBER

Province/city	District	Sector	School	Pupil

PUPIL'S FULL NAME

Sur name : _____

Other names : _____

1	Calculate 246 + 309 + 254 - 209 (2 marks)	2	Find one fifth of 300g of sugar (2 marks)
3	Divide 0.04 by 5 (2 marks)	4	Workout: (2 marks) 3hrs 10mins — 1hr 40mins = ___mins
5	Which of these statements are true; (2 marks) $-2 < -5$; $0 > -1$; $-6 > -4$; $-5 < -1$	6	What is the complement of 27°? (1 mark) (b). What is the supplement of 135°? (1 mark)
7	In a school hall there are 43 rows each containing 14 chairs. How many people can fit in the hall? (2 marks)	8	Workout : $^{-}159 - (^{-}467)$ (2 marks)

9	Express $\frac{5}{6}$ of 24 as a fraction of 40. (2 marks)	10	What is the sum of the first six prime numbers? (2 marks)
11	Workout 3.2km + 67dm + 234cm = ____m (2 marks)	12	Increase 800 in the ratio 11:5 (2 marks)
13	Express $\frac{7}{16}$ as a percentage (2 marks)	14	Simplify $x^3y^5 \div x^1y^3$ (2 marks)
15	Sketch a square and draw all the lines of symmetry it has. (2 marks)	16	On a map, a distance of 5cm represents 1.5km. Find the scale of the map. (2 marks)
17	Find the circumference of a circle whose radius is 42cm. ($\pi = \frac{22}{7}$) (2 marks)	18	Solve the following equation (2 marks) $3x + 7 = 5x + 13$
19	The simple interest on a loan of 170000Frw after 9 months is 30600Frw. Find the interest rate per annum. (2 marks)	20	Calculate the area of a triangle with height 6cm and base 8cm (2 marks)

21	The radius of the base of a cylinder is 7cm and it's height is 10cm. Find the volume of the cylinder. ($\pi = \frac{22}{7}$) (2 mks)	22	Calculate $\frac{2}{7} \div \left(\frac{2}{3} + \frac{4}{7}\right)$ (2 marks)
23	The lights flash at intervals of 4s, 6s and 10s respectively. If they are started together, how soon after will they next flash again together? (2 mks)	24	A square has the same area as a rectangle with sides of 9cm by 16cm. What is the length of the side of the square? (2 marks)
25	The ages of 4 children are 12 years, 13 years, 15 years and x years. Find x if the average age of the 4 children is 12.5 years. (2 marks)	26	The selling price of 8kg of sugar is 4320Frw. Find the cost price if the loss is 10%. (3 marks)
27	The angles of a quadrilateral are x°, $(x + 10)^\circ$, $2x^\circ$ and $3x^\circ$. Find the size of each angle. (3 marks)	28	90000Frw is invested at 12% p.a compound interest. Find the amount after 2 years. (3 marks)
29	100kg of beans costing 200Frw per kilogram is mixed with 80kg of beans costing 245Frw per kilogram. Find the cost of one kilogram of the mixture. (3 marks)	30	Three children share 60 sweets in the ratio of 11:10:9. How many sweets did each child get? (3 marks)

31	In a school, there are 180 school boys, 160 school girls and 20 teachers. Represent this information on a pie chart. (7 marks)
32	(a). If the mass of a metal is 12g when the volume is $8cm^3$, find the mass of the metal when the volume is $9cm^3$. (4 marks) (b). If p varies inversely as q and p = 4 when q = 6, find p when q = 8. (3 marks)
33	(a). Solve: $\frac{2x - 4}{3} = \frac{x + 9}{7}$ (4 marks) (b). Find the value of: $m^3 - mn^2 + ny^2$, if m = $^-2$, n = 3 and y = $^-5$. (3 marks)
34	(a). Using a ruler, a pair of compasses and a protractor, construct, accurately, a triangle ABC given lines AB=6cm, BC=7cm and angle ABC=65°.(4 marks) b). Measure and state (3 marks) (i). The length of line AC (ii). The angle BAC (iii). The angle ACB

35	Simplify completely: $\dfrac{\left(3\frac{1}{2} \times 1\frac{1}{4}\right) \div \left(2\frac{1}{2} - 1\frac{3}{4}\right)}{2{\cdot}3 \div 4{\cdot}6}$ (7 marks)
36	Karimba's age is 3 times Rukundo's age. If the total age of Karimba and Rukundo is 20 years, find how many times Karimba will be as old as Rukundo in 5 years' time. (7 marks)
37	(a). Plot the following points on a graph paper and join them with a line: A(0, 2), B(1, 3), C(2, 4), D(3, 4) and E(3, 0). (3 marks) (b). Shade the area under the graph and calculate it. (4 marks)

MATHEMATICS PLE 2008 EXTRACT

PUPIL'S COMPLETE INDEX NUMBER

Province/city	District	Sector	School	Pupil

PUPIL'S FULL NAME

Sur name : _____

Other names : _____

1	Calculate 600 x 0.75 + 0.25 x 600 (2 marks)	2	Write in figures: Eleven million eleven thousand and eleven (2 marks)
3	Calculate and express your answer in ordinary fraction: $1\frac{1}{5} + 0.3$ (2 marks)	4	Simplify: 2x + 5y – 3x + y – 4x + 5x (2 marks)
5	Add and express the answer in hours: 61min 10s + 58min 50s (2 marks)	6	How many twelfths are equivalent to one-third? (2 marks)
7	Solve: 5x – 10 = 2x – 7 (2 marks)	8	Find the square root of 1296 (2 marks)
9	Write the next two numbers in the following sequence: 2, 5, 10, 17, _____, _____ (2 marks)	10	Complete the table below: (2 marks)

12	16	20	24
9	_____	15	_____

11	A ship leaves port A at twelve noon on Monday and sails to port B. After a hundred hours, the ship arrives at port B. (2 marks)	12	Use < or > to complete the following statement: $\frac{7}{20}$ _____ $\frac{11}{30}$ (2 marks)

	(a). At what time does the ship arrive at port B? (b). On which day of the week does the ship arrive at port B?		
13	5kg of sugar were reduced by 1.5kg. In what ratio was the sugar reduced? (2 marks)	14	Find the simple interest on 300 000frw for 4 months at 8% interest rate per year. (2 marks)
15	Find the curved surface area of a cylindrical tube with radius 3.5cm and height 15cm. $\left(\pi = \frac{22}{7}\right)$ (2 marks)	16	The following are marks scored by 9 pupils: 25, 30, 29, 25, 28, 25, 27, 28 and 30. Find (a). The mode mark (1 mark) (b). The median mark (1 mark)
17	A cow was sold at a profit of 5% for 525,000frw. What was the cost price? (2 marks)	18	500g of bread contains 5g of salt. How much salt is contained in 150g of the bread? (2 marks)
19	The perimeter of a square is 100cm. Find the area of the square. (2 marks)	20	The interior angle of a regular polygon is 150°. How many sides does the polygon have? (2 marks)
21	Add and express the answer in square metres: 2.5ha + 11,000dm^2 (2 marks)	22	The diameter of a base of a cone is 6cm and the height is 14cm. Calculate the volume of the cone. $\left(\pi = \frac{22}{7}\right)$ (2 marks)

23	The mass of a solid is 178g and its density is 8.9g/cm^3. Calculate the volume of the solid. (2 marks)	24	Trees are planted in a straight line on a stretch of land 2.16km. The distance between a tree and the next tree is 1.8m. Find the number of trees planted. (2 marks)
25	Find the value of: 4m + 2x – y if m = ¯2, x = 0 and y = ¯3. (2 marks)	26	At 40km/hr, a cyclist can complete a journey in 10 minutes more than at 60km/hr. How long is the journey? (3 marks)
27	Share 350,000frw between John, Mary and Joy so that Joy receives $\frac{1}{2}$ of what Mary receives and Mary receives 2 times as much as John receives. (3 marks)	28	Find the amount of money if 1,000,000frw is invested at 12% per year compound interest for 2 years. (3 marks)
29	Arrange the following fractions in ascending order: $\frac{2}{5}$, $\frac{4}{9}$, $\frac{11}{40}$ (3 marks)	30	The ratio of angles of a triangle is 4:3:2. Find the three angles. (3 marks)
31	Calculate the total surface area of the prism below. (7 marks) 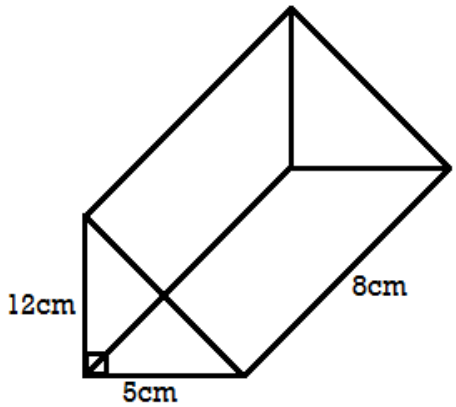		

32	Solve: (a). $4(x-1) = 2(x+4)$ (4 marks) (b). $\frac{x}{3} + 1 = \frac{x-2}{2}$ (3 marks)
33	120kg of beans costing 200frw per kilogram is mixed with a second type of beans costing 240frw per kilogram. How many kilograms of the second type of beans are needed to make the cost of 1kg of the mixture to be 210frw? (7 marks)
34	Simplify completely: $\left(1\frac{1}{4} - \frac{7}{10}\right) + \left(\frac{2}{3} + \frac{4}{9}\right) - \frac{1}{4}$ (7 marks)
35	The angles of a pentagon are x, $2x$, $2.5x$, $3x$, $3.5x$. Find the size of each angle. (7 marks)

36 Students were asked to name their favourite subjects at school. The results were as shown below.

Subject	Maths	History	Music	Physics	Religion
Number of pupils	2	4	5	1	3

Draw a histogram, on the graph paper below to show this information. (7 marks)

37 The sum of edges of a cube is 96cm.
Calculate:
(a). The total surface area of the cube. Express your answer in dm^2. (5 marks)

(b). The volume of the cube. (2 marks)

MATHEMATICS PLE 2007 EXTRACT

PUPIL'S COMPLETE INDEX NUMBER

Province/city	District	Sector	School	Pupil

PUPIL'S FULL NAME

Sur name : _____

Other names : _____

1	Simplify completely $\left(\frac{5}{6} \text{x } 2\right) \div \frac{1}{9}$ (2 marks)	2	Calculate $\frac{2}{3}$ of 900g and give your answer in kg (2 marks)
3	Express 858 as a product of its prime factors. (2 marks)	4	Solve: $3m + 4 = 5m - 2$ (2 marks)
5	Write 1960 in Roman numerals. (2 marks)	6	Find the Lowest Common Multiple of 21, 45 and 50. (2 marks)
7	Calculate the volume of a cube whose total surface area is 150cm^2. (2 marks)	8	Remove the brackets and simplify $\mathbf{5(2y + x) + 2(x - 4y)}$ (2 marks)

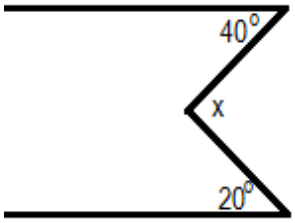

9 Find the value of angle marked x (2 mks)

10 Complete the table below (2 marks)

2	_____	8	12
5	17	65	_____

11 The sum of three consecutive odd numbers is 57. Find those three numbers (2 marks)

12 Simplify completely: $\frac{3.2 \text{ x } 2.8}{0.7 \text{ x } 8}$ (2 marks)

13 What number when increased by 15% becomes 3450? (2 marks)

14 Complete: (2 marks)
1hour 3minutes 2seconds = __seconds

15 A book costing 2400frw is sold at 2640frw. Calculate it's percentage profit (2 marks)

16 Show that 70470 is exactly divisible by 9 without using long division. (2 marks)

17 Find the value of $m^2 + 2ab - n$ if $m = 2, b = {}^{-}1, a = 3$ and $n = {}^{-}4$
(2 marks)

18 Share 28 000frw between John and Peter in the ratio of 2:3 respectively.
(2 marks)

19 One interior angle of a regular polygon is 120°. How many sides does the polygon have? (2 marks)

20 The volume of a substance is $60m^3$ and its density is $1.26kg/m^3$. Find the mass of the substance (2 marks)

21	The speed of a moving car is 60km/hr. The car maintains this speed for 1hour 20 minutes. What is the distance travelled by the car? (2 marks)	22	A chapter in a Mathematics text book is printed from page 141 to 212. How many pages is this chapter printed on? (2 marks)
23	Calculate the area of a triangle whose base is 7cm and height is 16cm. (2 marks)	24	5 men take 4 days to paint a house. How many days will 8 men take to paint the same house? (Assuming all men work at the same rate) (2 marks)
25	Write the next two numbers in the sequence below: (2 marks) 2, 4, 12, 48, _____, _____	26	A car travels 35km on 2.5 litres of petrol. How much does it cost to travel 280km if the cost of 1 litre of petrol is 600frw? (3 marks)
27	How many revolutions does a bicycle wheel of 70cm diameter make to cover a distance of 8.8km? $\left(\pi = \frac{22}{7}\right)$ (3 marks)	28	Calculate the area of the figure below (3 marks) 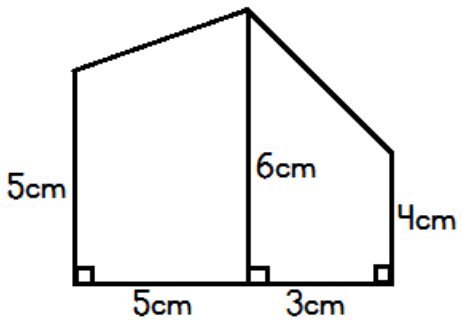

29	The cost of 3kg of potatoes and 4kg of beans is 840frw. The cost of 1kg of beans is 70frw more than the cost of 1kg of potatoes. Find the cost of 1kg of beans. (3 marks)	30	The simple interest on a capital of 800 000frw after 3 months is 12 000frw. Find the interest rate per year. (3 marks)
31	The diagonals of a rhombus are 10cm and 24cm. (a). Calculate the area of the rhombus. (3 marks) (b). Calculate the perimeter of the rhombus. (4 marks)		
32	Simplify completely: $\dfrac{\frac{1}{5} \times \left(6\frac{3}{4} - 4.75\right) \times \left(3.875 - 2\frac{3}{8}\right)}{(1.5 \times 1.5) \div 2\frac{1}{2}}$ (7 marks)		
33	David sold cars with a total value of 90 000 000frw for the importer. He received a 10% commission on the first 50 000 000frw and 3% on the rest. How much money does the importer receive if he pays a tax of 5%?		
34	(a). Solve: $\frac{2x-4}{x} - \frac{6x+2}{2x} = 0$ if x is not equal to 0. (b). The product of a number with four is equal to the sum of that number with 6. Find that number.		

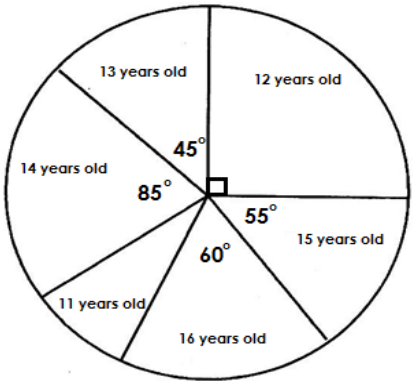

35 The pie chart below shows different ages of pupils in a certain primary school.

(a). If 10 students have 11 years each, how many pupils are represented in the pie chart?

(

12 years old	13 years old	14 years old	15 years old	16 years old

36 In the figure below, find the measure of unknown angles marked with letters. (7 marks)

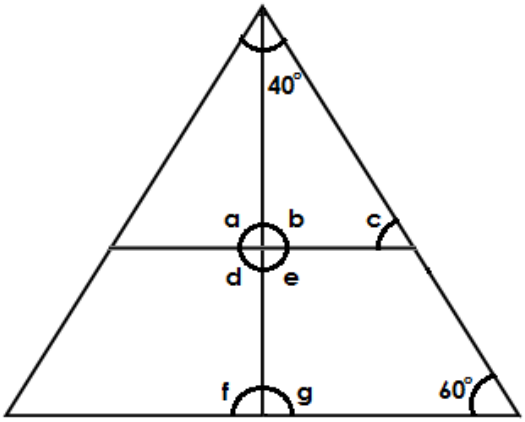

37 The graph below shows a journey of a person who visited a friend in another village.

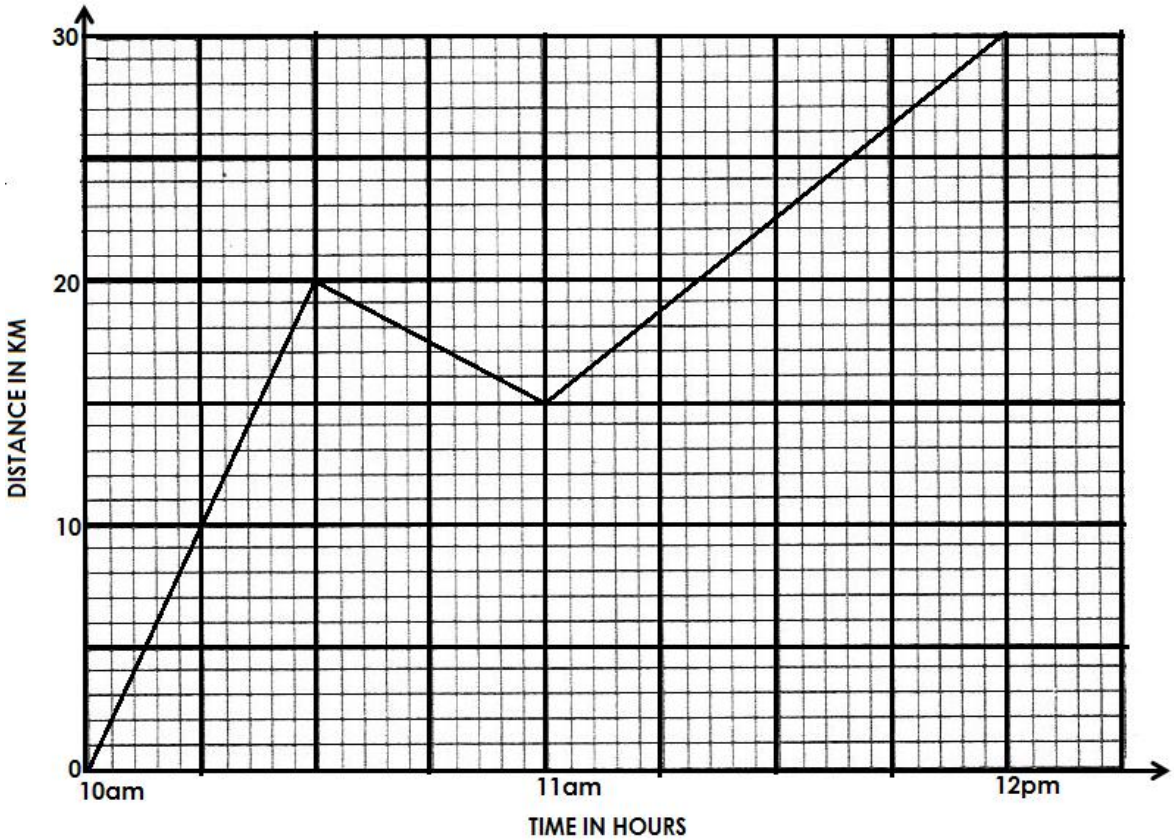

(a). How far did the person travel after 15 minutes?

(b). At what time did the person turn back towards his home?

(c). What distance does the person travel towards his home after turning back?

(d). How far was the person from his home 1 hour after starting the journey?

(e). Find the average speed for the whole journey

MATHEMATICS PLE 2006 EXTRACT

PUPIL'S COMPLETE INDEX NUMBER

Province/city	District	Sector	School	Pupil

PUPIL'S FULL NAME

Sur name : _____

Other names : _____

1	Calculate $(0.25 \text{ x } 600) + \left(40 \div \frac{5}{8}\right)$ (2 marks)	2	From the diagram below, find the size of angle x and y. (2 marks) 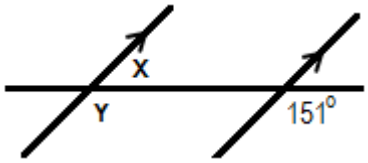
3	A car travels 100km in $1\frac{1}{3}$ hours. Find its average speed. (2 marks)	4	Solve: 2x — 4 = 5x — 10 (2 marks)
5	Simplify: $1\frac{5}{6} - \frac{7}{12}$ (2 marks)	6	Calculate the LCM of 15, 24 and 30 (2 marks)
7	Simplify: $4a^2b^3 \div 2ab^2$ (2 marks)	8	The sum of two numbers is 48 and their difference is 12. What are the two numbers? (2 marks)

9	Find the size of angle a below. (2 marks) 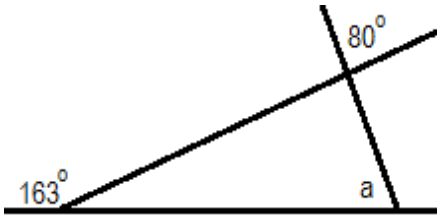 	10	What are the missing numbers in the calculation below? (2 marks) 3 ..... 6 ..... − ..... 7 ..... 5 2 2 5 9
11	Arrange these fractions in ascending order 0.54, $\frac{2}{3}$, $\frac{32}{80}$ (2 marks)	12	Write in short form: (2 marks) $3(x-2y)-2(x+y)+15y$
13	Calculate the HCD of 20, 50 and 70 (2 marks)	14	Simplify: $\frac{\sqrt{625}+\sqrt{225}}{4}$ (2 marks)
15	Complete the table below: (2 marks) 10 | 5 | 2 | 1 0.1 | ----- | 0.5 | -----	16	Express the following quantities as a ratio in the lowest terms: 160cm and 5metres. (2 marks)
17	What is the interior angle sum of a 15 sided polygon? (2 marks)	18	Calculate the area of a rectangle whose perimeter is 24cm and width is 2cm shorter than the length. (2 marks)

19	John made a simple interest of 40 000frw in 2 years at interest rate of 5% per year. How much money did John bank? (2 marks)	20	How many triangles are in the rectangle ABCD below? (2 marks) 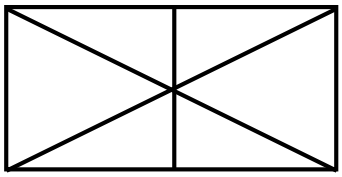
21	30 eggs weigh 1800g. How many g would 12 eggs weigh? (2 marks)	22	A map is drawn using a scale of 1cm to 5km.What length on the map represents 2km? (2 marks)
23	The selling price of a bicycle is 54,000Frw and the profit is 20%. What is the cost price? (2 marks)	24	Find the next two numbers in the following sequence. (2 marks) 1, 3, 12, 60, _____, _____
25	A pen and a pencil cost 150frw altogether. 4 pens and 5 pencils cost 650frw. How much would one pencil cost? (pens are of the same type so are the pencils) (2 marks)	26	Gatare banks 50 000frw at 8% per year compound interest. What is the interest for two years? (3 marks)
27	Suzan pays 1000frw for 2kg of sugar after a shopkeeper reduces the price by 20% per kg. What is the original price of 1 kg of sugar? (3 marks)	28	The perimeter of a semi-circle is 36cm. Calculate the area of the semi-circle. $\left(\pi = \frac{22}{7}\right)$ (3 marks)
29	A path of 40m long and 1.2 m wide is to be covered with square tiles of side 20cm.What is the number of tiles needed? (3 marks)	30	100kg of beans costing 180f/kg are mixed with 200kg of another type costing 150f/kg. What is the cost of 1kg of the mixture? (3 marks)

31	The figure below is of a right angled triangle. (7 marks) (a). Calculate it's perimeter (b). Calculate it's area 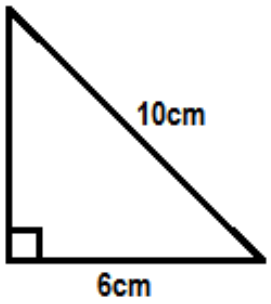
32	(a). Solve: $\frac{x+1}{4} = \frac{x+3}{5}$ (4 marks) (b). Use the answer from part (a) question and find the value of: $\frac{x^2 - 2x - 14}{x}$ (3 marks)
33	A hollow pipe of length 10m has an inner diameter of 40cm and an outer diameter of 44cm. Calculate the volume of the pipe material. $(\pi = 3.14)$ (7 marks)
34	A water tap can fill a tank in 5 hours. A second water tap can fill the tank in 7 hours. How long would the two taps take to fill the tank if they are turned on at the same time? (7 marks)

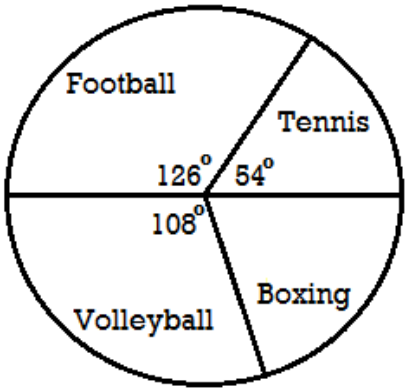

35 40 students were asked their favourite sports. The Pie chart represents the angles for the various sports. Find the number of students who like each sport. (7 marks)

36 A hotel uses 10kg of rice per day. The cost of rice per kg is 600frw.

(a). How many kg of rice does the hotel use per week? (2 marks)

(b). How much money does the hotel pay for rice per week? (2 marks)

(c). The hotel budget for rice per week is 50 000frw. What percentage of money is not used per week? (3 marks)

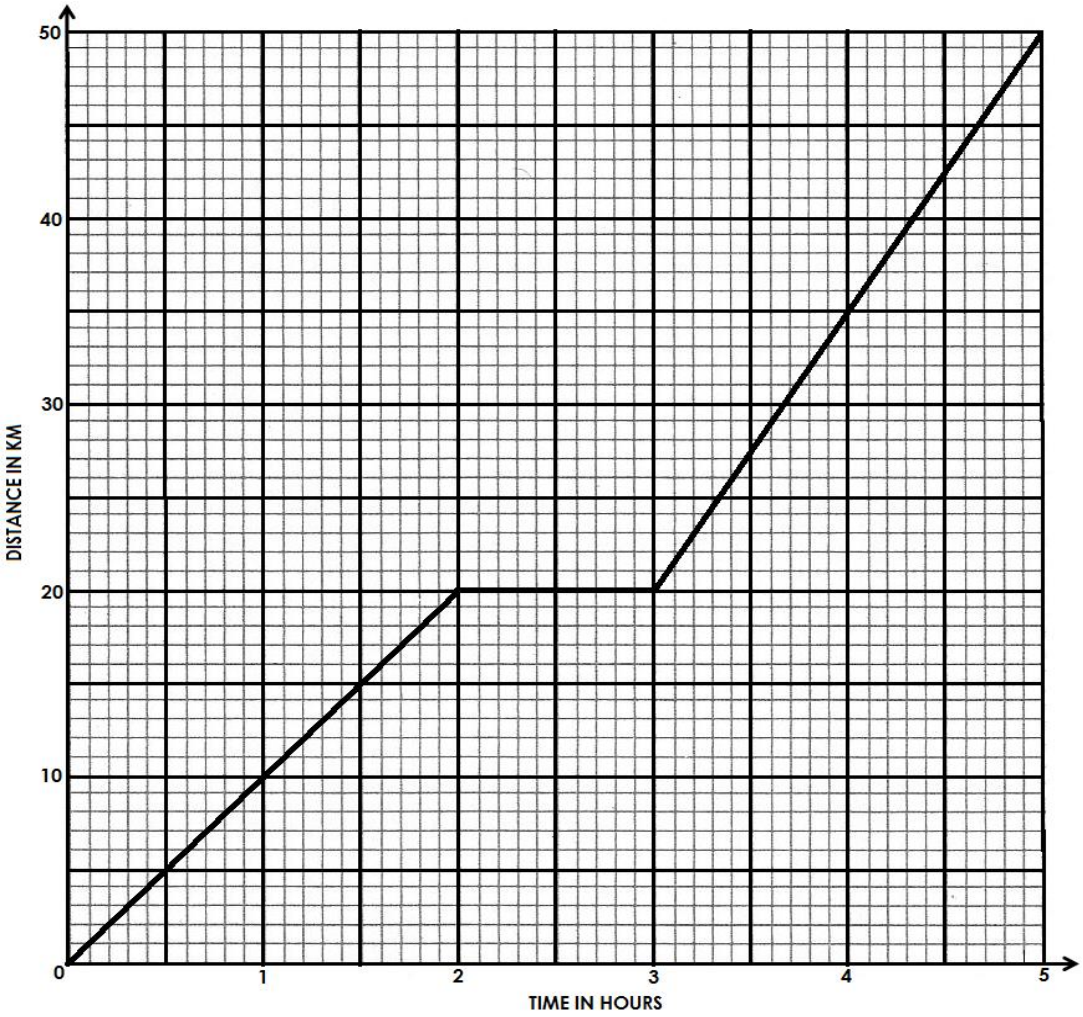

37 The graph below shows the movement of a car

From the graph answer the following questions.

(a). How far has the car travelled in 6 minutes? (1 mark)

(b). What time does the car take to travel 15km? (1 mark)

(c). For how long does the car stop? (1 mark)

(d). Find the average speed of the car. (4 marks)

MATHEMATICS PLE 2005 EXTRACT

PUPIL'S COMPLETE INDEX NUMBER

Province/city	District	Sector	School	Pupil

PUPIL'S FULL NAME

Sur name : _____

Other names : _____

1	Simplify completely: $\left(2\frac{1}{3} \times \frac{9}{14}\right) + \frac{3}{4}$ (2 marks)	2	Solve: $8x - 7 = 2x + 5$ (2 marks)
3	Divide 10 000kg in the ratio 3:7 (2 marks)	4	Calculate the HCF of 45 and 60. (2 marks)
5	Remove the brackets and simplify the following: (2 marks) $4(m - 3n + 3) - 3(m - n + 4)$	6	Find the value of x in the diagram below (2 marks) 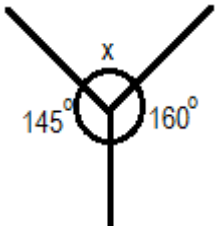
7	Calculate the area of a triangle whose height is 10cm and base is 6cm. (2 marks)	8	Divide 0.8 ÷ 0.05 (2 marks)

9	Find the simple interest on 240 000frw for 8 months at 5% interest rate per year. (2 marks)	10	Calculate the circumference of a circle whose radius is 5cm. $(\pi = 3.14)$ (2 marks)
11	In the figure below, line AB is parallel to line CD. Find the values of m and n. (2 marks) 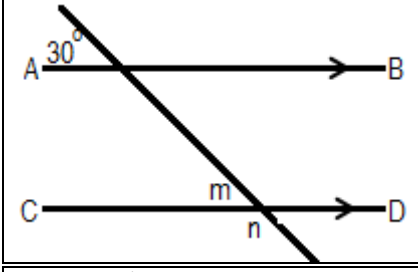	12	The volume of a metal is 12cm³ and it's weight is 96g. Find the density of the metal. (2 marks)
13	Calculate: $\frac{1}{9}\ of\ 162 + 0.2\ of\ 80$ (2 mks)	14	The total surface area of a cube is 24cm². Calculate the volume of the cube. (2 marks)
15	A person walks 6km in 50 minutes. Find the speed and express the answer in metres per second. (2 marks)	16	John's salary is increased by 3%. Calculate his new salary if the salary increase is 9000frw. (2 marks)
17	Write the next two numbers in the sequence: 2, 5, 10, 17, 28, _____, _____ (2 marks)	18	A trader pays 60 000frw for a bicycle and then sells it at 75 000frw. Find the percentage profit. (2 marks)
19	Calculate the perimeter of a rhombus whose side is 5cm. (2 marks)	20	The average of 3, 5, 7, 8 and x is 5. Find the value of x (2 marks)
21	A tray of 30 eggs costs 1500frw. Calculate the cost of a dozen eggs. (2 marks)	22	Complete the table below. (2 marks) 2 | 4 | 5 | _____ | 10 5 | 9 | _____ | 19 | 21

23	4 boys eat some food for 9 days. How long does it take 6 boys to finish the same food? (Assume all boys eat equal shares) (2 marks)	24	If m = 2, p = 3 and n = ⁻4, find the value of: $m^2p - 2np$
25	The square of a number added to the square of another number the result is 181. Find the two numbers. (2 marks)	26	Arrange the following in descending order: $\frac{3}{5}, \frac{60}{125}, \frac{39}{75}, 0.56$ (3 marks)
27	Three bells ring at intervals of 4, 6 and 10 minutes respectively. If they are started to ring together, how soon after will they next ring together again? (3 marks)	28	40 kg of beans are mixed with maize. The cost of 1 kg of beans is 200frw, 1kg of maize is 120frw and 1kg of the mixture is 160frw. Find the number of kilogram of the maize. (3 marks)
29	The pie chart below represents the number of boys, girls and teachers in a school. 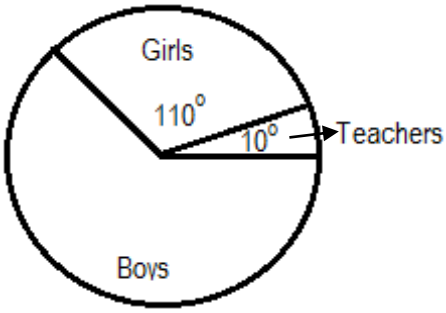 Given that the number of girls in the school is 220, find the number of: (2 mks) (a). Teachers (b). Boys	30	Below is an isosceles triangle. Find the sizes of angles a, b and c. (3 marks) 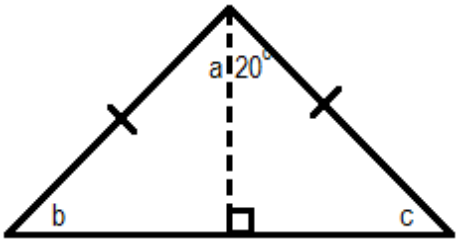

31 The marks of 25 pupils in a test marked out of ten are:

5, 5, 4, 1, 5, 1, 5, 1, 3, 7, 5, 4, 6, 4, 2, 0, 3, 7, 5, 4, 4, 0, 5, 0, 3.

(a). Draw a frequency table using this information. (4 marks)

(b). Calculate the average mark. (3 marks)

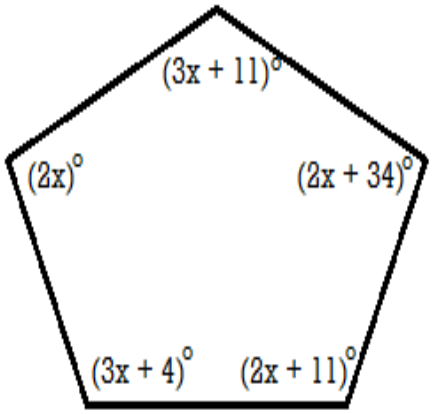

32 The figure below is of an irregular polygon. Find the size of each angle (7 marks)

33 A trader banks 250 000frw at 9% per year compound interest rate. The interest is calculated every 4 months. Find the amount of money in the bank at the start of the year. (7 marks)

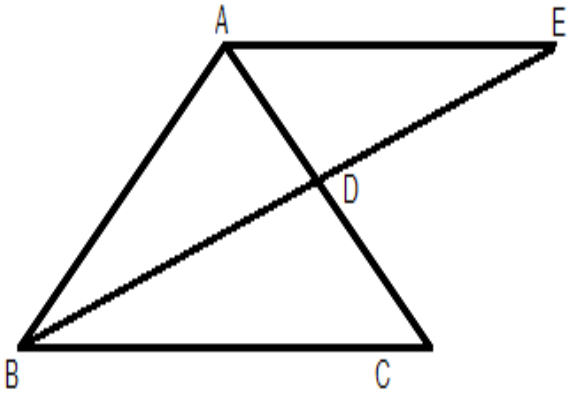

34 In the figure below, triangle ABC is an equilateral triangle, BE bisects angle ABC, AB = 10cm and AD = DE.

(a). Find the size of angles:

(i). ABD =

(ii). ADB =

(iii). DAE =

(b). How long is line AD?

(c). Calculate the area of triangle BCD if BD = 8.7cm.

(d). Find the size of angle BAE.

35	A cyclist leaves town A for town B at 8 : 00am and travels at a speed of 15km/hr. 2 hours later, a motorist leaves town A for town B travelling at an average speed of 45km/hr. The motorist follows the same road as the cyclist. (a). How far from town A does the motorist overtake the cyclist? (5 marks) (b). At what time does the motorist overtake the cyclist? (2 marks)
36	The figure below is of a model of a cuboid made out of a paper. (a). Sketch it's net (2 marks) 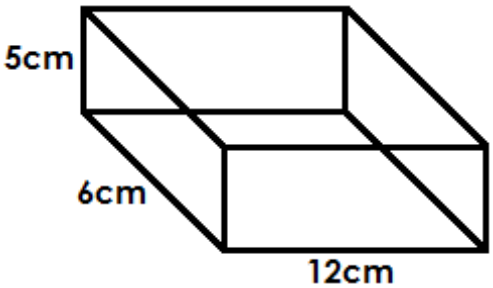 Calculate the; (b) total surface area of the cuboid (3 marks) (c). volume of the cuboid (2 marks)

37 The table below shows the time taken and distance covered for a person travelling at a constant speed.

Time(hours)	1	3	5	6
Distance(km)	5	15	25	30

(a)

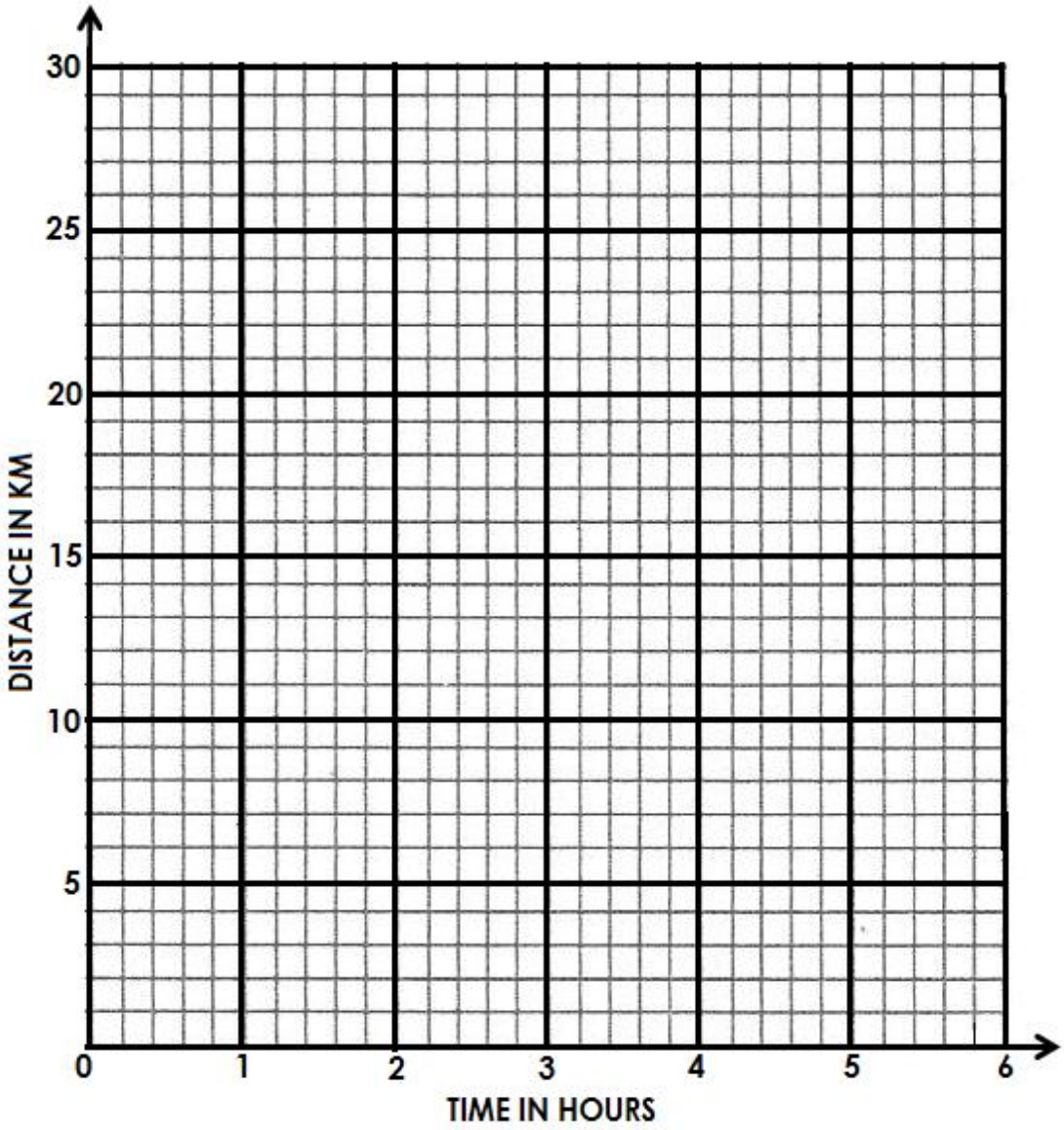

. Use the table and draw the graph of this movement. Use the graph paper below.
(5 marks)

(b). Find the time taken to cover 23km from the graph. (1 mark)

(c). Find the distance covered in 1 hour 24 minutes.(1 mark)

WORKING & ANSWERS FOR PLE 2021

1 Twenty nine millions, eight hundred two thousand, six hundred four

2 Ten thousand

3 87000

4 a) -32 , b) +4

5

2	6	12	18
2	3	6	9
3	3	3	3
3	1	1	3
	1	1	1

LCM= 2X2X3X3
= 36

6 =3

7
$$(3 * x * x * y) - (x * y)$$
$$(3 * -2 * -2 * -1) - (-2 * 4)$$
$$-12 + 8$$
$$-4$$

8
$$6kg = 2760\ frw$$
$$1\ kg = \frac{2760\ frw}{6}$$
$$12kg = \frac{2760\ frw}{6}\ x\ 12$$
$$= 5520\ frw$$

9
$$100\% - 14\%$$
$$= 86\%$$
$$\frac{86}{\cancel{100}}\ x\ \cancel{8000}$$
$$= 6880$$

10
$$(9x5) + 2 = 47$$
$$\frac{47}{5} = 9.4$$

11

	kg	hg	dag	g	dg	cg	mg
	2	3					
5	0						
5	2	3	0	0			
5	2	3	0	0	0	0	0

= 52300g = 52300000mg

12 = $3a^2b^2$

13
$$\frac{1}{2}x\frac{1}{2} = \frac{1}{4}, \frac{1}{4}x\frac{1}{2} = \frac{1}{8}$$
$$\frac{1}{8}\ x\frac{1}{2} = \frac{1}{16}, \frac{1}{16}x\frac{1}{2} = \frac{1}{32},$$
$$\frac{1}{32}\ x\frac{1}{2} = \frac{1}{64}$$
$$so\ the\ answers\ are\ \frac{1}{32}, \frac{1}{64}$$

14
$$(84x100): 4$$
$$\frac{8400}{4}$$
= 2100

15

2	72
2	36
2	16
3	9
3	3
	1

= 2 x 2 x 2 x 3 x 3

16
$$\frac{13}{4} - \frac{19}{8} = \frac{26 - 19}{8} = \frac{7}{8}$$

17
$$120\ shelves\ x\ 98\ books\ on\ each$$
$$= 11760\ books$$

18
$$2000x\ 5 = 10000\ frw$$
$$5000\ x2 = 10000\ frw$$
$$500\ x\ 20 = 10000 frw$$
$$Total = 30000\ frw$$

19
$$C = \pi D$$
$$C = 3.14\ x\ 48$$
$$= 150.72\ cm$$

20
$$sqaure\ of\ 16$$
$$16\ x\ 16 = 256$$

21 90^0-60^0 = 30^0

22
$$= (5x5) + (4x4x4x4)$$
$$= 25 + 256$$
$$= 281$$

23
$$18000\ secs : 60 = 300\ mins$$
$$300mins : 60 = 5\ hours$$
$$= 5\ hours\ 00\ minutes$$

24
$$= \frac{20 + 25}{10}$$
$$= \frac{45}{10} = 4.5$$

25
$$2x - 1 = 5x - 10$$
$$-1 + 10 = 5x - 2x$$
$$\frac{\cancel{9}^{3}}{\cancel{3}_{1}} = \frac{\cancel{3}^{1}x}{\cancel{3}_{1}},\ therefore\ x = 3$$

26

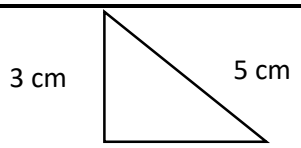

$a^2 + b^2 = c^2$
$3^2 + b^2 = 5^2,\ \ b^2 = 25 - 9 = 16$
$b^2 = \sqrt{16}, b = 4\ cm$

27
$$let\ the\ number\ be\ x$$
$$20\%\ of\ x = 60$$
$$x = \frac{60x\ 100}{20}$$
$$x = 300$$
$$therefore\ the\ number\ is\ 300.$$

28

a) $2 + 3 = 5$

$Boys = \frac{2}{5}\ x\ 60 = 24\ boys$

b) Girls = $\frac{3}{5}\ x\ 60 = 36\ girls$

29

$let\ her\ salary\ be\ x$

$\frac{5}{100}\ x = 125\ 000\ rwf$

$x = \frac{125\ 000\ x\ 100}{5} = 2\ 500\ 000\ Rwf$

Therefore her salary is 2 500 000 rwf

30

$D = S\ x\ T$

$D = \frac{90km}{hr}\ x\ 6\ hr$

$D = 540\ Km$

31

a) $int\ angle = \frac{360^0}{5} = 72^0$

b) $six\ sides$

c) $int\ angle = \frac{360^0}{6} = 60^0$

32

a) $SI = PRT,$ $\quad 144\ 000 = Px\ \frac{6}{100}x\ 9$

$P = \frac{144\ 000\ x\ 100}{54}$, $Principal = 266\ 666.667\ rwf$

b) $\frac{809}{100}$

33

a) $i)\ L = CP - SP,$

$L = 6000RW - 5000\ RWF$

$= 1000\ RWF$

$ii)\ \%\ Loss = \frac{L}{CP}\ x\ 100$

$= \frac{1000\ x\ 100}{6000}$

$= 16.67\%$

b) $SI = PRT,$

$SI = 48\ 000\ 000\ x\ \frac{6}{100} x\ \frac{3}{12}$

$SI = 720\ 000\ RFW$

34

Question interpretation

Type	***Kg***	***Price***	***Product***
1st	***4***	***900 rwf***	***3 600 rwf***
2nd	***x***	***700 rwf***	***700x rwf***
Mixture	***(x+4) kg***	***800 rwf***	***800 (x+4) rwf***

$3600 + 700x = 800\ (x + 4)$

$3600 + 700\ x = 800x + 3200$

$3600 - 3200 = 800x - 700x$

$\frac{400}{100} = \frac{100x}{100}$

$therefore\ x = 4\ kg, so\ is\ the\ second\ type.$

35

a)

Marks	No of pupils
10	1
12	2
22	1
23	3
29	1
43	3
50	1
54	2
56	2
64	1
66	1
74	1
76	2
88	1
89	1
90	1

b) 24 pupils

c) 2 pupils

d) 1o pupils

e) 90 marks

WORKING & ANSWERS FOR PLE 2019

1	98,754,321	**2**	-8;-4;-1;+1;+2;+7	**3**	1- Ten millions
4	Two hundred seventy seven million eight hundred eighteen thousands five hundred ninety nine.	**5**	48 - (15 + 4)= 48 - 18 = 29	**6**	$^{5}/_{100} \times 45{,}000$ = 2,250
7	2 (x- 1) = x - 3 2x - 2 = x -3 2x - x = -3 +2 x = -1	**8**	76,949 = 77,000	**9**	$2\ ^{5}/_{6} = {}^{17}/_{6}$ = 2.83
10	$4^3 - \sqrt{100}$ 4 × 4 × 4 - 10 64 - 10 = 54	**11**	$\frac{4.28}{100} + \frac{63.12}{100} \div \frac{0.02}{100}$ $= \frac{428 + 6312}{100} = \frac{6740}{100}$ $\frac{6740}{100} \div \frac{2}{100} = \frac{6740}{100} \times \frac{100}{2}$ = 3370	**12**	2, 5, 11, 24, 47, 95 +3 +6 +12 +24 +48 ×2 ×2 ×2 ×2
13	13) $(^{1}/_{5} + 3\ ^{2}/_{6}) \div {}^{8}/_{6}$ Bodmas $^{1}/_{5} + {}^{20}/_{6} = \frac{6 + 100}{30} = \frac{106}{30} = \frac{53}{15}$ $\frac{53}{15} \div \frac{8}{6} = \frac{53}{15} \times \frac{6}{8} = 2\ ^{13}/_{20}$	**14**	10,500 ÷ 50 $= \frac{10{,}500}{50}$ = 210 books	**15**	9 × -6 = -54
16	Twenty one million eight hundred ninety two thousand forty five.	**17**	$6^6 - 4^6$ 6 × 6 × 6×6 ×6×6- 4 × 4 × 4 ×4 = 46656 - 256 = 46400	**18**	GCF 120 and 96

2	120	96
2	60	48
2	30	24
2	15	12
2	15	6
3	15	3
5	5	1
	1	1

GCF = 2 × 2 × 2 × 3 = 24

19	19) ext + inter = 180° Ext + 80° = 180° Ext = 180° - 80° Ext = 100°	**20**	P = S + S + S + S + S + S P = 8 + 5 + 6 + 4 + 9 + 2 P = 34 cm	**21**	12 × 5000 = 60,000 20 × 1000 = 20, 000 40 × 500 = 20, 000 = 100,000
22	24 hrs = 1 day 60 mins = 1 hr 24 × 60 = 1,440 mins	**23**	$3\,^{2}/_{5} + {}^{3}/_{4} = {}^{17}/_{5} + {}^{3}/_{4}$ $= \frac{68 + 15}{20} = \frac{83}{20} = 4\,^{3}/_{20}$	**24**	C = π D D = r × 2 D = 36 × 2 = 72 cm C = 3.14 × 72 = 226.08cm
25	$^{1}/_{2}$ = 0.5 $^{2}/_{5}$ = 0.4 0.05, 0.12, 0.5, 0.55, 0.4 = 0.55, $^{1}/_{2}$, $^{2}/_{5}$, 0.12, 0.05	**26**	12^2 = 12 × 12 = 144	**27**	a) $Y^2 = h^2 + b^2$ $Y2 = 24^2 + 7^2$ Y2 = 576 + 49 Y2 = $\sqrt{625}$ Y = 25cm b) $A = \frac{B \times H}{2}$ $A = \frac{7 \times 24}{2}$ À = 84 cm^2
28	starting time = 8 :30 am Duration = 3 $^{1}/_{2}$ hrs D= $^{7}/_{2}$ × 60 = 210 mins 210 ÷ 60 = 3hrs 30 mins 8 : 30 +3 : 30 11: 60 - 60 = 12:00 pm	**29**	let the salary be x 10% of x = 160,000 $\frac{\cancel{100} \times 10x}{\cancel{100}} = \frac{160{,}000 \times 100}{\cancel{100}}$ $\frac{\cancel{10}x}{\cancel{10}} = \frac{1600000\cancel{0}}{1\cancel{0}}$ x = 1,600,000	**30**	V = πr2h V = 3.14 × 4.4 × 4.4 × 8 V = 3.14 × 19.36 × 8 V = 3.14 × 154.88 V = 486.32m^3
31	i) P = 240,000 T= 6 months , T= 20% $SI = \frac{PRT}{100}$ $SI = \frac{240{,}0\cancel{00} \times 20 \times 6}{1\cancel{00} \times 12}$ SI = 24,000frw ii) Amount = P + SI À = 240,000 + 24,000 A = 264, 000frw b) i) Loss = SP - CP	**32**			

Item	Unit price	Quantity	Total amount
1.rice	1000	10	1000 × 10 = 10,000
2. Meat	3,000	20	3,000 × 20 = 60,000
3. Oil	1,500	5	1,500 × 5 = 7,500
4. Irish	300	15	300 × 15 = 4,500
			Total = 82,000frw

L = 32,000 - 45, 000

L = 13,000frw

ii) %Loss = $\frac{\text{Loss}}{\text{CP}} \times 100$

%Loss = $\frac{13,000}{45,000} \times 100$

%loss = 28.8%

ii) bal = income - expenditure

Bal = 92,000 - 82, 000

Bal =10,000frw

Range = 50

33

33) i) Time = $\frac{\text{Distance}}{\text{speed 1 + speed 2}}$

T = $\frac{480}{30 + 15}$

T = $\frac{480}{45}$

T= $1\ ^{2}/_{3}$hrs or 100 mins

= 1 hr 40 mins

10 : 00 + 1: 40 = 11: 40 am

ii) Alan

D = S × T

D = 30 × $^{5}/_{3}$ = 50 km

ii) Norah

D = S × T

D = 15 × $^{5}/_{3}$ = 25Km

34

a) starting time = 8 : 30 am

End time = 11: 00 am

Time taken/duration = End time - start

Duration = 11 : 00 - 8 : 30

Duration = 2hrs 30 mins

b) TSA = $6S^2$

TSA = 6×3^2

TSA = 6 × 3 × 3

TSA = 54 cm^3

c) TSA = $6S^2$

$96cm^2 = 6S2$

6 6

$\sqrt{16} = S^2$

S = 4cm

35

a)

Marks (x)	Frequency(f)
20	4
30	7
45	6
50	2
65	9
70	5
Σx=280	Σf = 33

b) i) 33 pupils

ii) mode = 65

iii) modal frequency = 9

iv) Range = Highest - lowest

Range = 70 – 20 =50

v) mean = $\frac{\sum x}{\sum f}$

Mean = 280 ÷ 33

Mean = 8.48

WORKING & ANSWERS FOR PLE 2018

1	867523 − 374238 $\boxed{493285}$	2	2 + 8 + 9 = 19 19 is <u>not a multiple</u> of 9 (not divisible by 9). Therefore 289 is not divisible by 9	3	a + b = 20 a + 8 = 20 a + ~~8~~ − ~~8~~ = 20 − 8 a = 12
4	445,000,000 584,000 + 409 $\boxed{445,584,409}$	5	41292 8 . 9 2 + 1 $\boxed{41292 9 . 0 0}$ = 412929	6	<table><tr><td>Tm</td><td>M</td><td>Hth</td><td>Tth</td><td>Th</td><td>H</td><td>T</td><td>O</td></tr><tr><td>7</td><td>5</td><td>3</td><td>2</td><td>5</td><td>9</td><td>6</td><td>1</td></tr></table> The place value of 7 is (Tm) <u>Ten millions</u>
7	**Hint: Follow BODMAS order** = 3 × (15 + 5) − 7 = 3 × 20 − 7 = 60 − 7 = 53	8	**Hint: Change 5 litres to millilitres** 1 litre = 1000ml 5 litres = (1000 × 5)ml = 5,000ml	9	= ⁻3a − 4b = ⁻3 × a − 4 × b = ⁻3 × 2 − 4 × ⁻3 = ⁻6 + 12 = 12 − 6 = 6
10	**LCM = 60, 0.75 = $\frac{75}{100} = \frac{3}{4}$** = $\frac{3}{10}$ x 60 = 18 .....(2nd) = $\frac{5}{12}$ x 60 = 25 ....(3rd) = $\frac{3}{4}$ x 60 = 45 ....(4th) = $\frac{2}{15}$ x 60 = 8 .....(1st) Asc. odr = $\frac{2}{15}, \frac{3}{10}, \frac{5}{12}, 0.75$	11	$x - 7 = 2x - 1$ $x + 2x = 1 + 7$ $3x = 6$ $3x = 7 - 1$ $\frac{3x}{3} = \frac{6}{3}$ $x = 2$	12	= $\frac{72}{100} \times \frac{24}{100} \div \frac{48}{100}$ = $\frac{72}{100} \times \frac{24}{100} \times \frac{100}{48}$ = $\frac{36}{100}$ = 0.36
13	= 2(a − 3) + 4b −2(a − b − 3) + 5 = 2a − 6 + 4b − 2a + 2b + 6 + 5 = ~~2a~~ − ~~2a~~ + 4b + 2b − 6 + 6 + 5 = 6b + ~~6~~ − ~~6~~ + 5 = 6b + 5	14	Int. + Ext. = 180° Ext. = 180° − Int. = 180° − 145° = 35°	15	A = $\frac{Apothem \times Perimeter}{2}$ = $\frac{2cm \times (4cm \times 5)}{2}$ = $20cm^2$

16	**Hint: Add whole numbers first** $= 3 + 2 + \left(\frac{5}{7} + \frac{2}{3}\right)$ $= 5 + \left(\frac{15 + 14}{21}\right)$ $= 5 + \frac{29}{21}$ $= 5 + 1 + \frac{8}{21} \quad = 6\frac{8}{21}$	17	$\pi D = 314cm$ $D = 314cm \div \pi$ $= 314 \div \frac{314}{100}$ $= 314 \times \frac{100}{314}$ $= 100cm$	18	$1st = \frac{Diff.}{Q-1} = \frac{381}{4-1} = \frac{381}{3}$ $= 127$ $2nd = (1st \times Q)$ $= 127 \times 4$ $= 508$
19	$= \frac{Dist.}{Each\ step} = \frac{40dm}{80cm}$ $= \frac{(40 \times 10)cm}{80cm}$ $= \frac{400cm}{80cm} = 5$ steps	20	$\begin{array}{r} 18 \\ 9\overline{)170} \\ -9\downarrow \\ 80 \\ -72 \\ 08 \end{array}$ $= 18\frac{8}{9}$ (each child got 18 books and 8 books remained)	21	$15km = 1\ hr$ $1\ km = \frac{1}{15}\ hr$ $45km = \frac{1 \times 45}{15} hr$ $= 3$ hours
22	$r = D \div 2$ $= 28m \div 2 = 14cm$ $A = \pi r^2$ $= \frac{22}{7} \times 14m \times 14m$ $= 616\ m^2$	23	**Hint: Sum and difference are given** $Boys = \frac{32+10}{2} = \frac{42}{2} = 21$ $Girls = \frac{32-10}{2} = \frac{22}{2} = 11$	24	$= \frac{12}{100} \times 280{,}000$ $= 33{,}600$
25	$= \frac{3}{5} \times 10{,}000$ $= 6{,}000Frw$	26	$= \frac{3}{2} \times 70{,}000$ $= 105{,}000Frw$	27	**Hint: Sum and difference are given** $Bag = \frac{75000-15000}{2}$ $= \frac{60000}{2} = 30{,}000Frw$ $Sci.bk = \frac{75000+15000}{2}$ $= \frac{90000}{2} = 45{,}000Frw$
28	$I = \frac{PTR}{100} = \frac{600000 \times 2 \times 4}{100}$ $= 48{,}000Frw$ $A = P + I$ $= 600{,}000F + 48{,}000F$ $= 648{,}000F$	29	(a). Duo decagon (b). Ext $= \frac{360^o}{n} = \frac{360^o}{8}$ $= 45°$ Int $= 180° - Ext$ $= 180° - 45°$ $= 135°$	30	$W = \frac{A}{L} = \frac{15dm^2}{50cm}$ $= \frac{(15 \times 100)cm^2}{50cm}$ $= \frac{1500cm^2}{50cm}$ $= 30$ cm

31

3 parts = 40,000Frw

1 part $= \frac{40,000Frw}{3}$

1 part = 13,333.33

1 part ≈ 13,333Frw

4 parts = 13,333 × 4

=53,332 Frw

(b). = 13,333 × 5

= 66,665Frw

(c). = 13,333 × 12

= 159,996Frw

32

(a). $= \frac{2}{6} + \frac{1}{5} + \frac{1}{3}$

$= \frac{10+6+10}{30} = \frac{26}{30} = \frac{13}{15}$

(b). $= \frac{15}{15} - \frac{13}{15} = \frac{2}{15}$

(c). $= \frac{13}{15}$ x 9000

= 7,800 people

(d). M $= \frac{1}{5}$ x 9000

= 1,800 men

(e) $= \frac{2}{6}$ x 9000

= 3,000 women

(f) $= \frac{1}{3}$ x 9000

= 3,000 children

33

(a). V $= \pi r^2 h$

= 3.14 x 1 x 1 x 4

= 12.56cm^3

(b). $= \frac{10}{10} - \left(\frac{4}{10} + \frac{3}{10}\right)$

$= \frac{3}{10}$

(c). $= \frac{60000 \times 10}{3}$

= 200,000Frw

34

x	f
30	5
40	8
42	10
50	2
70	4
80	6
312	35

(b). 35 pupils

(c). 80

(d). 42

(e). 5 pupils

35

(a). D = S x T

= 20 x 3

= 60km

(b). T.D = 60 x 2 = 120km

(c). T.T = 3 + 1 = 4 hours

(d). A.S $= \frac{T.D}{T.T}$

$= \frac{120 \times 1000}{4 \times 3600}$

$= 8\frac{1}{3}$ m/s

WORKING & ANSWERS FOR PLE 2017

1	146391 + 43609 190000	2	1cm rep. 15km 10cm rep. (15 × 10)km 10cm rep. 150km	3	(a).even (b). frequency
4	V = L x W x H V = 6m x 5m x 4m V = $120m^3$ V = (120 x 1000) litres	5	T = (12:00 – 8:00) + 2hr T = 4hr + 2hr T = 6hrs The Journey took 6 hours	6	Hint: Comp. angles add up to 90° t^o = 90° – 43° = 47°
7	= (246 × 100) – 246 = 24,600 – 246 = 24,354	8	Av $= \frac{sum\ of\ items}{number\ of\ items}$ $= \frac{61 + 52 + 48 + 21 + 58}{5}$ $= \frac{240}{5}$ = 48	9	7,000,000 700,000 + 7 7,700,007
10	= 8 × 1,000 + 5 × 100,000 = 8,000 + 500,000 = 508,000	11	¯23 + 6 = ¯17 ¯17 + 6 = ¯11 ¯11 + 6 = ¯5 ¯5 + 6 = 1 ¯23 ; ¯17 ; ¯11 ; ¯5 ;	12	$= 850 + \left(850 \times \frac{20}{100}\right)$ $= 850 + 170$ $= 1,020$
13	Hint: Follow BODMAS = (250 + 180) – 15 ÷ 3 = 430 – 5 = 425	14	Hint: Neg. removes the brkts 3x – 5x + 2 = 0 ¯2x + 2 – 2 = 0 – 2 $\frac{^-2x}{^-2} = \frac{^-2}{^-2}$	15	Hint: Prime numbers are numbers with only two factors i.e one and itself. = 2 , 3 , 5 , 7
16	1 ha = 100a 0.25ha = $\frac{25}{100} \times 100$ = 25ares	17	1 1two + 1 1two 1 1 0two	18	$n = \frac{360^o}{ext.angle}$ $= \frac{360^o}{20^o}$ = 18 sides
19	3720 ÷ 60 = 62 min 00sec 62 ÷ 60 = 1hr 2min Therefore: 3720sec = 1hour 2mins	20	(a). A∩B = {3 , 11 , 27} (b). Set B is a subset of set A	21	(100 – 16)% → 4,200F 84% → 4,200F 1% → $\frac{4,200}{84}$ 100% → $\frac{4,200 \times 100}{84}$ → 5,000Frw

22

Seventy five and twenty seven hundredths

Or: Seventy five point two seven

23

2	624	208
2	312	104
2	156	52
2	78	26
3	39	13
13	13	13
	1	1

= 16 x 3 x 13

= 624

24

4S = 164m

S = (164 ÷ 4)m

S = 41m

A = S x S

A = 41m x 41m

A = 1,681m²

25

$$\begin{array}{r} 6.000 \\ -\ 2.174 \\ \hline \boxed{3.826} \end{array}$$

26

Hint: First reduce all fractions to the lowest terms then use BODMAS

$= \frac{3}{4} \times \frac{2}{3} + \frac{1}{2}$

$= \frac{1}{2} + \frac{1}{2} = \frac{1+1}{2} = \frac{2}{2} = 1$

27

Side b = (15m + 6m) = 21m

A $= \frac{h(a+b)}{2}$

$= \frac{8(15+21)}{2} m^2$

= (4 x 36) m^2

= $144m^2$

28

8 guests = 1 table

1 guest = $\frac{1}{8}$ table

235 guests = $\frac{1 \times 235}{8}$ tables

= 29 tables and 3 guest rem.

= 29 + 1 = 30 tables

29

(a). Ni = $\frac{D}{Li} = \frac{5540m}{20m} = 277$

(b). Np = Ni + 1

= 277 + 1

30

Each = (4500 ÷ 15) = 300F

Rest = (300 + 75) = 375F

Paid = (4500 ÷ 375) = 12 chrn

Unable to pay = 15 – 12

= <u>3 children</u>

31

TSA = $\pi r(r+l)$

= 3.14 x 6 (6 + 10)

= 18.84 × 16

= 301.44cm²

Note: first find the height

h = $\sqrt{H^2 - b^2}$

= $\sqrt{10^2 - 6^2}$

= $\sqrt{100 - 36}$

= $\sqrt{64\ cm^2}$

= $8cm$

Vol = $\frac{1}{3}\pi r^2 h$

= $\frac{3.14 \times 6 \times 6 \times 8}{3}$

= 301.44 cm³

32

T = $\frac{Product\ of\ Time}{Difference\ of\ Time}$

= $\frac{4 \times 3}{4 - 3}\ hrs$

= $\frac{12}{1}\ hrs$

= 12 hours

33

	1st	2nd	mix
Qty	(9-4)	4	9
Px/kg	n	300	500

(5 x n) + (4 x 300) = (9 x 500)

5 n + 1200 = 4500

5 n = 4500 – 1200

$\frac{5n}{5} = \frac{3300}{5}$

n = 660Frw

Therefore the cost of the second type is 660F/kg.

34

(a). D = S x T

= 60km/hr x 3hr

= 180km

The distance from town A to town B is 180km.

(b). A.S = $\frac{Total\ Distance}{Total\ Time\ Taken}$

= $\frac{180km + 180km}{3hr + 2hr}$

= $\frac{360km}{5hr}$

= 72km/hr

35

(a). First year

I = $\frac{PTR}{100} = \frac{180000 \times 1 \times 10}{100}$ = 18,000Frw

A = P + I = 180,000 + 18,000 = 198,000Frw

Second year

I = $\frac{PTR}{100} = \frac{198000 \times 1 \times 10}{100}$ = 19,800Frw

<u>Compound Interest</u> = 18, 000F + 19,800F = 37,800Frw

(b). <u>Amount</u> = Principal + Compound Interest

= 180,000F + 37,800F

= 217,800Frw

WORKING & ANSWERS FOR PLE 2016

1	594740 1 595000	2	**Five hundred forty thousand, thirty two**	3	5 ÷ 11 = 0.45 < 0.677 Therefore; $\frac{5}{11}$ < 0.677
4	$\frac{\cancel{39} \times (82+x)}{\cancel{39}} = \frac{\cancel{39} \times 100}{\cancel{39}}$ $x = 100 - 82$ $x = 18$	5	2.4263 + 3.0200 5.4463	6	2 x 2 = 4 4 x 4 = 16 16 x 16 = 256 256 x 256 = 65,536 2 ; 4 ; 16 ; <u>256</u> ; <u>65536</u>
7	$\frac{5}{100} \div \frac{5}{5} = \frac{1}{20}$	8	$= \frac{a \times a \div b}{c - d} = \frac{3 \times 3 \div {}^{-}3}{2-5}$ $= \frac{9 \div {}^{-}3}{{}^{-}3} = \frac{{}^{-}3}{{}^{-}3} = 1$	9	(a) $= \frac{43{,}000}{1000} = 43kg$ (b). $= \frac{55}{10} \times 1000$ $= 5500kg$
10	$C = \pi D$ $C = 3.14 \times (5 \; x \; 2)$ $C = 3.14 \times 10cm$ $C = 31.4cm$	11	$= 1 + \frac{1}{5}$ $= 100\% + \left(\frac{1}{5} \times 100\%\right)$ $= 100\% + 20\%$ $= 120\%$	12	$= \left(\frac{84 \times 100}{2}\right) - 84$ $= 4200 - 84$ $= 4116$
13	$k = 180^o - 70^o$ $= 110^o$	14	$3x + 6 = 21$ $3x = 21 - 6$ $\frac{\cancel{3}x}{\cancel{3}} = \frac{\cancel{15}}{\cancel{3}}$ $x = 5$	15	8 3 5 8 7 9 8 + 5 + 7 = 3 + 8 + 9 20 = 20 The sum of numbers in even places should be equal to the sum of numbers in odd places
16	2 | 112 | 168 2 | 56 | 84 2 | 28 | 42 7 | 14 | 21 | 2 | 3 **= 2 x 2 x 2 x 7** **= 56**	17	$= \frac{4+6+8+10}{4}$ $= \frac{28}{4}$ $= 7$	18	P = SP - CP P = 7200 - 6000 P = 1200Frw $P = \frac{P \times 100}{cp} = \frac{1200 \times 100}{6000}$ $= 20\%$
19	(a). Hundreds (b). Hundredths	20	$5 \; bottles = 4000F$ $1 \; bottle = \frac{4000}{5}F$ $3 \; bottles = \frac{4000 \times 3}{5}$ $= 2{,}400F$	21	LCD = 24 $\frac{3}{8} \times 24 = 9 \ldots . 2^{nd}$ $\frac{1}{4} \times 24 = 6 \ldots . 3^{rd}$ $\frac{5}{12} \times 24 = 10 \ldots 1^{st}$ $Order = \frac{5}{12} ; \frac{3}{8} ; \frac{1}{4}$

22

V = 3m x 2m x 3m

V = 18m^3

Change to dst = 18 x 10

= 180dst

23

7 hr	25 min
+ 1 hr	45 min
8 hr	70 min
+ 1	- 60
9 hr	10 min

24

Teacher's guidance

25

$$= \frac{10 + 5 - 4}{20}$$

$$= \frac{15-4}{20}$$

$$= \frac{11}{20}$$

26

2	48	64
2	24	32
2	12	16
2	6	8
2	3	4
2	3	2
3	3	1
	1	

= 2x2x2x2x2x2x3

= **192**

27

25 ÷ 3 = 8 rem 1

8 ÷ 3 = 2 rem 2

2 ÷ 3 = 0 rem 2

$25_{ten} = 221_{three}$

28

$$\frac{2}{10}x = 40$$

$$\frac{1}{5}x = 40$$

$$x = 40 \times 2$$

$$x = 200$$

The number is 200.

29

$$Vol = \frac{\pi r^2 h}{3}$$

$$= \frac{3.14 \times 6cm \times 6cm \times 10cm}{3}$$

$$= 376.8cm^3$$

30

$$= 180^o(n-2)$$

$$= 180^o(6-2)$$

$$= 180^o \times 4$$

$$= 720^o$$

31

(a). TSA

= (2lw) + (2lh) + (2wh)

= 2(5x4 + 5x3 + 4x3) cm^2

= 2 (20 + 15 + 12) cm^2

= 2 x 47cm^2

= 94 cm^2

(b) Vol

= L x W x H

= 5cm x 4cm x 3cm

= 60 cm^3

32

Marks x	Frequency f	fx
70	3	210
60	8	480
40	1	40
35	4	140
15	4	60
10	5	50
Total	$Total\ f$ = 25	$Total\ fx$ = 980

(b) 25 pupils

(c). Av = $\frac{Tfx}{Tf}$

$$= \frac{980}{25}$$

$$= 39.2$$

33

(a)

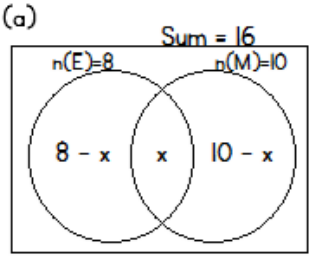

(b).

$$x - x - x + 8 + 10 = 16$$

$$^-x + 18 = 16$$

$$^-x = 16 - 18$$

$$^-x = {}^-2$$

$$\frac{^-1x}{^-1} = \frac{^-2}{^-1}$$

$$x = 2$$

Therefore, pupils who like both subjects are 2.

34

Food = $\frac{1}{3}$ Rem = $\frac{3}{3} - \frac{1}{3} = \frac{2}{3}$

Com = $\frac{1}{6} \times \frac{2}{3} = \frac{1}{9}$

Fr. lft = $1 - (Fr.fd + Fr.com)$

$$= 1 - \left(\frac{1}{3} + \frac{1}{9}\right)$$

$$= 1 - \left(\frac{3+1}{9}\right)$$

$$= 1 - \frac{4}{9}$$

$$= \frac{9}{9} - \frac{4}{9}$$

$$= \frac{5}{9}$$

(b) Let the money he had be x

$$\frac{5}{9}x = 15{,}000$$

$$\frac{\cancel{5}}{\cancel{5}}x = \frac{15000 \times 9}{5}$$

$$x = 27{,}000Frw$$

Therefore he had 27,000Frw at the beginning.

35

(a).

$$\mathrm{I} = \mathrm{P} \times \mathrm{T} \times \frac{R}{100}$$

$$\mathrm{I} = 600{,}000 \times \frac{5}{12} \times \frac{6}{100}$$

$$\mathrm{I} = 15{,}000\mathrm{Frw}$$

(b).

$$\mathrm{A} = \mathrm{P} + \mathrm{I}$$

$$\mathrm{A} = 600{,}000 + 15{,}000$$

$$\mathrm{A} = 615{,}000\mathrm{Frw}$$

WORKING & ANSWERS FOR PLE 2015

1	770,000,000 818,000 + 555 770,818,555	2	= (9 x 9 x 9) + (4 x 4 x 4 x 4 x 4) = 729 + 1024 = 1 753	3	= (a x a x a) + (3 x b x b) = (2 x 2 x 2) + (3 x ¯2 x ¯2) = 8 + 12 = 20
4	15 59 75 ~~16~~ hr ~~00~~ min ~~15~~ sec − 8 hr 25 min 55 sec 7 hr 34 min 20 sec	5	2 3 5 . 6 Tenths Ones Tens Hundreds	6	1 x 6 =6 6 x 6 = 36 36 x 6 = 216 216 x 6= 1296 Hint: Keep multiplying by
7	1st no. $= \frac{20+6}{2} = \frac{26}{2} =$ 13	8	$4k^\circ + 4k^\circ + 4k^\circ = 360^\circ$ $12k^\circ = 360^\circ$ $\frac{12k^\circ}{12} = \frac{360^\circ}{12}$ $k = 30^\circ$	9	V = L x W x H = 10m x 4m x 2m = 80m³ From m³ to dast divide by 10 = (80 ÷ 10) dast = 8dast
10	Part (a) Let Alice's age be x x + 4 = 17 x = 17 - 4 x = 13 years 3 years ago = 13 - 3 = 10 years old Part (b) 6 years from now = 13 + 6 = 19 years old	11	100 pupils = 36 days 1 pupil = (36 x 100) days 8 pupils = $\frac{36 \times 100}{8}$ days = 45 days	12	Part (a) $\frac{60}{100} \times 200 = 120$ Part (b) $= \frac{36}{100} \div \frac{4}{4} = \frac{9}{25}$
13	$r = \frac{D}{2} = \frac{100}{2} = 50cm$ $Part\ (a)$ $A = \pi r^2$ $= \frac{314}{100} \times 50cm \times 50cm$ $= 314 \times 5cm \times 5cm$ $= 7850cm^2$ $Part\ (b)$ $= (7850 \div 10000)$ $= 0.785m^2$	14	$= \frac{4}{6} \times \frac{6}{8} \times \frac{6}{2}$ $= \frac{3}{2}$ $= 1\frac{1}{2}$	15	1cm → 50,000cm 8km → $\frac{8\ km}{50{,}000\ cm}$ 8km → $\frac{800{,}000\ cm}{50{,}000\ cm}$ 8km → 16cm Therefore the distance is 16cm
16	$Each\ share = \frac{Total\ number}{Total\ shares}$ $= \frac{720}{2+7} = \frac{720}{9} = 80\ pupils$ $Boys = 80 \times 2 = 160$ $Girls = 80 \times 7 = 560$	17	Part (a) 8 ÷ 5 = 1 r 3 ↑ 1 ÷ 5 = 0 r 1 Therefore the answer is 13_{five} Part (b) 110_{two} + 11_{two} 1001_{two}	18	$Part\ (a)$ $D = S \times T$ $D = \frac{30km}{hr} \times 6hr$ $D = 180km$ $Part\ (b)$ $D = \frac{T.D}{T.T} = \frac{(180+180)km}{(6+4)hr}$ $= \frac{360km}{10hr} = 36km/hr$

19

First number

$= \frac{Sum}{Quot.+1} = \frac{18}{2+1} = \frac{18}{3} = 6$

Second number

= (1st no. x quot.)

= (6 x 2)

= 12

20

First	+	Second	=	Mix
40	+	60	=	100
300		x		180

$(40 \times 300) + (60 \times x) = (100 \times 180)$

$12,000 + 60x = 18,000$

$60x = 18,000 - 12,000$

$60x = 6,000$

$\frac{60x}{} - \frac{6,000}{}$

21

Solid X

D = $\frac{M}{V} = \frac{20g}{25\ cm^3} = 0.8g/c.c$

Solid Y

D = $\frac{M}{V} = \frac{30g}{40\ cm^3} = 0.75g/c.c$

Therefore solid X has greater Density than solid Y

22

$P = \frac{I \times 100}{T \times R}$

$= \frac{90,000 \times 100}{3 \times 10}$

$= 300,000Frw$

23

$Fr.fees = \frac{1}{2}$ $fr.rem = \frac{2}{2} - \frac{1}{2} = \frac{1}{2}$

$Fr.food = \frac{1}{3} \times \frac{1}{2} = \frac{1}{6}$

$Fr.svd = 1 - (fr.fees + fr.fd)$

$= 1 - \left(\frac{1}{2} + \frac{1}{6}\right)$

$= 1 - \left(\frac{3 + 1}{6}\right)$

$= \frac{6}{6} - \frac{4}{6}$

$= \frac{2}{6} = \frac{1}{3} equivalent\ to\ 100,000$

$= 100,000 \times 3$

$= 300,000Frw$

24

Part (a)

$DC = \sqrt{BC^2 - BD^2}$

$= \sqrt{(5 \times 5) - (4 \times 4)}$

$= \sqrt{25cm^2 - 16cm^2}$

$= \sqrt{9cm^2}$

$= 3cm$

$Note: AD = DC = 3cm$

$AC = AD + DC$

$= 3cm + 3cm$

$= 6cm$

Part (b)

$P = AB + BC + CA$

$= 5cm + 5cm + 6cm$

$= 16cm$

25

Area $= \frac{D1 \times D2}{2}$

$= \frac{16cm \times 30cm}{2}$

= 8cm x 30cm

= 240cm²

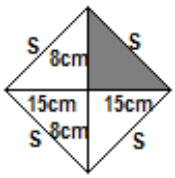

Perimeter

S =

$\sqrt{(15 \times 15) + (8 \times 8)}$

$= \sqrt{225cm^2 + 64cm^2}$

$= \sqrt{289cm^2}$

= 17cm

P = S x 4

= 17cm x 4

26

Area of wall to be painted

A = W x H

= 20m x 2.5m

= $50m^2$

Wall paint needed

$1m^2$ = 0.095 litres

$50m^2$ = (0.095 x 50)

= 4.75 litres

Total paint needed

= (wall paint) + (waste)

= 100% + 5%

= 105%

$= \frac{105}{100} \times 4.75$

= 4.9875 litres

Cost needed to buy the paint

$1\ l$ = 3000Frw

$4.9875l$ = (4.9875×3000)F

= 14962.5F

≈14963F ≈ 15,000F

27

Teacher's guidance

28

First year

$I = \frac{2,000,000 \times 1 \times 4}{100} = 80,000F$

$A = 2,000,000 + 80,000 = 2,080,000F$

Second year

$I = \frac{2,080,000 \times 1 \times 4}{100} = 83,200F$

$A = 2,080,000 + 83,200 = 2,163,200F$

Third year

$I = \frac{2,163,200 \times 1 \times 4}{100} = 86,528F$

Compound Interest

= 80,000 + 83,200 + 86, 528

= 249, 728 Frw

Part (b)

$A = P + C.I$

$= 2,000,000 + 249,728$

$= 2,249,728\ Frw$

29

Marks x	Frequency f	$f \times x$
0	4	(0 x 4) = 0
1	11	(1 x 11) = 11
2	6	(2 x 6) = 12
3	3	(3 x 3) = 9
4	2	(4 x 2) = 8
5	1	(5 x 1) = 5
6	2	(6 x 2) = 12
Total	$Total\ f$ = 29	$Total\ fx$ = 57

(b). Mean = $\frac{Tfx}{Tf}$

$= \frac{57}{29}$

= 1.97

= 2

(c). Mode = 1

30

(a).={i , 0 , 6 , 5 , t , j , 4 , a , m }

(b).={a , m , j , 4 , d , f , e , k , g }

(c).={5 , t , j , 4 }

(d).={i,0,6,a,m,j,4,5,t,1,n,d,f,3}

(e).={j,4,d,f}

(f).={j , 4 }

(g).={5 , 6 , j , 4 , a , m }

WORKING & ANSWERS FOR PLE 2014

1

$$\begin{array}{r} 563,091 \\ +\ 36,909 \\ \hline 600,000 \end{array}$$

2

(a). Thousands (b).

$$\begin{array}{r} 6,000,000 \\ 800,000 \\ +\ \ \ \ \ \ \ 26 \\ \hline 6,800,026 \end{array}$$

3

$= \sqrt{\frac{225}{100}} = \frac{15}{10} = 1.5$

4

$0.2hm^2 = \frac{2}{10} \times 10000 = 2000m^2$

$4dam^2 = 4 \times 100 = 400m^2$

$= 2000m^2 - 400m^2$

$= 1600m^2$

5

10 three = (1 x 3^1) + (0 x 3^0) = 3ten

B	N	R
2	3	1
2	1	1
	0	

= 11two

$$\begin{array}{r} 101_{two} \\ +\ \ 11_{two} \\ \hline 1000_{two} \end{array}$$

6

1 hr = 60 min

1h	90min
2h	30min
− 1h	45min
0h	45min

Minutes
60 + 30 = 90
90 − 45 = 45
Hours
2 − 1 = 1
1 − 1 = 0

7

$4x + x = 360^o - 90^o$
$5x = 270^o$
$\frac{5x}{5} = \frac{270^o}{5}$
$x = 54^o$

8

$= \frac{sum\ of\ items}{number\ of\ items}$

$= \frac{9+3+1+8+4+5}{6} = \frac{30}{6} = 5$

9

(a) Rectangle has <u>2 lines</u> of symmetry
(b) Square has <u>4 lines</u> of symmetry

10

(a) $x = b$ (Corresponding angles)

11

4S = 18 cm
S = (18 ÷ 4) cm
S = 4.5 cm
A = S x S
A = 4.5 cm x 4.5 cm
A = 20.25 cm²

12

3	105
5	35
7	7
	1

105 = 3 x 5 x 7

13

$2x - 1 = 2 - x$
$2x + x = 2 + 1$
$3x = 3$
$\frac{3x}{3} = \frac{3}{3}$
$x = 1$

14

3	9	12	15
	3	4	5

HCF =3 (Only 3 can divide all the three numbers at

15

Each part = $\frac{40}{(2+3)} = \frac{40}{5} = 8$

Girls = 3 x 8 = 24

Boys = 2 x 8 = 16

16

Less = 100% - 60% = 40%

Pupils = $\frac{40}{100} \times 1200 = 480$

Therefore, 480 pupils

17

(a). 1 bk = (2400 ÷ 6) =400F

<u>Bks 5000F can buy</u>

= (5000 ÷ 400) ≈ 12 books

(b). Bal = 5000F − (400 x 12)

= 5000 − 4800 = 200F

18

$= \frac{28}{40} \times 100$

= 70%

19

20 l → 1 min
1 l → $\frac{1}{20}$ min
6000l → $\frac{1 \times 6000}{20}$ min
→ 300 min
→ $\frac{300}{60}$ hrs = 5 hours

20

$= \frac{3}{5} \times \frac{5}{4} \times \frac{4}{9}$

$= \frac{1}{3}$

21

$= \frac{(4 \times m \times p) + (3 \times n)}{n}$

$= \frac{(4 \times {}^-3 \times {}^-2) + (3 \times 6)}{6}$

$= \frac{24 + 18}{6} = \frac{42}{6} = 7$

22

Set A = {2, 3, 5, 7, 11, 13}

Set B = {1, 3, 5, 7, 9, 11, 13}

(a). A∩B = {3, 5, 7, 11, 13}

(b)

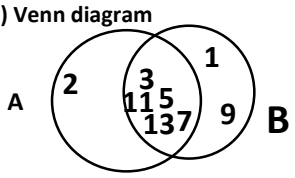

Venn diagram

23

24

Teacher's guidance

P = SP − CP
= 66,000 − 55,000
= 11,000F

%P = $\frac{P}{CP} \times 100$
= $\frac{11,000}{55,000} \times 100$
= 20%

25

$TSA = 4\pi r^2$
$5544cm^2 = \frac{4 \times 22r^2}{7}$
$5544cm^2 \times 7 = 88r^2$
$\frac{5544cm^2 \times 7}{88} = \frac{88r^2}{88}$
$r^2 = 63cm^2 \times 7$
$\sqrt{r^2} = \sqrt{441cm^2}$
$r = 21cm$

$Vol = \frac{4}{3}\pi r^3$
$= \frac{4}{3} \times \frac{22}{7} \times 21cm \times 21cm \times 21cm$
$= 38,808cm^3$

26

(a). Angle ABC = Angle ACB = 45°

Angle CAD = 180°– (CDA + ACD)

= 180°– (90° + 45°)

= 180°– 135°

= 45°

(b). Triangle ABC is an Isosceles triangle

27

LCD = 300

$0.42 = \frac{42}{100} \times 300 = 126$.....(iii)

$\frac{11}{25} = \frac{11}{25} \times 300 = 132$.....(iv)

$\frac{12}{30} = \frac{12}{30} \times 300 = 120$.....(i)

$0.41 = \frac{41}{100} \times 300 = 123$.....(ii)

Asc. Order = $\frac{12}{30}, 0.41, 0.42, \frac{11}{25}$

28

(a). L = (10 x 6)m = 60m

(b). W = (10 x 5) = 50m

(c) S.A = L x W

= 60m x 50m

= 3,000m^2

29

$P = \frac{I \times 100}{T \times R}$

$= \frac{20{,}000 \times 100}{2 \times 10}$

= 100,000Frw

A = P + I

100,000Frw
+ 20,000Frw
120,000Frw

30

$A = \frac{h}{2}(a + b)$

$= \frac{4cm}{2}(14cm + 6cm)$

= 2cm x 20cm

= 40cm²

31

Part (a)

$= 2a^2b - ac$

$= (2 \times a \times a \times b) - (a \times c)$

$= (2 \times {}^{-}1 \times {}^{-}1 \times 2) - ({}^{-}1 \times 3)$

$= 4 + 3$

$= 7$

Part (b)

(i). Rectangle

(ii). Length = Length

$3x + 1 = x + 9$

$3x - x = 9 - 1$

$\frac{2x}{2} = \frac{8}{2}$

$x = 4$

Length= (4 + 9) = 13cm

Width = (3 x 4 – 7) = (12 – 7) = 5cm

(iii) Perimeter and area

P = 2(L + W)
= 2(13cm + 5cm)
= 2 x 18cm
= 36cm

A = L x W
=13cm x 5cm
=65cm²

32

Part (a)

Interest for 1st year

$= \frac{P \times T \times R}{100}$

$= \frac{3{,}000{,}000 \times 1 \times 5}{100}$

= 150,000Frw

A = P + I

= 3,000,000Frw + 150,000Frw

= 3,150,000Frw

Interest for 2nd year

$= \frac{P \times T \times R}{100}$

$= \frac{3{,}150{,}000 \times 1 \times 5}{100}$

= 157,500Frw

C.I = Total interest of (1styr + 2ndyr)

= 150,000frw + 157,500Frw

= 307,500Frw.

Part (b)

A = P + C.I

= 3,000,000Frw + 307,500Frw

= 3,307,500Frw.

33

Part (a)

$C = 2\pi r$

$44 = \frac{2 \times 22r}{7}$

$44 \times 7 = 44r$

$\frac{44 \times 7}{44} = \frac{44r}{44}$

$r = 7cm$

$V = \pi r^2 h$

$= \frac{22 \times 7cm \times 7cm \times 10cm}{7}$

$= 1{,}540cm^3$

Part (b)

$TSA = 2\pi r^2 + 2\pi rh$

$= \frac{2 \times 22 \times 7 \times 7}{7} + \frac{2 \times 22 \times 7 \times 10}{7}$

$= 308cm^2 + 440cm^2$

$= 748cm^2$

34

Part (a)

$Vol = \frac{b \times h}{2} \times L$

$= \frac{12cm \times 5cm}{2} \times 25cm$

$= 30cm^2 \times 25cm$

$= 750cm^3$

Part (b)

Hypotenuse (H) $= \sqrt{b^2 + h^2}$

$= \sqrt{(5 \times 5) + (12 \times 12)}$

$= \sqrt{25cm^2 + 144cm^2}$

$= \sqrt{169cm^2}$

= 13cm

TSA = $(b \times h) + L(b + h + H)$

= (12 x 5)cm² + 25(5 + 12 + 13)cm²

= 60cm² + (25 x 30)cm²

= 60cm² + 750cm²

= 810cm²

35

Part (a)

Marks, x	Frequency, f	fx
8	4	32
10	6	60
11	3	33
12	4	48
15	1	15
16	2	32
	Total, f = 20	Total, fx = 220

Part (b)

Mode mark = 10

Part (c)

Mean = $\frac{Total\ fx}{Total\ f} = \frac{220}{20} = 11$

WORKING & ANSWERS FOR PLE 2013

1	2,045 1,055 + 900 4,000	2	3,000 → Three thousand + 5 → five 3,005 → Three thousand, five	3	$= (200 \div 10) + \left(\frac{4}{100} \times 100\right) dag$ $= 20dag + 4dag$ $= 24dag$
4	Angle a = 180°– (110°+ 30°) =180°– 140° = 40°	5	$= \frac{84}{100} \times 25$ = 21	6	$= \frac{3}{7} \times \frac{14}{9}$ $= \frac{2}{3}$
7	$3m = 5 + 4$ $3m = 9$ $\frac{3m}{3} = \frac{9}{3}$ $m = 3$	8	1, 4, 9, 16, 25 (1 x 1) (2 x 2) (3 x 3) (4 x 4) (5 x 5)	9	Each = $\frac{10000}{3+7} = \frac{10000}{10}$ = 1000F First = 3 x 1000 = 3,000F Second = 7 x 1000 = 7.000F
10	= 100% – 20% = 80% $= \frac{80}{100} \times 200kg$ = 160kg	11	$P = 2(L + W)$ $40cm = 2(12 + x)$ $40cm = 24cm + 2x$ $2x = 40cm - 24cm$ $\frac{2x}{2} = \frac{16cm}{2}$ $x = 8cm$	12	2kg = 620Rwf 1kg = (620 ÷ 2)Rwf 8kg = $\left(\frac{620}{2} \times 8\right)$Rwf = 2,480Rwf
13	Let that number be x = 100% + 20% = 120% $\frac{120}{100} \times x = 2,400$ $120x = 2,400 \times 100$ $\frac{120x}{120} = \frac{2,400 \times 100}{120}$ $x = 2,000$	14	4 | 7 | 6 | x 9 | y | 13 | 21 $2x + 1 = y$ $2 \times 7 + 1 = y$ $14 + 1 = y$ $15 = y$ $2x + 1 = y$ $2x + 1 = 21$ $2x = 21 - 1$ $\frac{2x}{2} = \frac{20}{2}$ $x = 10$	15	V = S x S x S = 5cm x 5cm x 5cm = 125cm³ $D = \frac{M}{V}$ $= \frac{200g}{125cm^3}$ = 1.6g/cm³
16	3 | 12 | 15 | 21 | 4 | 5 | 7 HCF = 3 (Olny 3 can divide all the three given numbers at	17	*Teacher'sguidance*	18	P = SP – CP = 3,900,000Frw – 3,000,000Frw = 900,000Frw %P = $\frac{P}{CP} \times 100$ $= \frac{900,000}{3,000,000} \times 100$ = 30%
19	$= \frac{5}{4} \times \frac{16}{15}$ $= \frac{4}{3}$ $= 1\frac{1}{3}$	20	C = $2\pi r$ = 2 x 3.14 x 5cm = 31.4cm	21	= a x b + 2 x a x c = ¯1 x 2 + 2 x ¯1 x ¯3 = ¯2 + 6 = 6 – 2 = 4
22	A square has 4 lines of symmetry. 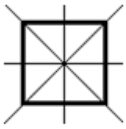	23	1h = 60min 1h 7 2min ~~2h~~ ~~1 2min~~ – 1h 5 0min 0h 2 2min Minutes 60 + 12 = 72 72 – 50 = 22 Hours 2 – 1 = 1 1 – 1 = 0	24	$= \frac{2 \text{ litres}}{500ml}$ $= \frac{(2 \times 1,000)ml}{500 \text{ ml}}$ = 4 bottles
25	$D = Li \times Ni$ $4,500 = 50(Np - 1)$ $4,500 = 50Np - 50$ $4,500 + 50 = 50Np$ $4,550 = 50Np$ $\frac{4,550}{50} = \frac{50Np}{50}$ $Np = 91$	26	1st no = $(x + 1)$ 2n no = $(x + 3)$ 3rd no = $(x + 5)$ $3x + 9 = 39$ $3x = 39 - 9$ $\frac{3x}{3} = \frac{30}{3}$ $x = 10$ 1st = 10 + 1 = 11 2nd =10 + 3 = 13 3rd = 10 + 5 = 15	27	111_{two} =(1x2x2) + (1x2) + (1x1) = 4 + 2 + 1 = 7_{ten} 102_{three}=(1x3x3) + (0x3) + (2x1) = 9 + 2 = 11_{ten} $111_{two} + 102_{three} = 7_{ten} + 11_{ten} = 18_{ten}$

28

6 men = 4 days

1 man = (4 x 6)days

8 men = $\left(\frac{4 \times 6}{8}\right)$days

8 men = 3 days

29

LCD = 56

$\frac{3}{7} = \frac{3}{7} \times 56 = 24 \ldots\ldots\ldots (ii)$

$\frac{5}{14} = \frac{5}{14} \times 56 = 20 \ldots\ldots\ldots (i)$

$\frac{13}{28} = \frac{13}{28} \times 56 = 26 \ldots\ldots\ldots (iii)$

$= \frac{5}{14}, \frac{3}{7}, \frac{13}{28}$

30

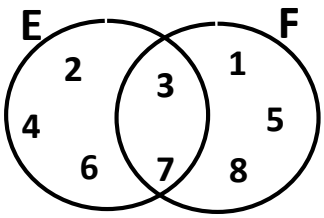

31

Part (a)

LCD = 12 (Multiply terms by LCD)

$12\left(\frac{2x}{4}\right) - 12\left(\frac{x+1}{3}\right) = 12(2)$

$3(2x) - 4(x+1) = 24$

$6x - 4x - 4 = 24$

$2x = 24 + 4$

$\frac{2x}{2} = \frac{28}{2}$

$x = 14$

Part (b)

$3x + 40^o - 10^o = 180^o$

$3x + 30^o = 180^o$

$3x = 180^o - 30^o$

$\frac{3x}{3} = \frac{150^o}{3}$

$x = 50^o$

$x + 40^o = 50^o + 40^o = 90^o$

$x - 10^o = 50^o - 10^o = 40^o$

32

Part (a)

P = $\frac{I \times 100}{T \times R}$

= $\frac{20{,}000 \times 100}{2 \times 10}$

= 100,000Frw

Part (b)

	1st		2nd		Mix
Qty	8	+	12	=	20
Px/kg	250		x		280

$(250 \times 8) + (12 \times x) = (280 \times 20)$

$2{,}000F + 12x = 5{,}600F$

$12x = 5{,}600F - 2{,}000F$

$12x = 3{,}600F$

$\frac{12x}{12} = \frac{3{,}600F}{12}$

$x = 300F$

The cost of the second type is 300F/kg

33

Part (a)

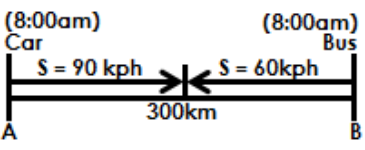

Time taken by each to meet another

$T = \frac{D}{S_1 + S_2}$

$= \frac{300km}{90km/h + 60km/h}$

$= \frac{300km}{150km/hr}$

$= 2hr$

$D = S \times T$(Car's information)

$= (90 \times 2)km$

$= 180km$

Part (b)

$T = 8{:}00am + 2hr$

$= 10{:}00am$

34

Part (a) and part (b)

Teacher's guidance

Part (c)

0	1	3	x
0	2	6	3

$2x = y$

$2x = 3$

$\frac{2x}{2} = \frac{3}{2}$

$x = 1.5$

35

Frequency table

Ages (x)	Frequency (f)	fx
33	4	132
35	2	70
36	1	36
40	2	80
42	1	42
	Total (f)= 10	Total (fx) = 360

Mean = $\frac{Total\ (f)}{Total\ (fx)} = \frac{360}{10} = 36$

WORKING & ANSWERS FOR PLE 2012

1

4 7 10 13 16

(4 + 3) (7 + 3) (10 + 3) (13 + 3)

2

$= 340 \times \frac{4}{170} \times 4$

= 32

3

$4s = 20cm$

$\frac{4s}{4} = \frac{20}{4}$

$s = 5cm$

$A = S \times S$

$= 5cm \times 5cm$

$= 25cm^2$

4

LCD = 12

$= \frac{(\frac{1}{3}\times 12) + (\frac{1}{4}\times 12) + (\frac{5}{12}\times 12)}{12}$

$= \frac{4 + 3 + 5}{12}$

$= \frac{12}{12} = 1$

5

Each = $\frac{7000}{2+5} = \frac{7000}{10}$ = 1000F

First = 2 x 1000 = 2,000F

Second = 5 x 1000 = 5.000F

6

2	140
2	70
5	35
7	7
	1

140 = 2 x 2 x 5 x 7

7

LCD = 105

$\frac{2}{5} = \frac{2}{5} \times 105 = 42 \ldots\ldots\ldots (ii)$

$\frac{1}{3} = \frac{1}{3} \times 105 = 35 \ldots\ldots\ldots (i)$

$\frac{3}{7} = \frac{3}{7} \times 105 = 45 \ldots\ldots\ldots (iii)$

Asc. Order = $\frac{1}{3}, \frac{2}{5}, \frac{3}{7}$

8

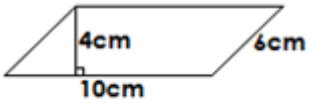

A = b x h

= 10cm x 4cm

= 40 cm²

9

= 100% + 2%

= 102%

$= \frac{102}{100} \times 990Frw$

= 1,009.8Frw

10

$2x + 4 = 8 - 2x$

$2x + 2x = 8 - 4$

$4x = 4$

$\frac{4x}{4} = \frac{4}{4}$

$x = 1$

11

$P = 2(L + W)$

$36 = 2(L + 6)$

$36 = 2L + 12$

$36 - 12 = 2L$

$24 = 2L$

$\frac{24}{2} = \frac{2L}{2}$

$L = 12cm$

A = L x W

= 12cm x 6cm

= 72cm²

12

B	N	R
2	5	1
2	2	0
2	1	1
	0	

1 0 1 1two

\+ 1 0 1two

1 0 0 0 0two

5ten = 101two

13

(a). A∪B = {2, 3, 4. 5, 7, 10, 11}

(b). A∩B = {2, 5}

14

$3x + 4x + 2x = 360^o$

$9x = 360^o$

$\frac{9x}{9} = \frac{360^o}{9}$

$x = 40^o$

15

$D = 0.14dm,$

$r = \frac{D}{2} = \frac{0.14dm}{2} = 0.07dm$

$A = \frac{1}{2}\pi r^2$

$= \frac{1}{2} \times \frac{22}{7} \times \frac{7}{100}dm \times \frac{7}{100}dm$

$= \frac{77}{10,000}dm^2 = 0.0077dm^2$

16

$S = 60km/hr$

$T = 9{:}00am - 8{:}05am$

$= 55min = \frac{55}{60}hr$

$D = S \times T$

$= \frac{60km}{hr} \times \frac{55}{60}hr = 60km$

17

$Angle\ n = 150^o$

$Angle\ m = 180^o - 150^o$

$= 30^o$

18

(a). (60° and 30°), (50° and 40°), (20° and 70°), (45° and 45°), etc

(b) (150° and 30°), (100° and 80°), (90° and 90°), (120° and 60°), etc

19

$3\ people = 12days$

$1\ person = (12 \times 3)days$

$9\ people = \left(\frac{12 \times 3}{9}\right) days$

$= 4days$

20

$h = \sqrt{H^2 - b^2}$

$= \sqrt{(10\ x\ 10) - (8\ x\ 8)}$

$= \sqrt{100 - 64}$

$= \sqrt{36\ cm^2}$

$= 6cm$

21

$x + 50^o = 140^o$

$x = 140^o - 50^o$

$x = 90^o$

22

$Teacher's guidance$

23

$= 100\% - 20\%$

$= 80\%$

$\frac{80}{100} \times CP = SP$

$80CP = 8,000 \times 100$

$\frac{80CP}{80} = \frac{8,000 \times 100}{80}$ = 10,000Frw

24

(a). A Rhombus has <u>2 lines</u> of symmetry

(b). An isosceles triangle has <u>1 line</u> of folding symmetry

25

$5,000Frw = 1book$

$1Frw = \frac{1}{5,000}book$

$24,000Frw = \frac{1}{5,000} \times 24,000$

$= 4bks\ and\ bal\ of\ 4,000Frw$

26

$= 2x^2 + xy - x$

$= 2 \times x \times x + x \times y - x$

$= 2 \times {}^-2 \times {}^-2 + {}^-2 \times 3 - {}^-2$

$= 8 + {}^-6 + 2$

$= 8 + 2 - 6$

$= 10 - 6$

$= 4$

27

$D = \frac{C}{\pi}$

$D = \frac{31.4}{3.14}$

$D = 10cm$

$r = 5cm$

$V = \pi r^2 h$

$= \frac{314}{100} \times 5 \times 5 \times 10$

$= 785cm^3$

28

$Ext = 180^o - int\ angle$

$= 180^o - 150^o$

$= 30^o$

$S = \frac{360^o}{ext\ angle}$

$= \frac{360^o}{30^o}$

$= 12 sides$

29

$Fees = \frac{1}{8}, Car\ loan = \frac{2}{5}$

$Fr.rem = 1 - (fees + loan)$

$= 1 - \left(\frac{1}{8} + \frac{2}{5}\right)\ LCD = 40$

$= 1 - \left(\frac{4 + 16}{40}\right) = 1 - \frac{1}{2} = \frac{1}{2}$

$Fr.rem \times salary = mny\ rem$

$\frac{1}{2} \times salary = 380,000 Frw$

$Salary = 380,000 Frw \times 2$

$Salary = 760,000 Frw$

30

$Let\ the\ total\ number\ be\ x$

$\frac{45}{360} \times x = 40$

$x = \frac{40 \times 360}{45}$

$x = 320 animals$

$Goats = 320 - (pigs + cows)$

$= 320 - (40 + 120)$

$= 320 - 160$

$= 160 goats$

31

Part (a)

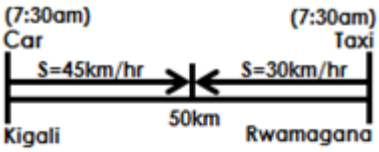

$T = \frac{D}{S_1 + S_2}$

$= \frac{50km}{45km/h + 30km/h}$

$= \frac{50km}{75km/hr} = \frac{2}{3} hr$

$D = S \times T$(Car's information)

$= \left(45 \times \frac{2}{3}\right) km$

$= 30km$

Part (b)

$T = start\ time + duration$

$= 7{:}30am + \left(\frac{2}{3} \times 60\right) min$

$= 7{:}30am + 40min$

$= 8{:}10am$

32

(a). 642 x 50

= (642 x 100) ÷ 2

= 64,200 ÷ 2

= 32,100

(b). 2,224 x 49

$= \left(\frac{2,224 \times 100}{2}\right) - 2,224$

$= \left(\frac{222,400}{2}\right) - 2,224$

= 111,200– 2,224

= 108,976

(c). 16,999 x 99

= (16,999 x 100) – 16,999

= 169,990 – 16,999

= 1,682,901

(d). 4,444 x 25

= (4,444 x 100) ÷ 4

= 444,400 ÷ 4

= 111,100

33

x	f	fx
0	3	0
1	2	2
2	2	4
3	3	9
4	0	0
Total	Tf = 10	Tfx = 15

Mean goals = $\frac{Tfx}{Tf} = \frac{15}{10} = 1.5$

Approximately 2 goals per match.

34

First year

I = $\frac{PTR}{100} = \frac{90000 \times 1 \times 10}{100} =$

$9,000F$

A = 90,000 + 9,000 = 99,000F

Second year

I = $\frac{PTR}{100} = \frac{99000 \times 1 \times 10}{100} =$

$9,900F$

35

	Type A	+	Type B	=	Mixture
Qty	300	+	x	=	$(300 + x)$
Px/kg	300		400		340

Multiply each quantity by its price to form an equation

$(300 \times 300) + (400 \times x) = 340(300 + x)$

$90,000 + 400x = 102,000 + 340x$

$400x - 340x = 102,000 - 90,000$

$60x = 12,000$

$\frac{60x}{60} = \frac{12,000}{60}$

$x = 200F$

The quantity of the second type costs 200F per kg.

WORKING & ANSWERS FOR PLE 2011

1	$= \frac{4 \times \cancel{12}^{\cancel{2}\,1} \times \cancel{21}^{\cancel{7}\,1}}{3 \times \cancel{18}_{\cancel{3}\,1} \times \cancel{14}_{\cancel{2}\,1}} = \frac{4}{3} = 1\frac{1}{3}$	2	$\begin{array}{r} 0.451 \\ +1.002 \\ \hline 1.453 \end{array}$ $\begin{array}{r} 1.45\cancel{3} \\ + \quad 0 \\ \hline 1.45 \end{array}$	3	1h = 60min 1h 84min ~~2h~~ ~~24min~~ - 1h 56min 0h 28min Minutes 60 + 24 = 84 84 – 56 = 28 Hours 2 – 1 = 1 1 – 1 = 0
4	2. 6. 18. 54. 162 . 486 x 3 x 3 x 3 x 3 x 3	5	$\frac{3}{7} \times 21 = (21 \div 7) \times 3$ $= 3 \times 3$ $= 9$	6	LCD after reducing = 28 $\frac{9}{12} = \frac{3}{4} \times 28 = 21 \ldots\ldots (iii)$ $\frac{14}{49} = \frac{2}{7} \times 28 = 8 \ldots\ldots (ii)$ $\frac{21}{147} = \frac{1}{7} \times 28 = 4 \ldots\ldots (i)$ $Smallest\ fraction = \frac{21}{147}$
7	$4s = 44cm$ $\frac{4s}{4} = \frac{44}{4}$ $s = 11cm$ A = S x S = 11cm x 11cm = 121cm²	8	$= 50 - \left(\frac{30}{100} \times 50\right) litres$ $= 50litres - 15litres$ $= 35litres$	9	$= (6 \div 3)x^{2-1}y^{4-2}$ $= 2xy^2$
10	$= ab + 3c$ $= a \times b + 3 \times c$ $= 2 \times {}^{-}1 + 3 \times 3$ $= {}^{-}2 + 9$ $= 9 - 2$ $= 7$	11	$= \frac{5}{3} \times 18,000Frw$ $= 30,000Frw$	12	$P = S \times 8$ $= 6cm \times 8$ $= 48cm$
13	2,000,000 450,000 + 5 $\boxed{2,450,005}$	14	$3men = 4kg$ $1man = \frac{4}{3}kg$ $12men = \left(\frac{4}{3} \times 12\right)kg$ $= 16kg$	15	$I = \frac{P \times T \times R}{100}$ $= \frac{3,000,000 \times 2 \times 10}{100}$ $= 600,000Frw$
16	$Teacher's guidance$	17	$A = \frac{b \times h}{2}$ $= \frac{4cm \times 7cm}{2}$ $= 14cm^2$	18	$P = C + D$ $= \frac{1}{2}\pi D + D$ $= \frac{1}{2} \times \frac{22}{7} \times 70cm + 70cm$ $= 110cm + 70cm$ $= 180cm$
19	$= \left(\frac{25-3}{2}\right) = \frac{22}{2} = 11years$	20	$200F = 1bk$ $1F = \frac{1}{200}bk$ $2,100F = \frac{1}{200} \times 2,100$ $= 10books\ and\ bal\ of\ 100F$	21	$V = S \times S \times S$ $= 6.3cm \times 6.3cm \times 6.3cm$ $= 250.047cm^3$
22	$550F = 1dollar$ $1F = \frac{1}{550}dollar$ $11,000,000F = \frac{1}{550} \times 11,000,000$ $= 20,000dollars$	23	Difference is in the <u>last two digits</u>. $= (80 - 61) + 1$ $= 19 + 1$ $= 20notes$	24	$V = S \times S \times S$ $= 6.3cm \times 6.3cm \times 6.3cm$ $= 250.047cm^3$
25	$= \frac{\sqrt{27 \times 75}}{5}$ $= \frac{\sqrt{2025}}{5}$ $= \frac{45}{5}$ $= 9$	26	$= 100\% + 10\% + 5\%$ $= 115\%$ $= \frac{115}{100} \times 110,000Frw$ $= 126,500Frw$	27	1st year $= \frac{P \times T \times R}{100}$ $= \frac{300,000 \times 1 \times 5}{100}$ = 15,000Frw = 300,000 + 15,000 = 315,000Frw 2nd year $= \frac{P \times T \times R}{100}$ $= \frac{315,000 \times 1 \times 5}{100}$ = 15,750Frw = 300,000 + 15,750 = 330,750Frw
28	$TSA = 2LW + 2LH + 2WH$ = 2(19 x 12 + 19 x 7 + 12 x 7) cm² = 2(228 + 133 + 84) cm² = 2 x 445cm²	29	B + M = Mix 10 + 20 = 30 x 140 160 (10 x x) + (140 x 20) = (160 x 30) 10 x + 2,800 = 4,800	30	$6men = 2days$ $1man = (2 \times 6)days$ $4men = \left(\frac{2 \times 6}{4}\right)days$ $= 3days$

31

Part (a)

LCD = 10

$$10\left(\frac{4x-2}{5}\right) = 10\left(\frac{x}{2}\right) + 10(2)$$
$$2(4x-2) = 5(x) + 10(2)$$
$$8x - 4 = 5x + 20$$
$$8x - 5x = 20 + 4$$
$$3x = 24$$
$$\frac{3x}{3} = \frac{24}{3}$$
$$x = 8$$

Part (b)

$$= 3m - 6n - 2m + 8n$$
$$= 3m - 2m + 8n - 6n$$
$$= m + 2n$$

32

$$= \frac{\left(\frac{4}{15} \times \frac{45}{8}\right) + \left(\frac{5}{7} \times \frac{14}{15}\right)}{\frac{26}{9}}$$
$$= \frac{\frac{3}{2} + \frac{2}{3}}{\frac{26}{9}} = \left(\frac{3}{2} + \frac{2}{3}\right) \div \frac{26}{9}$$
$$= \left(\frac{\frac{3}{2} \times 6 + \frac{2}{3} \times 6}{6}\right) \div \frac{26}{9}$$
$$= \left(\frac{9 + 4}{6}\right) \div \frac{26}{9}$$
$$= \frac{13}{6} \div \frac{26}{9} = \frac{13}{6} \times \frac{9}{26} = \frac{3}{4}$$

33

x	f	fx
5	2	10
7	2	14
9	2	18
10	4	40
11	2	22
12	2	24
13	4	52
Total	Tf = 18	Tfx = 180

Tfx = 180

Mean = $\frac{Tfx}{Tf} = \frac{180}{18} = 10$

34

Part (a)

$$\begin{array}{r} 1011_{two} \\ +\ 110_{two} \\ \hline 10001_{two} \end{array}$$

Part (b)

B	N	R
3	72	0
3	24	0
3	8	2
3	2	2
	0	

$72_{ten} = 2200_{three}$

35

Part (a)

Set B = {s, u, r, f, a, c, e}

Part (b)

A∩B = {f, a, c, e}

Part (c)

A∪B = {a, b, c, d, e, f, s, u, r}

36

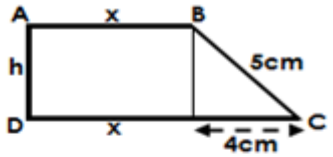

$$h = \sqrt{H^2 - b^2}$$
$$= \sqrt{(5 \times 5)cm^2 - (4 \times 4)cm^2}$$
$$= \sqrt{25cm^2 - 16cm^2}$$
$$= \sqrt{9cm^2}$$
$$= 3cm$$
$$P = AB + BC + CD + DA$$
$$24cm = x + 5 + 4 + x + 3$$
$$24cm = 2x + 12$$
$$24cm - 12cm = 2x$$
$$\frac{12cm}{2} = \frac{2x}{2}$$
$$x = 6cm$$
$$AB = 6cm, CD = 6 + 4 = 10cm$$
$$A = \frac{h}{2}(a + b)$$
$$= \frac{3}{2}(6cm + 10cm)$$
$$= \frac{3cm \times 16cm}{2} = 24cm^2$$

37

$$T = \frac{D}{S_1 + S_2}$$
$$= \frac{170km}{56km/h + 80km/h}$$
$$= \frac{170km}{136km/hr} = \frac{5}{4}hr$$

Distance

D = S x T

D = 56 × $\frac{5}{4}$ = 70km

Part b

T = 9:00am + $\frac{5}{4}hr$

= 9:00am + 1 : 15 = 10:15am

WORKING & ANSWERS FOR PLE 2010

1

Hint: Distributive property
= 55(112 - 12)
= 55 x 100
= 5,500

2

Hundreds

3

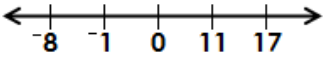

Hint: A number line in arranged in ascending order from left to

= ⁻8, ⁻1, 0, 11, 17

4

$= \frac{31}{1000} \times \frac{11}{10}$

$= \frac{341}{10,000}$

$= 0.0341$

$$\begin{array}{r} 0.03\cancel{4}\cancel{1} \\ +\quad 0 \\ \hline 0.03 \\ \hline \end{array}$$

5

$= \left(\frac{4}{10} \times 1000\right) cm^3$

$= 400cm^3$

6

2, 8, 14, 20, 26

+6 +6 +6 +6

7

$4\ litres = 60km$
$1\ litre = (60km \div 4km)$
$16\ litres = \left(\frac{60 \times 16}{4}\right) km$
$16\ litres = 240km$

8

2	15	24	40
2	15	12	20
2	15	6	10
3	15	3	5
5	5	1	5
	1		1

= 2x2x2x3x5
= 120

9

2	48
2	24
2	12
2	6
3	3
	1

48 = 2 x 2 x 2 x 2 x 3

or 48 = 2^4 x 3^1

10

$4(x+1) = 2x+7$
$4x+4 = 2x+7$
$4x - 2x = 7 - 4$
$2x = 3$
$\frac{2x}{2} = \frac{3}{2}$
$x = 1.5$

11

$= 100\% + 9\%$

$= 109\%$

$= \frac{109}{100} \times 240kg$

$= 261.6kg$

12

$S^2 = 625cm^2$
$\sqrt{S^2} = \sqrt{625cm^2}$
$S = 25cm$
$P = S \times 4$
$= 25cm \times 4$
$= 100cm$

13

4	6	7	x
9	13	y	25

2x + 1 = y
2 x 7 + 1 = y
14 + 1 = y
15 = y

2x + 1 = y
2x + 1 = 25
2x = 25 - 1
x = 24 : 2
x = 12

14

$= \frac{3}{4} \times 2,000Frw$

$= 1,500Frw$

15

$= (4 \times 2)x^{(4+2)}y^{(3+2)}$

$= 8x^6y^5$

16

$1cake = 1.25kg$

$6\ cakes = \left(\frac{125}{100} \times 6\right) kg$

$= 7.5kg\ of\ flour$

17

$C = \pi D$
$= 3.14 \times 30cm$
$= \frac{314 \times 30cm}{100}$
$= 94.2cm$

18

$= \frac{3}{25} \times 150m$

$= 18m$

19

$10men = 4days$
$1man = (4 \times 10)days$
$8men = \left(\frac{4 \times 10}{8}\right) days$
$= 5days$

20

$x = 180^o - (80^o + 30^o)$

$x = 180^o - 110^o$

$x = 70^o$

21

$I = \frac{P \times T \times R}{100}$

$I = \frac{1,200,000 \times 3 \times 8}{100}$

$I = 288,000Frw$

22

$45 = 40 + 5$

$= XL + V$

$= XLV$

23

$A = L \times W$

$= 13cm \times 6cm$

$= 78cm^2$

24

= (45 x 1000)g + 65g + (1000 ÷ 1000)g

= 45,000g + 65g + 1g

= 45,066g

25

$S^2 = 64cm^2$
$\sqrt{S^2} = \sqrt{64cm^2}$
$S = 8cm$
$V = S^3$
$= 8cm \times 8cm \times 8cm$
$= 512cm^3$

26

$P = SP - CP$
$= 6,000Frw - 5,000Frw$
$= 1,000Frw$
$\%P = \frac{P}{CP} \times 100$
$= \frac{1,000}{5,000} \times 100$
$= 20\%$

27

$\frac{x + 12 + 8}{3} = 9$
$\frac{x + 20}{3} = 9$
$x + 20 = (9 \times 3)$
$x = 27 - 20$
$x = 7$

28

Hint: We can use proportions

$$50min = 45km$$

$$1min = \left(\frac{45}{50}\right)km$$

$$(2hr)120min = \left(\frac{45}{50} \times 120\right)km$$

$$= 108km$$

29

$$= \left(\sqrt{64} - \sqrt{25}\right) \div \sqrt{9}$$

$$= (8 - 5) \div 3$$

$$= 3 \div 3$$

$$= 1$$

30

x	11	12	13	14	15
f	4	3	1	1	1

(a). Mode = 11years

(b). Av = $\frac{sum\ of\ ages}{number\ of\ pupild}$

$$= \frac{(11 \times 4) + (12 \times 3) + (13 \times 1) + (14 \times 1) + (15 \times 1)}{10}$$

$$= \frac{44 + 36 + 13 + 14 + 15}{10}$$

$$= \frac{122}{10} = 12.2$$

31

1st year

$$= \frac{P \times T \times R}{100}$$

$$= \frac{1,000,000 \times 1 \times 6}{100}$$

$$I = 60,000Frw$$

$$A = 1,000,000F + 60,000F$$

$$= 1,060,000Frw$$

2nd year

$$= \frac{P \times T \times R}{100}$$

$$= \frac{1,060,000 \times 1 \times 6}{100}$$

$$I = 63,600Frw$$

$$A = 1,060,000F + 63,600F$$

$$= 1,123,600Frw$$

3rd year

$$= \frac{P \times T \times R}{100}$$

$$= \frac{1,123,600 \times 1 \times 6}{100}$$

$$I = 67,416Frw$$

$$A = 1,123,600F + 67,416F$$

$$= 1,191,016Frw$$

32

$$h = \sqrt{H^2 - b^2}$$

$$= \sqrt{(10cm \times 10cm) - (6cm \times 6cm)}$$

$$= \sqrt{100cm^2 - 36cm^2}$$

$$= \sqrt{64cm^2}$$

$$= 8cm$$

$$A = \frac{b \times h}{2}$$

$$= \frac{6cm \times 8cm}{2}$$

$$= 24cm^2$$

33

Part (a)

$$Height\ of\ prism = Length(L)$$

$$Vol = 48cm^3$$

$$\frac{b \times h}{2} \times L = 48cm^3$$

$$\frac{4cm \times 3cm \times L}{2} = 48cm^3$$

$$6cm^2 \times L = 48cm^3$$

$$L = \frac{48cm^3}{6cm^2}$$

$$L = 8cm$$

Part (b)

$$H = \sqrt{b^2 + h^2}$$

$$= \sqrt{(4 \times 4) + (3 \times 3)}$$

$$= \sqrt{16cm^2 + 9cm^2}$$

$$= \sqrt{25cm^2}$$

$$= 5cm$$

$$TSA = (b \times h) + L(b + h + H)$$

$$= (4 \times 3)cm^2 + 8(4 + 3 + 5)cm^2$$

$$= 12cm^2 + 8 \times 12cm^2$$

$$= 12cm^2 + 96cm^2$$

$$= 108cm^2$$

34

Part (a)

Beans + Maize = Mixture

8kg + M = 20kg

M = 20kg – 8kg

M = 12kg

$$20kg\ mix = 12kg\ maize$$

$$1kg\ mix = \frac{12}{20}kg\ maize$$

$$35kg\ mix = \left(\frac{12 \times 35}{20}\right)kg$$

$$= 21kg\ of\ maize$$

Part (b)

50 children = 18days

1 child = (18 x 50)days

30 children = $\left(\frac{18 \times 50}{30}\right) days$

= 30days

35

Part (a)

Hint: First remove the brackets then cross multiply.

$$\frac{4x - 2}{3} = \frac{3x + 9}{2}$$

$$3(3x + 9) = 2(4x - 2)$$

$$9x + 27 = 8x - 4$$

$$9x - 8x = {}^{-}4 - 27$$

$$x = {}^{-}31$$

Part (b)

$$= 2 \times m \times m - 3 \times n \times +2 \times p$$

$$= 2 \times {}^{-}2 \times {}^{-}2 - 3 \times 3 + 2 \times 5$$

$$= 8 - 9 + 10$$

$$= 8 + 10 - 9$$

$$= 18 - 9$$

$$= 9$$

36

Teacher'sguidance

37

Teacher'sguidance

WORKING & ANSWERS FOR PLE 2009

1

$$\begin{array}{r} 246 \\ 309 \\ +254 \\ \hline \boxed{809} \end{array} \qquad \begin{array}{r} 809 \\ -209 \\ \hline \boxed{600} \end{array}$$

2

$= \frac{1}{5} \times 300g$

$= 60g$

3

$$\begin{array}{r} 0.008 \\ 5\overline{)0.04} \\ -0\downarrow \\ 00 \\ -0\downarrow \\ 40 \\ 40 \\ 00 \end{array}$$

4

1h 60min

$\overset{2}{\cancel{3}}h \quad \overset{70}{\cancel{1}}0m$

$-1h \quad 40m$

$1h \quad 30m$

$= 60min + 30min$

$= 90min$

Minutes
60 + 10 = 70
70 – 40 = 30
Hours
3 – 1 = 2
2 – 1 = 1

5

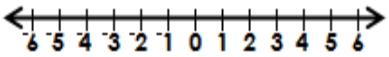

Hint: Integers on a number line are in ascending order from left to right.

0 > ¯1 and ¯5 < ¯1 are true statements

6

$(a).\ Comp = 90^o - 27^o$
$= 63^o$

$(b).\ Supp = 180^0 - 135^o$
$= 45^o$

7

$Chairs = number\ of\ people$

$1\ row = 14 chairs$

$43 rows = (14 \times 43) chairs$

$= 602 chairs$

8

$= \bar{159} - (\bar{467})$
$= \bar{159} - \bar{467}$
$= \bar{159} + 467$
$= 467 - 159$
$= 308$

9

$= \frac{\frac{5}{6} \times 24}{40} = \frac{20}{40} = \frac{1}{2}$

10

$= 2 + 3 + 5 + 7 + 11 + 13$
$= 41$

11

$3.2km = \left(\frac{32}{10} \times 1000\right) = 3200m$
$67dm = (67 \div 10) = 6.7m$
$234cm = (234 \div 100) = 2.34m$
$= 3200m + 6.7 + 2.34m$
$= 3209.04m$

12

$= \frac{11}{5} \times 800$
$= 1,760$

13

$= \frac{7}{16} \times 100$
$= 43.75\%$

14

$= x^{(3-1)} y^{(5-3)}$
$= x^2 y^2$

15

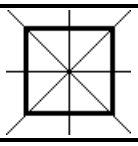

16

$Scale = \frac{5cm}{1.5km}$

$= \frac{5cm}{(1.5 \times 100,000)cm}$

$= \frac{5}{150,000} = \frac{1}{30,000}$

17

$C = 2\pi r$
$= 2 \times \frac{22}{7} \times 42cm$
$= 264cm$

18

$3x - 5x = 13 - 7$
$\bar{2}x = 6$
$\frac{\bar{2}x}{\bar{2}} = \frac{6}{\bar{2}}$
$x = \bar{3}$

19

$I = P \times T \times \frac{R}{100}$

$30,600 = 170,000 \times \frac{9}{12} \times \frac{R}{100}$

$\frac{30,600 \times 12 \times 100}{170,000 \times 9} = R$

$24\% = R$

20

$A = \frac{b \times h}{2}$
$= \frac{8cm \times 6cm}{2}$
$= 24cm^2$

21

$V = \pi r^2 h$
$= \frac{22}{7} \times 7cm \times 7cm \times 10cm$
$= 1,540cm^3$

22

$LCD = 21$

$= \frac{2}{7} \div \left(\frac{\left(\frac{2}{3} \times 21\right) + \left(\frac{4}{7} \times 21\right)}{21}\right)$

$= \frac{2}{7} \div \left(\frac{14 + 12}{21}\right)$

$= \frac{2}{7} \div \frac{26}{21} \quad = \frac{2}{7} \times \frac{21}{26} \quad = \frac{3}{13}$

23

2	4	6	10
2	2	3	5
3	1	3	5
5		1	5
			1

= 2 x 2 x 3 x 5
= 60 seconds
= (60 ÷60)minutes
= 1minute

They will all ring after 1

24

Area of square = Area of rectangle

$S^2 = L \times W$
$S^2 = 16cm \times 9cm$
$S^2 = 144cm^2$
$\sqrt{S^2} = \sqrt{144cm^2}$
$S = 12cm$

25

$\frac{x + 12 + 13 + 15}{4} = 12.5$

$\frac{x + 40}{4} = 12.5$

$x + 40 = 12.5 \times 4$

$x = 50 - 40$

$x = 10$

26

$= 100\% - 10\%$

$= 90\%$

$\frac{90}{100} \times CP = 4320$

$CP = \frac{4320 \times 100}{90}$

$CP = 4,800 Frw$

27

$x + (x + 10) + 2x + 3x = 180^o(n - 2)$
$7x + 10 = 180^o(4 - 2)$
$7x + 10^o = 180^o \times 2$
$7x = 360^o - 10^o$
$\frac{7x}{7} = \frac{350^o}{7}$
$x = 50^o$
$(x + 10) = 50 + 10 = 60^o$
$2x = 50 \times 2 = 100^o$
$3x = 50 \times 3 = 150^o$

28

1st year

$= \frac{P \times T \times R}{100}$

$= \frac{90,000 \times 1 \times 12}{100}$

$I = 10,800Frw$

$A = 90,000F + 10,800F$

$= 100,800Frw$

2nd year

$= \frac{P \times T \times R}{100}$

$= \frac{100,800 \times 1 \times 12}{100}$

$I = 12,096Frw$

$A = 100,800F + 12,096F$

$= 112,896Frw$

29

	A	+	B	=	Mix
Qty	100	+	80	=	180
Px/kg	200		245		x

$(100 \times 200) + (80 \times 245) = (180 \times x)$

$20,000 + 19,600 = 180x$

$39,600 = 180x$

$\frac{39,600}{180} = \frac{180x}{180}$

$220 = x$

Therefore the cost per kg of the mixture is 220F

30

$One\ share = \frac{Total\ sweets}{Total\ shares}$

$= \frac{60\ sweets}{11 + 10 + 9}$

$= \frac{60}{30} sweets$

$= 2\ sweets$

$1^{st}\ Child = 11 \times 2 = 22\ swts$

$2^{nd}\ child = 10 \times 2 = 20\ swts$

$3^{rd} child = 9 \times 2 = 18\ swts$

31 *Teacher's guidance*

32

Part (a)

Hint: We can use proportions

$8cm^3 = 12g$

$1cm^3 = \frac{12g}{8cm^3}$

$9cm^3 = \frac{(12g \times 9cm^3)}{8cm^3}$

$= 13.5g$

Part (b)

q	p
6	4
1	4×6
8	$\frac{4 \times 6}{8} = 3$

33

Part (a)

Hint: cross multiply

$7(2x - 4) = 3(x + 9)$

$14x - 28 = 3x + 27$

$14x - 3x = 27 + 28$

$11x = 55$

$\frac{11x}{11} = \frac{55}{11}$

$x = 5$

Part (b)

$= m \times m \times m - m \times n \times n + n \times y \times y$

$= {}^{-}2 \times {}^{-}2 \times {}^{-}2 - {}^{-}2 \times 3 \times 3 + 3 \times {}^{-}5 \times {}^{-}5$

$= {}^{-}8 + 18 + 75$

$= 18 - 8 + 75$

$= 10 + 75$

$= 85$

34 *Teacher's guidance*

35

Numerator

$= \left(\frac{7}{2} \times \frac{5}{4}\right) \div \left(\frac{5}{2} - \frac{7}{4}\right)$

$= \left(\frac{7}{2} \times \frac{5}{4}\right) \div \left(\frac{10 - 7}{4}\right)$

$= \left(\frac{7}{2} \times \frac{5}{4}\right) \div \frac{3}{4}$

$= \frac{7}{2} \times \frac{5}{4} \times \frac{4}{3}$

$= \frac{35}{6}$

Denominator

$= 2.3 \div 4.6$

$= \frac{23}{10} \div \frac{46}{10}$

$= \frac{23}{10} \times \frac{10}{46}$

$= \frac{1}{2}$

Whole statement

$= Numerator \div Denominator$

$= \frac{35}{6} \div \frac{1}{2}$

$= \frac{35}{6} \times \frac{2}{1}$

$= \frac{35}{3} = 11\frac{2}{3}$

36

$Rukundo = x$

$Karimba = (3 \times x) = 3x$

$x + 3x = 20$

$4x = 20$

$\frac{4x}{4} = \frac{20}{4}$

$x = 5$

$Rukundo = 5\ years\ old$

$Karimba = (3 \times 5) = 15yrs$

In 5 years time

$Rukundo = (5 + 5) = 10\ yrs$

$Karimba = (15 + 5) = 20\ yrs$

Number of times

$= \frac{Karimba's\ age}{Rukundo's\ age}$

$= \frac{20\ yrs}{10\ yrs}$

$= 2\ times$

Therefore Karimba will be twice (2 times) Rukundo's age in 5 years time.

37 *Teacher's guidance*

WORKING & ANSWERS FOR PLE 2008

1

Hint: Distributive property
= 600(0.75 + 0.25)
= 600 x 1
= 600

2

Eleven million	=	11,000,000
eleven thousand	=	11,000
eleven	=	+ 11
		11,011,011

3

$= \frac{6}{5} + \frac{3}{10} \quad (LCD = 10)$

$= \frac{12+3}{10} = \frac{15}{10} = \frac{3}{2} = 1\frac{1}{2}$

4

Hint: Collect like terms
positives first

$= 2x + 5x - 3x - 4x + 5y + y$

$= 7x - 7x + 6y$

$= 6y$

5

6 1m	1 0s	
+ 5 8m	5 0s	$= \frac{120}{60} hr$
1 1 9m	6 0s	
+ 1	- 6 0	$= 2\ hr$
1 2 0m	0 0s	

6

$= \frac{1}{3} \div \frac{1}{12}$

$= \frac{1}{3} \times \frac{12}{1}$

$= 4\ twelfths$

7

$5x - 10 = 2x - 7$

$5x - 2x = {}^{-}7 + 10$

$3x = 10 - 7$

$\frac{3x}{3} = \frac{3}{3}$

$x = 1$

8

2	1296
2	648
2	324
2	162
3	81
3	27
3	9
3	3
	1

$1296 = 2^2 x 2^2 x 3^2 x 3^2$

$\sqrt{1296} = 2x2x3x3$

$= 36$

9

2, 5, 10, 17, 26, 37

+3 +5 +7 +9 +11

10

12	16	20	24
9	12	15	18

Upper numbers are multiples of 4
Lower numbers are multiples of 3
= (3 x 3), (3 x 4), (3 x 5), (3 x 6)
= 9 , 12 , 15 , 18

11

(a). Started Monday 12:00pm
Hint: Change 100hrs to days
= (100 ÷ 24) days
= 4days and 4 hrs
Time = 12:00pm + 4hrs
= At 1600hrs or (4:00pm)

(b). = Monday + 4 days = Friday

12

LCD = 60

$\left(\frac{7}{20} \times 60\right)$ _____ $\left(\frac{11}{30} \times 60\right)$

21_____22

$\frac{7}{20} < \frac{11}{30}$

13

$= 5kg - 1.5kg$

$= 3.5kg$

$= \frac{3.5}{5} = \frac{3.5 \times 10}{5 \times 10} = \frac{35}{50} = \frac{7}{10}$

$Ratio = 7:10$

14

$I = P \times T \times \frac{R}{100}$

$= 300,000 \times \frac{4}{12} \times \frac{8}{100}$

$= 8,000Frw$

15

$CA = 2\pi rh$

$= 2 \times \frac{22}{7} \times \frac{35}{10} cm \times 15cm$

$= 330cm$

16

x	25	27	28	29	30
f	3	1	2	1	2

(a). Mode = 25
(b) Median

25, 25, 25, 27, $\boxed{28}$, 28, 29, 30, 30

Median = 28

17

$= 100\% + 5\%$

$= 105\%$

$\frac{105}{100} \times CP = 525,000$

$105CP = 525,000 \times 100$

$\frac{105CP}{105} = \frac{525,000 \times 100}{105}$

$CP = 500,000Frw$

18

$Bread \quad Salt$

$500g = 5g$

$1g = \left(\frac{5}{500}\right) g$

$150g = \left(\frac{5}{500} \times 150\right) g$

$= 1.5g\ of\ salt$

19

$S = \frac{P}{4} = \frac{100cm}{4} = 25cm$

$A = S \times S$

$= 25cm \times 25cm$

$= 625cm^2$

20

$Ext = 180^o - Int.angle$

$= 180^o - 150^o$

$= 30^o$

$n = \frac{360^o}{Ext}$

$= \frac{360^o}{30^o} = 12sides$

21

$= \left(\frac{25}{10} \times 10,000\right) + \left(\frac{11,000}{100}\right)$

$= 25,000m^2 + 110m^2$

$= 25,110m^2$

22

$r = \frac{D}{2} = \frac{6cm}{2} = 3cm$

$V = \frac{1}{3}\pi r^2 h$

$= \frac{1}{3} \times \frac{22}{7} \times 3 \times 3 \times 14$

$= 132cm^3$

23

$V = M \div D$

$= 178g \div \frac{89}{10} g/cm^3$

$= 178g \times \frac{10}{89} g/cm^3$

$= 20cm^3$

24

Open interval (straight line)

$D = 2.16km$

$Li \times Ni = 2.16km$

$1.8 \times (Np - 1) = \left(\frac{216}{100} \times 1000\right) m$

$1.8Np - 1.8m = 2160m$

$1.8Np = 2160m + 1.8m$

$\frac{1.8Np}{1.8} = \frac{2161.8}{1.8}$

$Np = 1201\ trees$

25	$= 4 \times m + 2 \times x - y$ $= 4 \times {}^{-}2 + 2 \times 0 - {}^{-}3$ $= {}^{-}8 + 0 + 3$ $= 3 - 8$ $= {}^{-}5$	26	$1^{st} distance = 2^{nd} distance$ $S \times T = S \times T$ $40 \times \left(\frac{x+10}{60}\right) = 60 \times \frac{x}{60}$ $2\left(\frac{x+10}{3}\right) = x$ $2x + 20 = 3x$ $20km = 3x - 2x$ $x = 20km$ $The\ distance\ is\ 20km$	27	$John = x$ $Mary = (2 \times x) = 2x$ $Joy = \left(\frac{1}{2} \times 2x\right) = x$ $x + 2x + x = 350,000Frw$ $\frac{4x}{4} = \frac{350,000}{4}$ $x = 87,500Frw$ $John = 87,500Frw$ $Mary = (2 \times 87,500) = 175,000Frw$ $Joy = 87,500Frw$
28	<u>1st year</u> $= \frac{P \times T \times R}{100}$ $= \frac{1,000,000 \times 1 \times 12}{100}$ $I = 120,000Frw$ $A = 1,000,000F + 120,000F$ $= 1,120,000Frw$ <u>2nd year</u> $= \frac{P \times T \times R}{100}$ $= \frac{1,120,000 \times 1 \times 12}{100}$ $I = 134,400Frw$ $A = 1,120,000F + 134,400F$ $= 1,254,400Frw$	29	LCD = 360 $\frac{2}{5} = \frac{2}{5} \times 360 = 144 \ldots (ii)$ $\frac{4}{9} = \frac{4}{9} \times 360 = 160 \ldots (iii)$ $\frac{11}{40} = \frac{11}{40} \times 360 = 99 \ldots (i)$ $= \frac{11}{40}, \quad \frac{2}{5}, \quad \frac{4}{9}$	30	$4s + 3s + 2s = 180^o(n-2)$ $9s = 180^o(3-2)$ $9s = 180^o \times 1$ $\frac{9s}{9} = \frac{180^o}{9}$ $s = 20^o$ $1^{st} angle = 20^o \times 4 = 80^o$ $2^{nd} angle = 20^o \times 3 = 60^o$ $3^{rd} angle = 20^o \times 2 = 40^o$
31	$H = \sqrt{b^2 + h^2}$ $= \sqrt{(5 \times 5) + (12 \times 12)}$ $= \sqrt{25cm^2 + 144cm^2}$ $= \sqrt{169cm^2}$ $= 13cm$ $TSA = (b \times h) + L(b + h + H)$ $= (5 \times 12)cm^2 + 8(5 + 12 + 13)$ $= 60cm^2 + 8 \times 30cm^2$ $= 60cm^2 + 240cm^2$ $= 300cm^2$	32	<u>Part (a)</u> $4x - 4 = 2x + 8$ $4x - 2x = 8 + 4$ $2x = 12$ $\frac{2x}{2} = \frac{12}{2}$ $x = 6$ <u>Part (b)</u> (Multiply the 3 terms by LCD) $6\left(\frac{x}{3}\right) + 6(1) = 6\left(\frac{x-2}{2}\right)$ $2x + 6 = 3(x - 2)$ $2x + 6 = 3x - 6$ $2x - 3x = {}^{-}6 - 6$ ${}^{-}x = {}^{-}12$ $\frac{{}^{-}1x}{{}^{-}1} = \frac{{}^{-}12}{{}^{-}1}$ $x = 12$	33	<table><tr><td>A</td><td>+</td><td>B</td><td>=</td><td>Mix</td></tr><tr><td>120</td><td>+</td><td>x</td><td>=</td><td>(120+x)</td></tr><tr><td>200</td><td></td><td>240</td><td></td><td>210</td></tr></table> (120 x 200) + (240 x x) = 210(120+x) $24,000 + 240x = 25,200 + 210x$ $240x - 210x = 25,200 - 24,000$ $30x = 1,200$ $\frac{30x}{30} = \frac{1,200}{30}$ $x = 40kg$ $The\ second\ type\ has\ 40kg$
34	$= \left(\frac{5}{4} - \frac{7}{10}\right) + \left(\frac{2}{3} + \frac{4}{9}\right) - \frac{1}{4}$ $= \left(\frac{25-14}{20}\right) + \left(\frac{6+4}{9}\right) - \frac{1}{4}$ $= \frac{11}{20} + \frac{10}{9} - \frac{1}{4}$ $= \frac{99 + 200 - 45}{180}$ $= \frac{299 - 45}{180} = \frac{254}{180} = \frac{127}{90}$ $= 1\frac{37}{90}$	35	$x + 2x + 2.5x + 3x + 3.5x = 180^o(n-2)$ $12x = 180^o(5-2)$ $12x = 180^o \times 3$ $12x = 540^o$ $\frac{12x}{12} = \frac{540^o}{12}$ $x = 45^o$ $2x = 45^o \times 2 = 90^o$ $2.5x = 45^o \times \frac{25}{10} = 112.5^o$ $3x = 45^o \times 3 = 135^o$ $3.5x = 45^o \times \frac{35}{10} = 157.5^o$	36	$Teacher's guidance$
				37	<u>Part (a)</u> $12s = 96cm$ $s = \frac{96cm}{12}$ $= 8cm$ $TSA = 6 \times s \times s$ $= 6 \times 8cm \times 8cm$ $= 384cm^2$ $= \frac{384}{100}dm^2$ $= 3.84dm^2$ <u>Part (b)</u> $V = S \times S \times S$ $= 8cm \times 8cm \times 8cm$ $= 512cm^3$

WORKING & ANSWERS FOR PLE 2007

1

$= \frac{5}{3} \div \frac{1}{9}$

$= \frac{5}{3} \times \frac{9}{1}$

$= 15$

2

$\frac{2}{3} \times 900g = \_\_\_\_kg$

$600g = \_\_\_\_kg$

$\frac{600}{1000} = 0.6kg$

3

2	858
3	429
11	143
13	13
	1

858 = 2 x 3 x 11 x 13

4

$3m - 5m = {}^{-}2 - 4$

${}^{-}2m = {}^{-}6$

$\frac{{}^{-}2m}{{}^{-}2} = \frac{{}^{-}6}{{}^{-}2}$

$m = 3$

5

1960 = 1000 + 900 + 60

= M + CM + LX

= MCMLX

6

2	21	45	50
3	21	45	25
3	7	15	25
5	7	5	25
5	7	1	5
7	7		1
	1		

= 2x3x3x5x5x7

= 3,150

7

$6S^2 = 150cm^2$

$\frac{6S^2}{6} = \frac{150cm^2}{6}$

$S^2 = 25cm^2$

$\sqrt{S^2} = \sqrt{25cm^2}$

$S = 5cm$

V = S x S x S

=(5 x 5 x 5)cm³

= 125cm³

8

$= 10y + 5x + 2x - 8y$

$= 10y - 8y + 5x + 2x$

$= 2y + 7x$

9

$x = 40^o + 20^o$

$= 60^o$

10

2	x	8	12
5	17	65	y

$x^2 + 1 = y$

$x^2 + 1 = 17$

$x^2 = 17 - 1$

$\sqrt{x^2} = \sqrt{16}$

$x = 4$

$x^2 + 1 = y$

$12^2 + 1 = y$

$12 \times 12 + 1 = y$

$144 + 1 = y$

$145 = y$

11

$1^{st} no = x + 1$

$2^{nd} no = x + 3$

$3^{rd} no = x + 5$

$3x + 9 = 57$

$3x = 57 - 9$

$\frac{3x}{3} = \frac{48}{3}$

$x = 16$

1st = 16 + 1 = 17

2nd = 16 + 3 = 19

3rd = 16 + 5 = 21

12

$= \left(\frac{32}{10} \times \frac{28}{10}\right) \div \left(\frac{7}{10} \times \frac{8}{1}\right)$

$= \frac{32}{10} \times \frac{28}{10} \times \frac{10}{7} \times \frac{1}{8}$

$= \frac{8}{5}$

$= 1.6$

13

Let that number be x

$= 100\% + 15\%$

$= 115\%$

$\frac{115}{100} \times x = 3,450$

$x = \frac{3,450 \times 100}{115}$

$x = 3,000Frw$

14

= (60 x 60)s + (60 x 3)s + (2 x 1)s

=3600sec + 180sec + 2sec

= 3,782sec

15

$P = SP - CP$

$= 2,640Frw - 2,400Frw$

$= 240Frw$

$\%P = \frac{P}{CP} \times 100$

$= \frac{240 \times 100}{2,400}$

$= 10\%$

16

$= 7 + 0 + 4 + 7 + 0$

$= 18$

The sum of digits (18) is divisible by 9.

17

$= m^2 + 2ab - n$

$= m \times m + 2 \times a \times b - n$

$= 2 \times 2 + 2 \times 3 \times {}^{-}1 - {}^{-}4$

$= 4 - 6 + 4$

$= 4 + 4 - 6$

$= 8 - 6$

$= 2$

18

Total parts = 2 + 3 =5

$John = \frac{2}{5} \times 28,000 = 11,200F$

$Peter = \frac{3}{5} \times 28,000 = 16,800F$

19

$Ext = 180^o - Int$

$= 180^o - 120^o$

$= 60^o$

$n = \frac{360^o}{Ext} = \frac{360^o}{60^o} = 6sides$

20

$M = D \times N$

$= \frac{126kg}{100m^3} \times 60m^3$

$= 75.6kg$

21

$D = S \times T$

$= 60km/hr \times 1\frac{20}{60}hr$

$= 60km/hr \times 1\frac{1}{3}hr$

$= 60km/hr \times \frac{4}{3} = 80km$

22

$= (212 - 141) + 1$

$= 71 + 1$

$= 72pages$

23

$A = \frac{b \times h}{2}$

$= \frac{7cm \times 16cm}{2}$

$= 56cm^2$

24

$5men = 4days$

$1man = (4 \times 5)days$

$8men = \left(\frac{4 \times 5}{8}\right)days$

$= 2\frac{1}{2}days$

25

2 , 4 , 12 , 48 , 240 , 1440

x 2 x 3 x 4 x 5 x 6

26

$35km = 2.5litres$

$1km = \left(\frac{2.5}{35}\right)litres$

$280km = \left(\frac{2.5 \times 280}{35}\right)l$

$280km = 20litres$

$1litre = 600F$

$20litres = (600 \times 20)Frw$

$= 12,000Frw$

27

$Rev = \frac{Distance}{Circumference\ of\ wheel}$

$C = \pi D$

$= \frac{22}{7} \times 70cm$

$= 220cm$

$Rev = \frac{8.8km}{220cm}$

$= \frac{(8.8 \times 100,000)cm}{220cm}$

$= \frac{880,000cm}{220cm}$

$Rev = 4,000$

28

$A = (Trapezium) + (Trapezium)$

$= \frac{h(a+b)}{2} + \frac{h(a+b)}{2}$

$= \frac{5(5+6)}{2} cm^2 + \frac{3(6+4)}{2} cm^2$

$= \frac{5 \times 11}{2} cm^2 + \frac{3 \times 10}{2} cm^2$

$= 27.5cm^2 + 15cm^2$

$= 42.5cm^2$

29

Cost of potatoes = p, beans =(p + 70)

$3p + 4(p + 70) = 840$

$3p + 4p + 280 = 840$

$7p = 840 - 280$

$\frac{7p}{7} = \frac{560}{7}$

$p = 80F$

$Beans = (80 + 70) = 150Frw/kg$

30

$I = P \times T \times \frac{R}{100}$

$12,000 = 800,000 \times \frac{3}{12} \times \frac{R}{100}$

$12,000 = 2,000R$

$\frac{12,000}{2,000} = \frac{2,000R}{2,000}$

$R = 6\%$

31

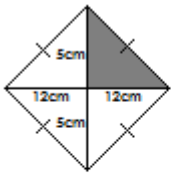

$D_1 = 10cm$

$D_2 = 24cm$

$A = \frac{D_1 \times D_2}{2}$

$= \frac{10cm \times 24cm}{2}$

$= 120cm^2$

Part (b)

$H = \sqrt{b^2 + h^2}$

$= \sqrt{(5 \times 5) + (12 \times 12)cm^2}$

$= \sqrt{25cm^2 + 144cm^2}$

$= \sqrt{169cm^2}$

$= 13cm$

$P = S \times 4$

$= 13cm \times 4$

$= 52cm$

32

Numerator

$= \frac{1}{5} \times \left(\frac{27}{4} - \frac{475}{100}\right) \times \left(\frac{3875}{1000} - \frac{19}{8}\right)$

$= \frac{1}{5} \times \left(\frac{27}{4} - \frac{19}{4}\right) \times \left(\frac{31}{8} - \frac{19}{8}\right)$

$= \frac{1}{5} \times \left(\frac{27 - 19}{4}\right) \times \left(\frac{31 - 19}{8}\right)$

$= \frac{1}{5} \times \frac{8}{4} \times \frac{12}{8}$

$= \frac{3}{5}$

Denominator

$= \left(\frac{15}{10} \times \frac{15}{10}\right) \div \frac{5}{2}$

$= \frac{15}{10} \times \frac{15}{10} \times \frac{2}{5}$

$= \frac{9}{10}$

Whole statement

$= Numerator \div Denominator$

$= \frac{3}{5} \div \frac{9}{10} \quad = \frac{3}{5} \times \frac{10}{9} \quad = \frac{2}{3}$

33

First commission

$= \frac{10}{100} \times 50,000,000Frw$

$= 5,000,000Frw$

$Rest = 90000000 - 50000000$

$= 40,000,000Frw$

Second commission

$= \frac{3}{100} \times 40,000,000Frw$

$= 1,200,000Frw$

$Tax = \frac{5}{100} \times 90,000,000F$

$= 4,500,000Frw$

Importer receives

= Total sales – (Tot. comm. + tax)

= 90,000,000 – (5,000,000 + 1,200,000 + 4,500,000)

$= 90,000,000 - 10,700,000$

$= 79,300,000Frw$

34

Part (a)

LCD = $2x$

$2x\left(\frac{2x-4}{x}\right) - 2x\left(\frac{6x+2}{2x}\right) = 2x(0)$

$2(2x - 4) - (6x + 2) = 0$

$4x - 8 - 6x - 2 = 0$

$4x - 6x - 8 - 2 = 0$

$^-2x - 10 = 0$

$^-2x = 10$

$\frac{^-2x}{^-2} = \frac{10}{^-2}$

$x = {}^-5$

Part (b)

Let that number be x

$x \times 4 = x + 6$

$4x = x + 6$

$4x - x = 6$

$3x = 6$

$\frac{3x}{3} = \frac{6}{3}$

$x = 2$

35

Part (a)

11yrs = 360°–(85 + 45 + 90 + 55 + 60)°

= 360°–335°

= 25°

Pupils = $\frac{10 \times 360}{25} = 144\ pupils$

Part (b)

$= \frac{144}{360} = \frac{2}{5}$

$12yrs = \frac{2}{5} \times 90 = 36\ pupils$

$13yrs = \frac{2}{5} \times 45 = 18\ pupils$

$14yrs = \frac{2}{5} \times 85 = 34\ pupils$

$15yrs = \frac{2}{5} \times 55 = 22\ pupils$

$16yrs = \frac{2}{5} \times 60 = 24\ pupils$

36

c = 60° (Corresponding angles)

b = 180°– (40° + 60°) (triangle)

= 180°– 100°

= 80°

d = b = 80° (opposite angles)

e = 180°– b (straight line)

= 180°– 80°

= 100°

a = e = 100° (opposite angles)

g = d = 80° (alternate angles)

f = a = 100° (corr. angles)

37

$x - axis$

$20\ sq = 1hr$

$20sq = 60min$

$1sq = \frac{60}{20} min$

$1sq = 3min$

$y - axis$

$10\ sq = 10km$

$1sq = 1km$

(a). 10 sq on y-axis = 10km

(b). 10 sq on x-axis = (10 x 3) = 30 min

Time = 10:30am

(c). 5 sq on y-axis = 5km

(d). At 11:00am = 15 sq on y-axis

= 15km

(e). $AS = \frac{Total\ distance}{Total\ time\ taken} = \frac{20km + 5km + 15km}{30min + 30min + 1hour} = \frac{40km}{2hr} = 20km/hr$

WORKING & ANSWERS FOR PLE 2006

1

$= \left(\frac{25}{100} \times 600\right) + \left(40 \times \frac{8}{5}\right)$
$= 150 + 64$
$= 214$

2

$y = 151^o (corresp.\ angles)$
$x = 180^o - 151^o$
$= 29^o$

3

$S = D \div T$
$= 100km \div \frac{4}{3} hr$
$= 100km \times \frac{3}{4} hr \quad = 75km$

4

$^-4 + 10 = 5x - 2x$
$10 - 4 = 3x$
$6 = 3x$
$\frac{6}{3} = \frac{3x}{3}$
$x = 2$

5

$= \frac{11}{6} - \frac{7}{12}$ (LCD = 12)
$= \frac{22 - 7}{12}$
$= \frac{15}{12} = \frac{5}{4} = 1\frac{1}{4}$

6

2	15	24	30
2	15	12	15
2	15	6	15
3	15	3	15
5	5	1	5
	1		1

= 2x2x2x3x5
=120

7

$= (4 \div 2)a^{(2-1)}b^{(3-2)}$
$= 2ab$

8

$1^{st} no = \frac{48 + 12}{2} = \frac{60}{2} = 30$
$2^{nd} no = \frac{48 - 12}{2} = \frac{36}{2} = 18$

9

$a = 163^o - 80^o$
$a = 83^o$

10

$$\begin{array}{r} 3\ 9\ 6\ 4 \\ -\ 1\ 7\ 0\ 5 \\ \hline 2\ 2\ 5\ 9 \end{array}$$

Ones: 5 + 9 = 14 (write 4)
Tens: 6 – 1 = 5, (5 – 5 = 0)
Hundreds = 7 + 2 = 9
Thousands = 3 – 2 = 1

11

$\left(0.54 = \frac{27}{50}\right), \left(\frac{32}{80} = \frac{2}{5}\right)$ (LCD = 150
$\frac{27}{50} \times 150 = 81 \ldots\ldots\ldots (ii)$
$\frac{2}{3} \times 150 = 100 \ldots\ldots\ldots (iii)$
$\frac{2}{5} \times 150 = 60 \ldots\ldots\ldots (i)$
$Asc.order = \frac{32}{80}, 0.54, \frac{2}{3}$

12

$= 3x - 6y - 2x - 2y + 15y$
$= 3x - 2x + 15y - 6y - 2y$
$= x + 15y - 8y$
$= x + 7y$

13

2	20	50	70
5	10	25	35
	2	5	7

HCD = 2 x 5
= 10

14

$= \frac{25 + 15}{4}$
$= \frac{40}{4} = 10$

15

10	5	2	1
0.1	0.2	0.5	1

$y = 1 \div x \qquad y = 1 \div x$
$y = 1 \div 5 \qquad y = 1 \div 1$
$y = 0.2 \qquad y = 1$

16

$= 160cm : 5m$
$= 160cm : (5 \times 1000cm$
$= 160cm : 500cm$
$= \frac{160cm}{500cm}$
$= \frac{8}{25}$
$= 8 : 25$

17

$= 180^o(n - 2)$
$= 180^o(15 - 2)$
$= 180^o \times 13$
$= 2,340^o$

18

$L = L, \qquad W = (L - 2)$
$P = 24cm$
$2(L + W) = 24cm$
$2(L + L - 2) = 24cm$
$4L - 4 = 24cm$
$4L = 24cm + 4cm$
$\frac{4L}{4} = \frac{28cm}{4}$ A= L x W
$L = 7cm$ = 7cm x 5cm
$W = 7 - 2 = 5cm$ =35cm²

19

$P = \frac{I \times 100}{T \times R}$
$= \frac{40,000 \times 100}{2 \times 5}$
$= 400,000Frw$

20

$= 6 \times 2$
$= 12\ triangles$

21

$30\ eggs = 1800g$
$1\ egg = \left(\frac{1800}{30}\right) g$
$12\ eggs = \left(\frac{1800 \times 12}{30}\right) g$
$= 720g$

22

$5km = 1cm$
$1km = \frac{1cm}{5km} = \frac{1cm}{(5 \times 1,000,000)cm}$
$2km = \frac{(2 \times 1,000,000)cm}{(5 \times 1,000,000)cm}$
$= 0.4cm$

23

$= 100\% + 20\%$
$= 120\%$
$\frac{120}{100} \times CP = 54,000Frw$
$CP = \frac{54,000 \times 100}{120}$
$CP = 45,000Frw$

24

1 , 3 , 12 , 60 , 360 , 2520
x3 x4 x5 x6 x7

25

Let a pen cost x and a pencil y
$x + y = 150 \ldots\ldots (i)$
$4x + 5y = 650 \ldots\ldots (ii)$
$4(x + y = 150)$
$1(4x + 5y = 650)$
$4x + 4y = 600$
$4x + 5y = 650$
$5y - 4y = 650 - 600$
$y = 50\ (A\ pencil\ costs\ 50Frw)$
$x = 150 - 50$
$x = 100\ (A\ pen\ costs\ 100Frw)$

26

1st year

$= \frac{50,000 \times 1 \times 8}{100}$
$I = 4,000Frw$

Amount
50,000
+ 4,000
54,000

2nd year

$= \frac{54,000 \times 1 \times 8}{100}$
$I = 4,320Frw$

Comp. Interest
4,000 Frw
+4,320 Frw
8,320 Frw

27

$= 100\% - 20\%$
$= 80\%$
$\frac{80}{100} \times CP = 1,000$
$CP = \frac{1,000 \times 100}{80}$
$CP = 1,250$
$2kg = 1,250frw$
$1kg = (1,250 \div 2)Frw$
$= 625Frw$

28

$P = 36cm$

$C + D = 36cm$

$\frac{1}{2}\pi D + D = 36$

$\frac{1}{2} \times \frac{22}{7} D + D = 36$

$\frac{11D}{7} + D = 36$

$11D + 7D = 36 \times 7$

$18D = 36 \times 7$

$\frac{18D}{18} = \frac{36 \times 7}{18}$

$D = 14cm$

$r = \frac{D}{2} = \frac{14cm}{2}$

$= 7cm$

$A = \frac{1}{2}\pi r^2$

$= \frac{1}{2} \times \frac{22}{7} \times 7 \times 7$

$= 77cm^2$

29

$Tiles = \frac{Area\ of\ rectangular\ path}{Area\ of\ each\ square\ tile}$

$= \frac{L \times W}{S \times S}$

$= \frac{40m \times 1.2m}{20cm \times 20cm}$

$= \frac{48m^2}{400cm^2}$

$= \frac{(48 \times 10,000)cm^2}{400cm^2}$

$= 1,200\ tiles$

30

A	+	B	=	Mix
100	+	200	=	300
180		150		x

(100 x 180) + (200 x 150) = (300 x x)

18,000 + 30,000 = 300x

48,000 = 300x

$\frac{48,000}{300} = \frac{300x}{300}$

$x = 160F$

31

$h = \sqrt{H^2 - b^2}$

$= \sqrt{(10 \times 10)cm^2 - (6 \times 6)}$

$= \sqrt{100cm^2 + 36cm^2}$

$= \sqrt{64cm^2}$

$= 8cm$

$P = b + h + H$

$= 6cm + 8cm + 10cm$

$= 24cm$

$A = \frac{b \times h}{2} = \frac{6cm \times 8cm}{2} = 24cm^2$

32

Part (a)

$5(x + 1) = 4(x + 3)$

$5x + 5 = 4x + 12$

$5x - 4x = 12 - 5$

$x = 7$

Part (b)

$substitution\ \ x = 7$

$= \frac{x \times x - 2 \times x - 14}{x}$

$= \frac{7 \times 7 - 2 \times 7 - 14}{7}$

$= \frac{49 - 14 - 14}{7}$

$= \frac{49 - 28}{7} = \frac{21}{7} = 3$

33

$D = 44cm, R = (44 \div 2) = 22cm$

$d = 40cm, r = (40 \div 2) = 20cm$

$h = 10m = (10 \times 100) = 1000cm$

$V = Vol\ of\ outer - inner\ cylinder$

$= \pi R^2 h - \pi r^2 h$

$= \pi h(R^2 - r^2)$

$= 3.14 \times 1000(22 \times 22 - 20 \times 20)$

$= 3140cm(484 - 400)cm^2$

$= 3140cm \times 84cm^2$

$= 263,760cm^3$

34

$Time = \frac{Product\ of\ time\ (POT)}{Sum\ of\ time\ (SOT)}$

$= \frac{5 \times 7}{5 + 7} = \frac{35}{12} = 2\frac{11}{12}hrs$

$= 2hr\left(\frac{11}{12} \times 60\right)min$

$= 2hr\ \ \ 55min$

35

$Boxing = 360^o - (108 + 126 + 54)$

$= 360^o - 288^o$

$= 72^o$

$Fraction\ to\ be\ used = \frac{40}{360} = \frac{1}{9}$

$Boxing = \frac{1}{9} \times 72 = 8\ students$

$Tennis = \frac{1}{9} \times 54 = 6\ students$

$Football = \frac{1}{9} \times 126 = 14\ students$

$Volleyball = \frac{1}{9} \times 108 = 12\ students$

36

Part (a)

$1day = 10kg$

$(1\ week)7days = (10 \times 7)kg$

$= 70kg$

Part (b)

$1kg = 600Frw$

$70kg = (600 \times 70)Frw$

$= 42,000Frw$

Part (c)

$Not\ used = (50,000 - 42,000)F$

$= 8,000Frw$

$\%Not\ used = \frac{8,000}{50,000} \times 100$

$= 16\%$

37

$\underline{x - axis}$

$10sq = 1hr$

$10sq = 60min$

$1sq = (60 \div 10)min$

$1sq = 6min$

$\underline{y - axis}$

$10sq = 10km$

$1sq = (10 \div 10)km$

$1sq = 1km$

$(a). 6min = 1km(The\ car\ travels\ 1km\ in\ 6\ minutes)$

$(b). 15km = (15 \times 6)min$

$= 90min$

$= \frac{90}{60}hr = 1\frac{1}{2}hr\ (The\ car\ takes\ 1hr\ 30min\ to\ travel\ 15km)$

$(c). = 10\ sq\ on\ x - axis$

$= (10 \times 6)min$

$= 60min = 1hour\ (The\ car\ stops\ for\ 1\ hour)$

$(d). AS = \frac{Total\ distance}{Total\ time\ taken} = \frac{20km + 30km}{2hr + 1hr + 2hr} = \frac{50km}{5hr} = 10km/hr$

$(The\ average\ speed\ of\ the\ car\ for\ the\ whole\ journey\ was\ 10km/hr)$

WORKING & ANSWERS FOR PLE 2005

1

$= \left(\frac{7}{3} \times \frac{9}{14}\right) + \frac{3}{4}$

$= \frac{3}{2} + \frac{3}{4} = \frac{6+3}{4} = \frac{9}{4} = 2\frac{1}{4}$

2

$8x - 2x = 5 + 7$

$6x = 12$

$\frac{6x}{6} = \frac{12}{6}$

$x = 2$

3

Total parts = 3 + 7 = 10

$1^{st} share = \frac{3}{10} \times 10,000 = 3,000kg$

$2^{nd} share = \frac{7}{10} \times 10,000 = 7,000kg$

4

3	45	60
5	15	20
	3	4

HCF = 3 x 5
= 15

5

$= 4m - 12n + 12 - 3m + 3n - 12$

$= 4m - 3m + 3n - 12n + 12 - 12$

$= m - 9n$

6

$x = 360^o - (145^o + 160^o)$

$= 360^o - 305^o$

$= 55^o$

7

$A = \frac{b \times h}{2}$

$= \frac{6cm \times 10cm}{2} = 30cm^2$

8

$= \frac{8}{10} \div \frac{5}{100}$

$= \frac{8}{10} \times \frac{100}{5} = 16$

9

$I = P \times T \times \frac{R}{100}$

$= 240,000 \times \frac{8}{12} \times \frac{5}{100}$

$= 8,000Frw$

10

$C = 2\pi r$

$= 2 \times 3.14 \times 5cm$

$= 31.4cm$

11

$m = 30^o (corr. angles)$

$n = 180^o - 30^o (straight\ line)$

$= 150^o$

12

$D = M \div V$

$= 96g \div 12cm^3$

$= 8g/cm^3$

13

$= \frac{162}{9} + \frac{2 \times 80}{10}$

$= 18 + 16$

$= 34$

14

$TSA = 24cm^2$

$6S^2 = 24cm^2$

$\frac{6S^2}{6} = \frac{24cm^2}{6}$

$S^2 = 4cm^2$

$\sqrt{S^2} = \sqrt{4cm^2}$

$S = 2cm$

$V = S \times S \times S$

$= 2cm \times 2cm \times 2cm$

$= 8cm^3$

15

$6km = (6 \times 1000)m$

$= 6,000m$

$50min = (50 \times 60)sec$

$= 3,000sec$

$S = \frac{D}{T} = \frac{6,000m}{3,000s} = 2m/s$

16

Let his old salary be x

$\frac{3}{100} \times x = 9,000$

$x = \frac{9000 \times 100}{3} = 300,000Frw$

$New\ salary = Old\ salary + increase$

$= 300,000F + 9,000F$

$= 309,000Frw$

17

2 , 5 , 10 , 17 , 28 , 41 , 58

+3 +5 +7 +11 +13 +17

18

$P = SP - CP$

$= 75,000Frw - 60,000Frw$

$= 15,000Frw$

$\%P = \frac{P}{CP} \times 100$

$= \frac{15,000}{60,000} \times 100$

$= 25\%$

19

$P = S \times 4$

$= 5cm \times 4$

$= 20cm$

20

$\frac{x + 3 + 5 + 7 + 8}{5} = 5$

$\frac{x+23}{5} = 5$

$x + 23 = 5 \times 5$

$x = 25 - 23$

$x = 2$

21

$30\ eggs = 1,500Frw$

$1\ egg = \left(\frac{1,500}{30}\right) Frw$

$12\ eggs = \left(\frac{1,500 \times 12}{30}\right) Frw$

$= 600Frw$

22

2	4	5	x	10
5	9	y	19	21

$2x + 1 = y$

$2 \times 5 + 1 = y$

$10 + 1 = y$

$11 = y$

$2x + 1 = y$

$2x + 1 = 19$

$2x = 19 - 1$

$\frac{2x}{2} = \frac{18}{2}$

$x = 9$

23

$4\ boys = 9\ days$

$1\ boy = (9 \times 4) days$

$6\ days = \left(\frac{9 \times 4}{6}\right) days$

$= 6\ days$

24

$= m \times m \times p - 2 \times n \times p$

$= 2 \times 2 \times 3 - 2 \times {}^{-}4 \times 3$

$= 12 + 24$

$= 36$

25

Hint: Express 181 as a sum of two square numbers then find their square roots.

$181 = 100 + 81$

$1^{st} = \sqrt{100} = 10$

$2^{nd} = \sqrt{81} = 9$

The numbers are 9 and 10

26

$\frac{3 \times 5}{5 \times 5} = \frac{15}{25}, \frac{60 \div 5}{125 \div 5} = \frac{12}{25},$

$\frac{39 \div 3}{75 \div 3} = \frac{13}{25},$

$0.56 = \frac{56 \div 4}{100 \div 4} = \frac{14}{25}$

All fractions have the same denominators, arrange considering the numerators.

$= \frac{15}{25}, \frac{14}{25}, \frac{13}{25}, \frac{12}{25}$

$= \frac{3}{5}, 0.56, \frac{39}{75}, \frac{60}{125}$

27

2	4	6	10
2	2	3	5
3	1	3	5
5		1	5
			1

LCM = 2 x 2 x 3 x 5
= 60min
= (60 ÷ 60) hr
= 1 hour

28

A	+	B	=	Mix
40	+	x	=	$(40+x)$
200		120		160

$(200 \times 40) + (120 \times x) = 160(40 + x)$

$8,000 + 120x = 6,400 + 160x$

$8,000 - 6,400 = 160x - 120x$

$1,600 = 40x$

$\frac{1,600}{40} = \frac{40x}{40}$

$x = 40$

Quantity of maize is 40kg

29

Part (a)

Let total number be t

$\frac{110}{360} \times t = 220 Teachers$

$t = \frac{220 \times 360}{110} = \frac{10 \times 720}{360} = 20$

$t = 720$

Part (b)

Boys = Total – (Girls + teachers)

= 720 – (220 + 20)

= 720 – 240

= 480 boys

30

$C = 180^o - (90^o + 20^o)\ (triangle)$

$= 180^o - 110^o$

$= 70^o$

$b = C = 70^o (Isosceles\ triangle)$

$a = 20^o\ (Symmetry\ line)$

Symmetry lines divides the triangle into two equal angles and two equal right angled triangles.

31

x	f	fx
0	3	0
1	3	3
2	1	2
3	3	9
4	5	20
5	7	35
6	1	6
7	2	14
Total	Tf = 25	Tfx = 89

Part (b)

$Average = \frac{Tfx}{Tf} = \frac{89}{25} = 3.56$

32

$12x + 60^o = 180^o(n - 2)$

$12x + 60^o = 180^o(5 - 2)$

$12x + 60^o = 180^o \times 3$

$12x + 60^o = 540^o$

$12x = 540^o - 60^o$

$12x = 480^o$

$\frac{12x}{12} = \frac{480^o}{12}$

$x = 40^o$

$2x = 2 \times 40^o = 80^o$

$(3 \times 40^o + 11^o) = 120^o + 11^o = 131^o$

$(2 \times 40^o + 34^o) = 80^o + 34^o = 114^o$

$(2 \times 40^o + 11^o) = 80^o + 11^o = 91^o$

$(3 \times 40^o + 4^o) = 120^o + 4^o = 124^o$

33

$4\ months = \frac{4}{12} = \frac{1}{3} yr\ (3\ times)$

1st third of a year

$I = 250,000 \times \frac{1}{3} \times \frac{9}{100} = 7,500F$

$A = 250,000 + 7,500 = 257,500F$

2nd third of a year

$I = 257,500 \times \frac{1}{3} \times \frac{9}{100} = 7,725F$

$A = 257,500 + 7,725 = 265,225F$

3rd third of a year (Beg. of year)

$I = 265,225 \times \frac{1}{3} \times \frac{9}{100} = 7,956.75F$

$A = 265,225 + 7,956.75$

$= 273,181.75Frw$

34

Part (a)

$(i). Ang. ABD = (60^o \div 2) = 30^o$

$(ii). Ang. ADB = 180^o - (60^o + 30^o)$

$= 180^o - 90^o$

$= 90^o$

$(iii). Ang. DAE = (90^o \div 20) = 45^o$

$(b). \overline{AD} = (10cm \div 2) = 5cm$

$(c). = \frac{b \times h}{2} = \frac{(5 \times 8.7)}{2} = 21.75cm^2$

$(d). BAE = BAD + DAE$

$= 60^o + 45^o$

$= 105^o$

35

Part (a)

Distance covered by cyclist before motorist started moving

$D = S \times T = 15km/hr \times 2hr = 30km$

Time taken by motorist to catch up with cyclist

$T = \frac{D}{S_2 - S_1} = \frac{30km}{45 - 15} = \frac{30}{30} = 1hr$

Distance from Kigali covered when motorist overtake cyclist

$D = S \times T = 45km/hr \times 1hr = 45km$

Part (b)

$T = 8:00am + 2hr + 1hr$

$= 11:00am$

36

Part (a) $(Teacher's guidance)$

Part (b)

$TSA = 2(LW + WH + LH)$

$= 2(12 \times 6 + 6 \times 5 + 12 \times 5)cm^2$

$= 2(72 + 30 + 60)cm^2$

$= 2 \times 162cm^2$

$= 324cm^2$

Part (c)

$V = L \times W \times H$

$= 12cm \times 6cm \times 5cm$

$= 360cm^3$

37

Part (a) $(Teacher's guidance)$

Part (b)

$x - axis$

$5sq = 60min$

$1sq = (60 \div 5)min$

$= 12min$

$y - axis$

$5sq = 5km$

$1sq = 1km$

$(b). 23km = 4h\ (3 \times 12)min$

$= 4hr\ 36min$

$(c). = 7km$

SUMMARY OF FORMULAS

1	**RECTANGLE** $A = L \times W$ Therefore $L = \frac{A}{W}$ and $W = \frac{A}{L}$ $P = L + W + L + W$ or $2(L + W)$	2	**SQUARE** $A = S \times S$ or S^2 Therefore $S = \sqrt{A}$ $P = S + S + S + S$ or $4S$ Therefore $S = \frac{P}{4}$	3	**TRIANGLE** $A = \frac{b \times h}{2}$ Therefore $b = \frac{2A}{h}$ and $h = \frac{2A}{b}$ $P = b + h + H \quad (S + S + S)$
4	**RHOMBUS** $A = \frac{D_1 \times D_2}{2}$ $P = S + S + S + S$ or $4S$	5	**TRAPEZIUM** $A = \frac{h(a + b)}{2}$ $P =$ (sum of the length of all the four sides)	6	**PARALLELOGRAM** $A = b \times h$ $P =$ (lengths′sum of 4 sides)
7	**CIRCLE** $A = \pi r^2$ Therefore $r = \sqrt{\frac{A}{\pi}}$ $C = 2\pi r$ or πD Therefore $D = \frac{C}{\pi}$ or $r = \frac{C}{2\pi}$	8	**SEMI-CIRCLE** $A = \frac{1}{2}\pi r^2$ $C = \frac{1}{2}\pi D$ $P = \frac{1}{2}\pi D + D$	9	**QUADRANT** $A = \frac{1}{4}\pi r^2$ $C = \frac{1}{4}\pi D$ $P = \frac{1}{4}\pi D + D$
10	**REGULAR PENTAGON** $P = S + S + S + S + S$ or $5S$ $A = \frac{A \times P}{2}$	11	**PYTHOGORAS THEOREM** $H = \sqrt{b^2 + h^2}$ Therefore $b = \sqrt{H^2 - h^2}$ $h = \sqrt{H^2 - b^2}$	12	**ALGEBRA** $AB = A \times B$ $2A = 2 \times A\ (A + A)$ $\frac{A}{B} = A \div B\ (A : B)$
13	**CUBE** Sum of edges $= 12S$ Therefore S $= \frac{\text{Sum of edges}}{12}$ $B.A = S \times S$ (lateral surface) $V = S \times S \times S$ or S^3 Therefore $S = \sqrt[3]{V}$ $TSA = 6S^2$ Therefore $S = \sqrt{\frac{TSA}{6}}$	14	**CUBOID** Sum of edges $= 4L + 4W + 4H$ $B.A = L \times W$ $V = B.A \times H$ $V = L \times W \times H$ $TSA = 2(LW + LH + WH)$	15	**CYLINDER** $B.A = \pi r^2$ **Note: Base Area is the same as cross section area (Area of shape that forms the base)** $V = B.A \times h$ $V = \pi r^2 \times h \quad (\pi r^2 h)$ $C.A = 2\pi rh$ $TSA = 2\pi r^2 + 2\pi rh$ or $TSA = 2\pi(r^2 + rh)$

16 CONE

$V = \frac{1}{3}\pi r^2 h$

$B.A = \pi r^2$

$C.S.A = \pi r l$

$TSA = \pi r^2 + \pi r l$

$(l - slanting\ side)$

17 SPHERE (FOOTBALL)

$V = \frac{4}{3}\pi r^3$

$TSA = 4\pi r^2$

18 HEMISPHERE–HALF SPHERE

$V = \frac{1}{2}$ of $\frac{4}{3}\pi r^3 = \frac{2}{3}\pi r^3$

19 TRIANGULAR PRISM

$B.A = \frac{b \times h}{2}$ $(C.S.A)$

$V = \frac{b \times h}{2} \times L$

$TSA = (b \times h) + L(b + h + H)$

$(C.S.A - cross\ section\ area)$

20 TRAPEZIUM PRISM

$B.A = \frac{h(a+b)}{2}$ $(C.S.A)$

$V = \frac{h(a+b)}{2} \times L$

$TSA = h(a+b) + L(h + a + H + b)$

21 SQUARE BASED PYRAMID

$B.A = S^2$ $(S \times S)$

$V = \frac{1}{3} \times S^2 \times h$

22 INTEREST

$I = \frac{P \times TR}{100}$

Therefore $P = \frac{I \times 100}{T \times R}$

$R = \frac{I \times 100}{T \times P}$

$T = \frac{I \times 100}{P \times R}$

$A = P + I$

Therefore $P = A - I$

$I = A - P$

23 PROFIT & LOSS

$P = S.P - C.P$

Therefore $S.P = P + C.P$

$C.P = S.P - P$

$\%P = \frac{P}{C.P} \times 100$

$L = C.P - S.P$

Therefore $C.P = L + S.P$

$S.P = C.P - L$

$\%L = \frac{L}{C.P} \times 100$

24 STATISTICS

Mean/Average – refers to the sum of items divide by number of items.

Median – Middle number after arranging either in ascending or descending order. In case there are two numbers in the middle, find their average.

Mode – the number with highest frequency.

Modal frequency – how many times the mode number appears.

Range/scope – the difference between the highest and lowest

25 TABLES

Area & land surface

hm^2		dam^2		m^2	
ha		*a*		*ca*	
	1	0	0	0	0

Volume of heaps

m^3			dm^3		
	dast	*st*	*dst*		
	1	0	0		

Vol. Cap & Mass of water

m^3			dm^3			cm^3		
		kl	hl	dal	l	dl	cl	ml
		t	q	–	kg	hg	dag	g
		1	0	0	0	0	0	0

26 INTERVALS

Open interval

$Ni = Np - 1$

$D = Ni \times Li$

Therefore $Np = \left(\frac{D}{Li}\right) + 1$

Closed interval

$Ni = Np$

Distance

$D = Li \times Ni$

27 ANGLES

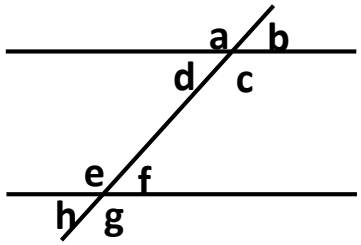

Opposite angles **(equal)**

$a = c, e = g, h = f, d = b$

Corr. angles (equal)

$a = e, d = h, b = f, c = g$

Alt. angles (equal)

$e = c, f = d$

Co – int. (sum upto 180°)

$(e\ and\ d), (f\ and\ c)$

Co – ext. (sum upto 180°)

$(h\ and\ a), (g\ and\ b)$